www.dynamicpapers.com

Cambridge Assessment International Education

Cambridge IGCSE®

CANDIDATE NAME	

CENTRE NUMBER						CANDIDATE NUMBER				

0123456789

MATHEMATICS **0580/02**

Paper 2 (Extended) **For examination from 2020**

SPECIMEN PAPER **1 hour 30 minutes**

You must answer on the question paper.

You will need: Geometrical instruments

INSTRUCTIONS

- Answer **all** questions.
- Use a black or dark blue pen. You may use an HB pencil for any diagrams or graphs.
- Write your name, centre number and candidate number in the boxes at the top of the page.
- Write your answer to each question in the space provided.
- Do **not** use an erasable pen or correction fluid.
- Do **not** write on any bar codes.
- You should use a calculator where appropriate.
- You must show all necessary working clearly.
- Give non-exact numerical answers correct to 3 significant figures, or 1 decimal place for angles in degrees, unless a different level of accuracy is specified in the question.
- For π, use either your calculator value or 3.142.

INFORMATION

- The total mark for this paper is 70.
- The number of marks for each question or part question is shown in brackets [ ].

This document has **14** pages. Blank pages are indicated.

© UCLES 2017

www.dynamicpapers.com

1 A train leaves Zurich at 22 40 and arrives in Vienna at 07 32 the next day.

Work out the time the train takes.

..... h ..... min [1]

2 In a box of 80 glasses, 3 are broken.

Work out the percentage of broken glasses in the box.

..... % [1]

3 Here is a list of numbers.

Put a ring around the number with the largest value.

0.3030 $\frac{1}{3}$ 0.0330 $\frac{3}{10}$ 33% [1]

4 Chai says that $8\,cm^2$ is the same as $80\,mm^2$.

Explain why Chai is wrong.

..... [1]

www.dynamicpapers.com

5 $y = mx + c$.

Find the value of y when $m = -2$, $x = -7$ and $c = -3$.

$y =$ ..... [2]

6 The number of cars parked in a car park at 9 am is recorded for 10 days.

124 130 129 116 132 120 127 107 118 114

Complete the stem-and-leaf diagram.

10	.....
11	.....
12	.....
13	.....

Key: 12|3 represents 123 cars

[2]

7 **Using a ruler and pair of compasses only**, construct a triangle with sides 5 cm, 8 cm and 10 cm.
Leave in your construction arcs.

[2]

www.dynamicpapers.com

8

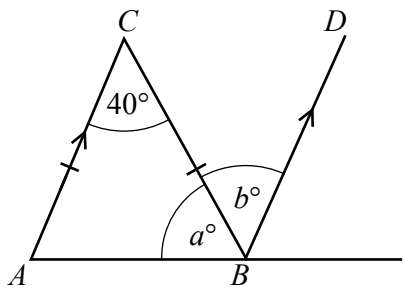

NOT TO SCALE

Triangle *ABC* is isosceles.
AC is parallel to *BD*.

Find the value of *a* and the value of *b*.

a = ...

b = ... [2]

9 Rearrange the formula $5w - 3y + 7 = 0$ to make w the subject.

w = ... [2]

10 Explain why $\sqrt{3}$ is irrational.

..... [1]

www.dynamicpapers.com

11 The mass, m kilograms, of a horse is 429 kg, correct to the nearest kilogram.

Complete this statement about the value of m.

..... $\leqslant m <$ ..... [2]

12

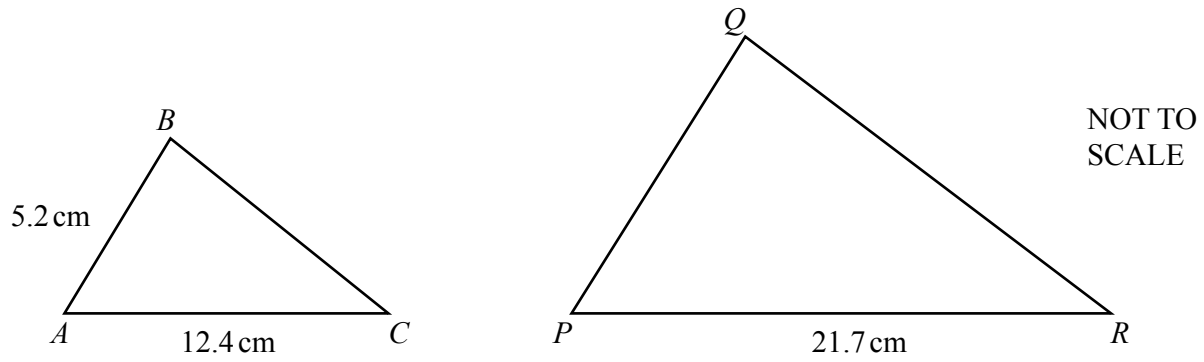

Triangle ABC is similar to triangle PQR.

Find PQ.

$PQ =$ ..... cm [2]

13 Solve the inequality $n + 7 < 5n - 8$.

..... [2]

www.dynamicpapers.com

14 **Without using your calculator**, work out $1\frac{7}{12} + \frac{13}{20}$.
You must show all your working and give your answer as a mixed number in its simplest form.

..... [3]

15 Here is a sequence of numbers.

7, 5, 3, 1, – 1, …

(a) Find the next term in this sequence.

..... [1]

(b) Find an expression for the *n*th term of this sequence.

..... [2]

16 A hexagon has five angles that each measure 115°.

Calculate the size of the sixth angle.

..... [3]

www.dynamicpapers.com

17

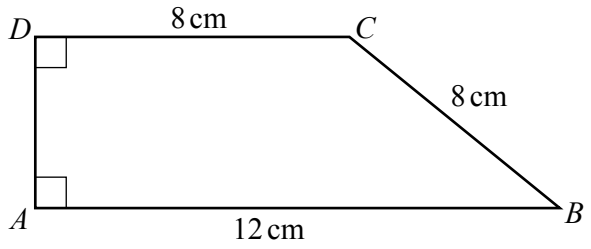

Calculate the area of this trapezium.

NOT TO SCALE

..... cm^2 [4]

18 Shade the region in each of the Venn diagrams below.

(a)

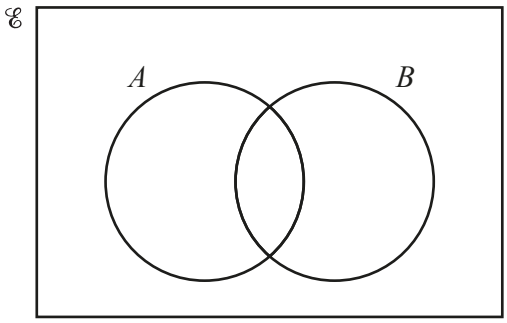

$A' \cup B$ [1]

(b)

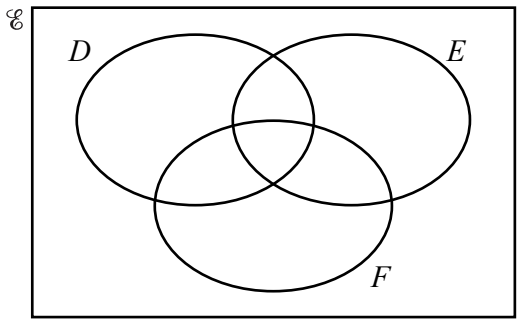

$(D \cap E)' \cap F$. [1]

www.dynamicpapers.com

19 Use a calculator to find the decimal value of $\dfrac{\sqrt{29 - 3 \times 32^{0.4}}}{3}$.

..... [1]

20 Write the recurring decimal $0.3\dot{2}$ as a fraction.
You must show all your working.

..... [2]

www.dynamicpapers.com

21 The diagrams A, B, C, D, E and F are six graphs of different functions.

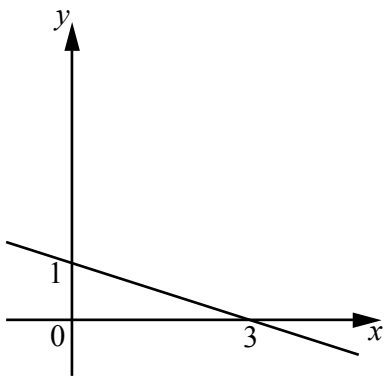

A

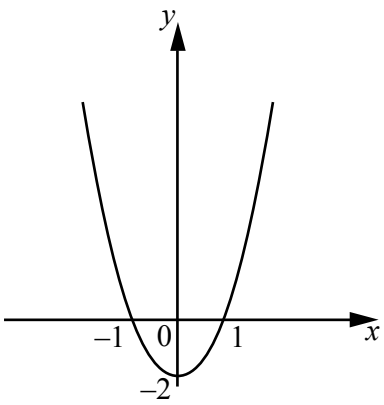

B

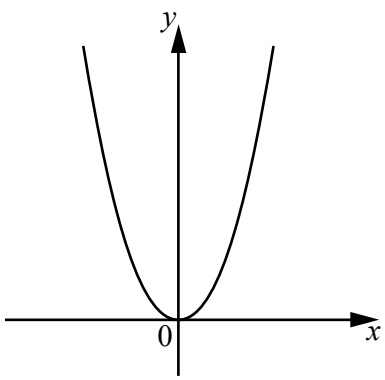

C

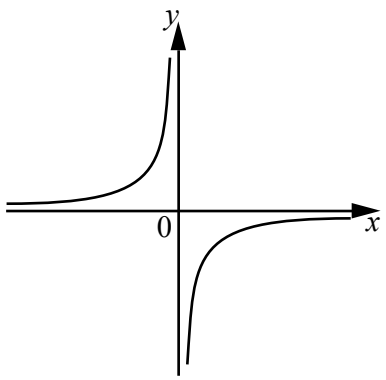

D

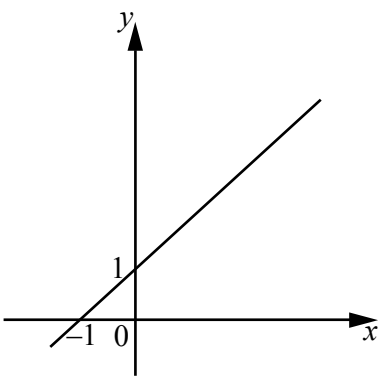

E

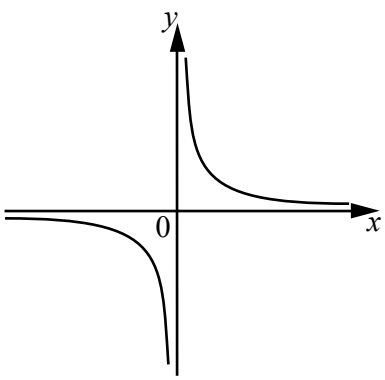

F

Complete the table to identify the correct graph for each function.
One has been done for you.

Function	$y = x + 1$	$y = 1 - \frac{x}{3}$	$y = 2x^2$	$y = -\frac{4}{x}$
Diagram	E			

[3]

www.dynamicpapers.com

22

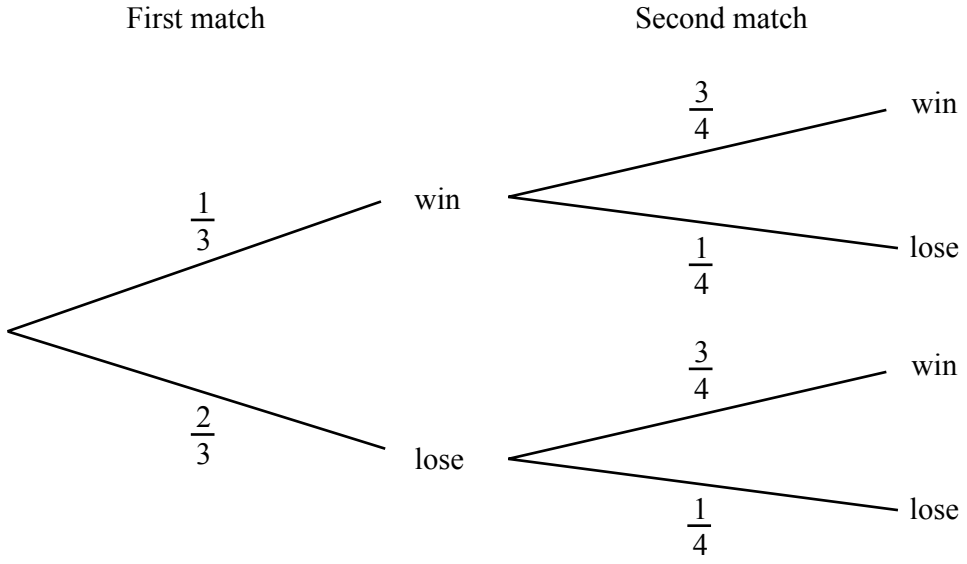

A soccer team plays two matches.
The tree diagram shows the probability of the team winning or losing the matches.

Find the probability that the soccer team wins at least one of the two matches.

..... [3]

23

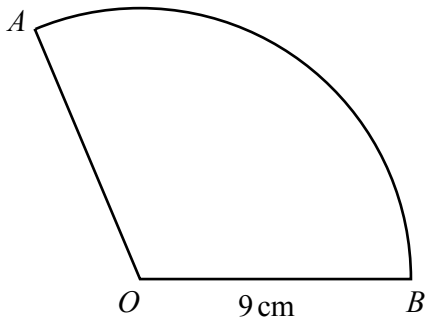

AB is an arc of a circle, centre O, radius 9 cm.

The length of the arc AB is 6π cm.
The area of sector AOB is $k\pi$ cm^2.

Find the value of k.

NOT TO SCALE

k = ... [3]

www.dynamicpapers.com

24

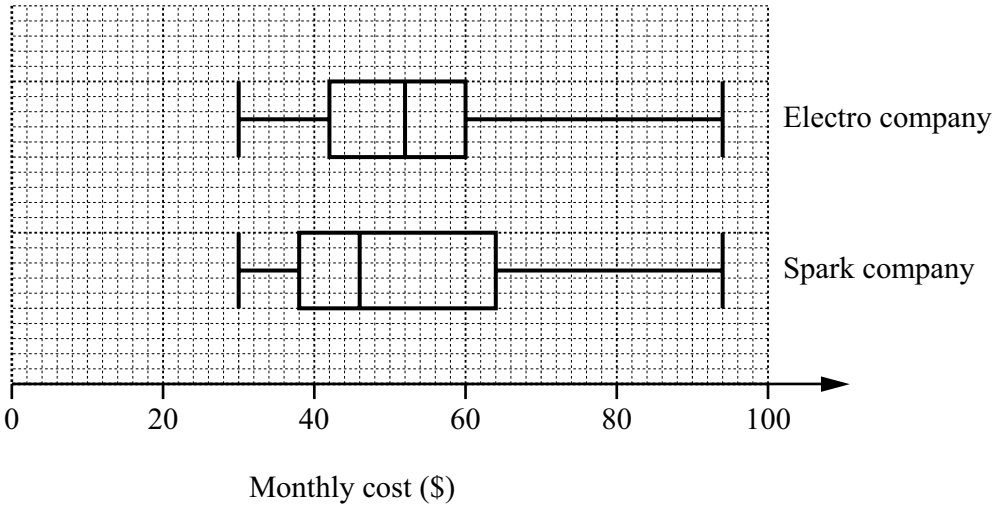

These box-and-whisker plots show the monthly electricity costs for 100 different households who use Electro company or Spark company.

Tom says that the monthly costs with Electro company are lower and vary less than with Spark company.

Is Tom correct?
Justify your answer with reference to the box-and-whisker plots.

[4]

www.dynamicpapers.com

25 Find the turning point of $y = x^2 + 4x - 3$ by completing the square.

(..... , ...) [4]

26

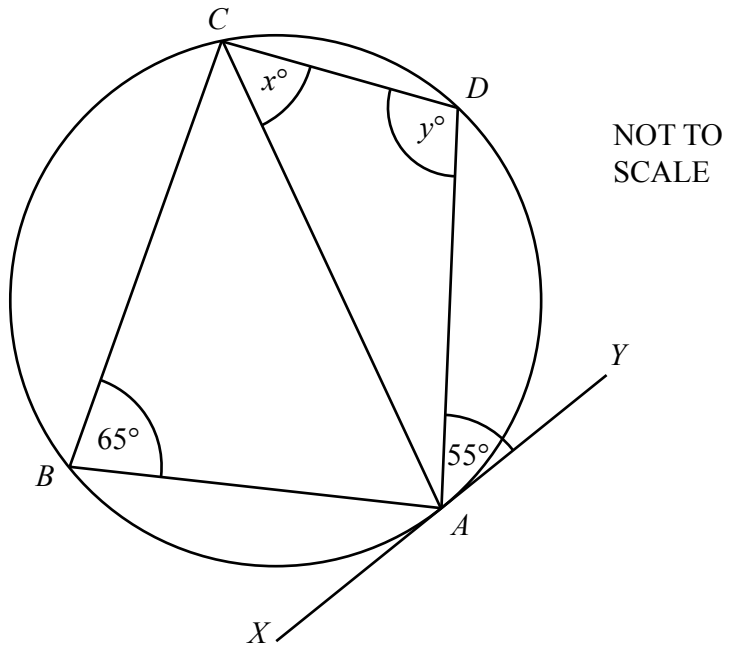

A, B, C and D are points on the circumference of the circle.
The line XY is a tangent to the circle at A.

(a) Find the value of x, giving a reason for your answer.

x = ... because .....

..... [2]

(b) Find the value of y, giving a reason for your answer.

y = ... because .....

..... [2]

www.dynamicpapers.com

27 **(a)** Simplify $(27x^6)^{\frac{1}{3}}$.

..... [2]

(b) Find the value of $(64x^4)^{0.5} \times 4x^{-2}$.

..... [3]

28 Solve the simultaneous equations.
You must show all your working.

$$y = 5x^2 + 4x - 19$$
$$y = 4x + 1$$

$x =$ ..... $y =$ .....

$x =$ ..... $y =$ ..... [5]

www.dynamicpapers.com

BLANK PAGE

Permission to reproduce items where third-party owned material protected by copyright is included has been sought and cleared where possible. Every reasonable effort has been made by the publisher (UCLES) to trace copyright holders, but if any items requiring clearance have unwittingly been included, the publisher will be pleased to make amends at the earliest possible opportunity.

Cambridge Assessment International Education is part of the Cambridge Assessment Group. Cambridge Assessment is the brand name of University of Cambridge Local Examinations Syndicate (UCLES), which itself is a department of the University of Cambridge.

© UCLES 2017