www.dynamicpapers.com

Cambridge International Examinations
Cambridge International General Certificate of Secondary Education (9–1)

CHEMISTRY **0971/02**

Paper 2 Multiple Choice (Extended) **For Examination from 2018**

SPECIMEN PAPER

45 minutes

Additional Materials: Multiple Choice Answer Sheet
Soft clean eraser
Soft pencil (type B or HB is recommended)

READ THESE INSTRUCTIONS FIRST

Write in soft pencil.
Do not use staples, paper clips, glue or correction fluid.
Write your name, Centre number and candidate number on the Answer Sheet in the spaces provided unless this has been done for you.
DO **NOT** WRITE IN ANY BARCODES.

There are **forty** questions on this paper. Answer **all** questions. For each question there are four possible answers **A**, **B**, **C** and **D**.
Choose the **one** you consider correct and record your choice in **soft pencil** on the separate Answer Sheet.

Read the instructions on the Answer Sheet very carefully.

Each correct answer will score one mark. A mark will not be deducted for a wrong answer.
Any rough working should be done in this booklet.
A copy of the Periodic Table is printed on page 18.
Electronic calculators may be used.

This document consists of **18** printed pages.

© UCLES 2016

CAMBRIDGE International Examinations

www.dynamicpapers.com

1

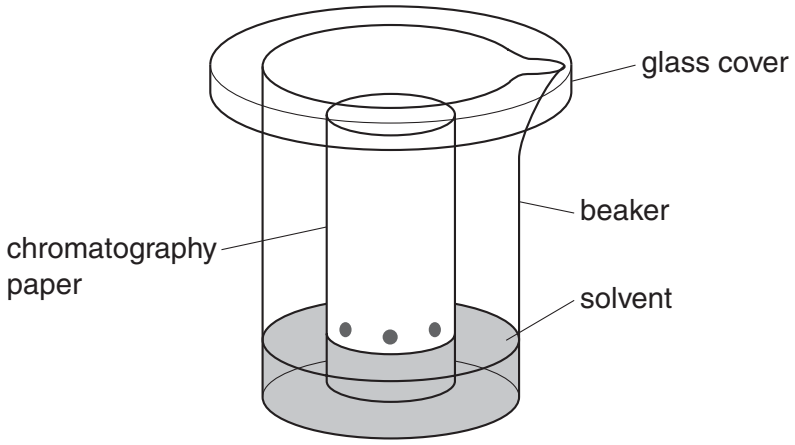

Amino acids are colourless and can be separated and identified by chromatography.

What additional apparatus is required to identify the amino acids present in a mixture?

A a locating agent

B a ruler

C a ruler and a locating agent

D neither a ruler or a locating agent

2

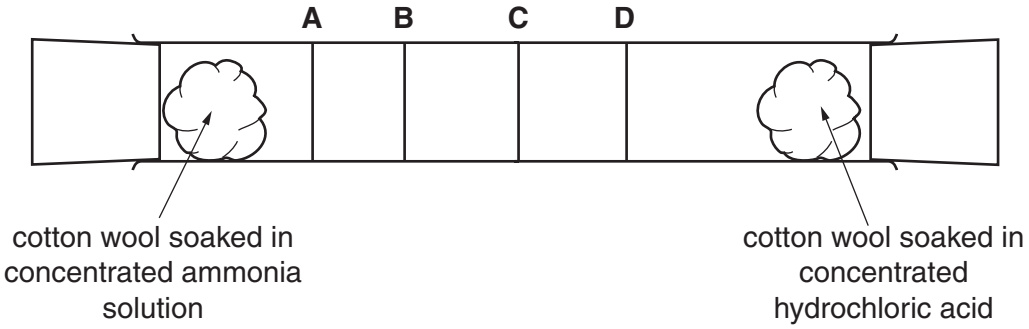

The diagram shows the diffusion of hydrogen chloride and ammonia in a glass tube.

The gases are given off by the solutions at each end of the tube.

When hydrogen chloride and ammonia mix they produce a white solid, ammonium chloride.

Which line shows where the white solid is formed?

www.dynamicpapers.com

3

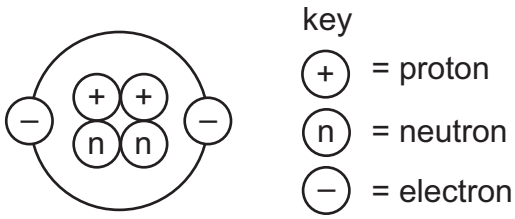

The diagram shows the structure of an atom.

Which diagram shows the structure of an isotope of this atom?

A

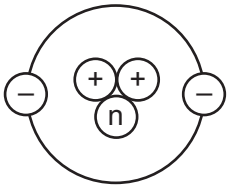

B

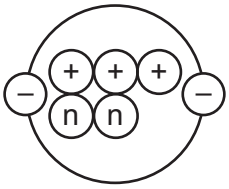

C

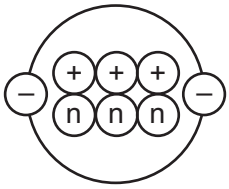

D

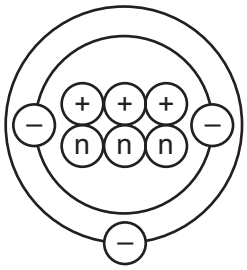

4 The table shows the structure of different atoms and ions.

particle	proton number	nucleon number	number of protons	number of neutrons	number of electrons
Mg	12	24	12	W	12
Mg^{2+}	X	24	12	12	10
F	9	19	9	Y	9
F^{-}	9	19	9	10	Z

What are the values of W, X, Y and Z?

	W	X	Y	Z
A	10	10	9	9
B	10	12	10	9
C	12	10	9	10
D	12	12	10	10

www.dynamicpapers.com

5 Iron is a metal. The structure of iron is described as a lattice of positive ions in a sea of electrons.

Which of the following statements about iron are correct?

1 iron conducts electricity because the electrons are free to move

2 iron has a high melting point due to the strong covalent bonds

3 iron is an alloy

4 iron is malleable because the layers of atoms can slide over one another

A 1 only

B 1 and 3

C 1 and 4

D 2, 3 and 4

6 Which two elements react together to form an ionic compound?

element	electronic structure
R	2,4
T	2,8
X	2,8,1
Z	2,8,7

A R and T **B** T and X **C** X and Z **D** Z and R

7

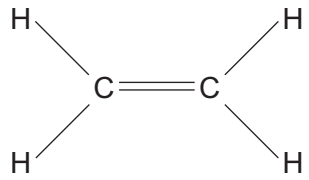

Ethene is an unsaturated hydrocarbon.

Which description of the bonding in ethene is correct?

A All atoms in the molecule have a share of eight electrons.

B Each carbon atom shares two of its electrons with hydrogen atoms and two of its electrons with a carbon atom.

C Each carbon atom shares two of its electrons with hydrogen atoms and one of its electrons with a carbon atom.

D The two carbon atoms share a total of six electrons with other atoms.

8 What is the relative molecular mass, M_r, of butanol?

A 15 **B** 37 **C** 74 **D** 148

www.dynamicpapers.com

9 The chemical formulae of two substances, W and X, are given.

W $NaAlSi_3O_8$

X $CaAl_2Si_2O_8$

Which statements are correct?

1 W and X contain the same amount of oxygen.

2 W contains three times as much silicon as X.

3 X contains twice as much aluminium as W.

A 1 and 2 **B** 1 and 3 **C** 2 and 3 **D** 1, 2 and 3

10 What is the concentration of a solution containing 1.0 g of sodium hydroxide in 250 cm^3 of solution?

A 0.025 mol / dm^3

B 0.10 mol / dm^3

C 0.25 mol / dm^3

D 1.0 mol / dm^3

11 Four students prepared hydrated copper(II) sulfate by adding an excess of dilute sulfuric acid to copper(II) oxide.

Each student used a different mass of copper(II) oxide.

$$CuO \xrightarrow{\text{dilute sulfuric acid}} CuSO_4.5H_2O$$

$M_r = 80$ $M_r = 250$

After the copper(II) sulfate had crystallised the students dried and weighed the crystals.

Which student produced the highest percentage yield of hydrated copper(II) sulfate?

	mass of copper(II) oxide used / g	mass of crystals produced / g
A	4.0	11.5
B	8.0	23.5
C	12.0	35.0
D	16.0	46.5

www.dynamicpapers.com

12 20 cm^3 of ethyne, C_2H_2, are reacted with 500 cm^3 of oxygen.

The equation for the reaction is

$$2C_2H_2(g) + 5O_2(g) \rightarrow 4CO_2(g) + 2H_2O(l)$$

What is the total volume of gas remaining at the end of the reaction?

(all volumes are measured at room temperature and pressure)

A 400 cm^3

B 450 cm^3

C 490 cm^3

D 520 cm^3

13

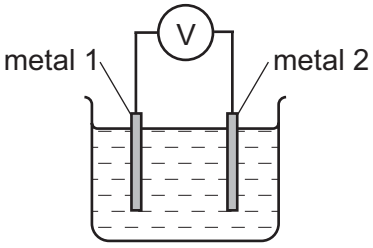

Different metals were tested using the apparatus shown.

Which pair of metals would produce the largest voltage?

A copper and silver

B magnesium and silver

C magnesium and zinc

D zinc and copper

14 Three electrolysis cells are set up. Each cell has inert electrodes.

The electrolytes are listed below.

cell 1	aqueous sodium chloride
cell 2	dilute sulfuric acid
cell 3	molten lead(II) bromide

In which of these cells is a gas formed at **both** electrodes?

A 1 and 2 **B** 1 and 3 **C** 2 only **D** 3 only

© UCLES 2016

www.dynamicpapers.com

15 The statements refer to the electrolysis of concentrated copper(II) chloride solution.

1 Electrons are transferred from the cathode to the copper(II) ions.

2 Electrons move around the circuit from the cathode to the anode.

3 Chloride ions are attracted to the anode.

4 Hydroxide ions transfer electrons to the cathode.

Which statements about the electrolysis of concentrated copper(II) chloride are correct?

A 1 and 3

B 1 and 4

C 2 and 3

D 2 and 4

16 Water can be used to produce hydrogen gas.

$$2H_2O \rightarrow 2H_2 + O_2$$

Which row describes bond breaking in the reactant?

A	endothermic	heat absorbed
B	endothermic	heat released
C	exothermic	heat absorbed
D	exothermic	heat released

17 Dinitrogen tetroxide, N_2O_4, breaks down into nitrogen dioxide, NO_2.

$$N_2O_4(g) \rightleftharpoons 2NO_2(g)$$

The reaction is reversible and endothermic.

Which conditions will give the largest yield of nitrogen dioxide, NO_2?

	temperature	pressure
A	high	high
B	high	low
C	low	high
D	low	low

www.dynamicpapers.com

18

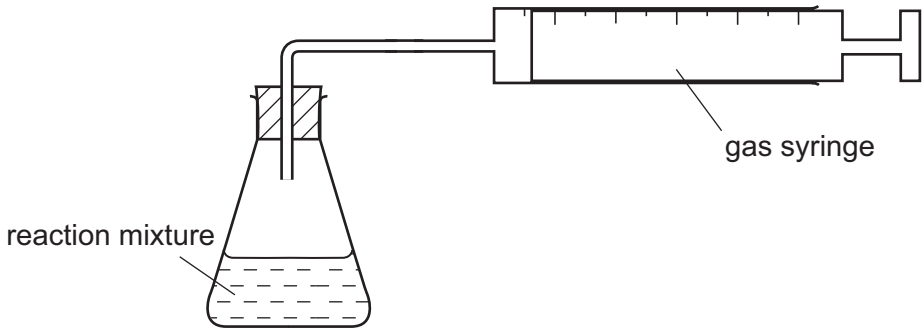

The apparatus shown can be used to measure the rate of some chemical reactions.

For which two reactions would this apparatus be suitable?

reaction 1 $AgNO_3(aq) + HCl(aq) \rightarrow AgCl(s) + HNO_3(aq)$

reaction 2 $2H_2O_2(aq) \rightarrow 2H_2O(l) + O_2(g)$

reaction 3 $MgO(s) + 2HCl(aq) \rightarrow MgCl_2(aq) + H_2O(l)$

reaction 4 $ZnCO_3(s) + 2HCl(aq) \rightarrow ZnCl_2(aq) + CO_2(g) + H_2O(l)$

A 1 and 2 **B** 1 and 3 **C** 2 and 4 **D** 3 and 4

19

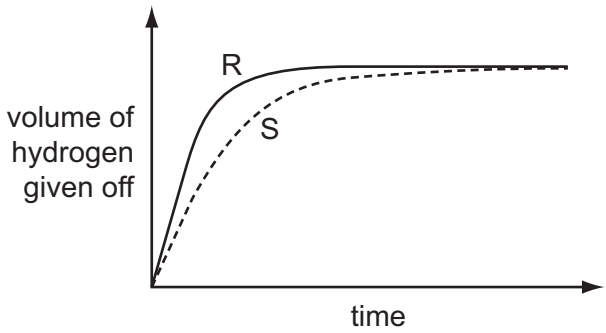

A student investigates the rate of reaction between magnesium and excess sulfuric acid.

The volume of hydrogen given off in the reaction is measured over time.

The graph shows the results of two experiments, R and S.

Which change in conditions would cause the difference between R and S?

A A catalyst is added in S.

B The acid is more concentrated in R than in S.

C The magnesium is less finely powdered in R than in S.

D The temperature in R is lower than in S.

www.dynamicpapers.com

20 Which of these reactions shows only reduction?

A $Cu^{2+} + 2e^- \rightarrow Cu$

B $Fe_2O_3 + 3CO \rightarrow 2Fe + 3CO_2$

C $HCl + NaOH \rightarrow NaCl + H_2O$

D $Mg + ZnSO_4 \rightarrow Zn + MgSO_4$

21 The red colour in some pottery glazes may be formed as a result of the reactions shown.

$$CuCO_3 \xrightarrow{\text{heat}} CuO + CO_2$$

$$CuO + SnO \longrightarrow Cu + SnO_2$$

These equations show that .....1..... is oxidised and .....2..... is reduced.

Which substances correctly complete gaps 1 and 2 in the above sentence?

	1	2
A	CO_2	SnO_2
B	$CuCO_3$	CuO
C	CuO	SnO
D	SnO	CuO

22 Acids are compounds which donate protons (hydrogen ions).

$$NH_3(aq) + H_2O(l) \rightarrow NH_4^+(aq) + OH^-(aq)$$

Which compound in this equation is behaving as an acid?

A ammonia

B ammonium hydroxide

C none of them

D water

www.dynamicpapers.com

23 The reactions of four different oxides W, X, Y and Z are shown.

W reacts with hydrochloric acid but not sodium hydroxide.

X reacts with both hydrochloric acid and sodium hydroxide.

Y does not react with either hydrochloric acid or sodium hydroxide.

Z reacts with sodium hydroxide but not hydrochloric acid.

Which row shows the correct types of oxide?

	acidic	basic	amphoteric	neutral
A	W	Z	X	Y
B	X	Y	W	Z
C	Z	X	Y	W
D	Z	W	X	Y

24 A solution contains barium ions and silver ions and one type of anion.

What could the anion be?

A chloride only

B nitrate only

C sulfate only

D chloride or nitrate or sulfate

25 A mixture containing two anions was tested and the results are shown below.

test	result
dilute nitric acid added	effervescence of a gas which turned limewater milky
dilute nitric acid added, followed by aqueous silver nitrate	yellow precipitate formed

Which anions were present?

A carbonate and chloride

B carbonate and iodide

C sulfate and chloride

D sulfate and iodide

© UCLES 2016

www.dynamicpapers.com

26

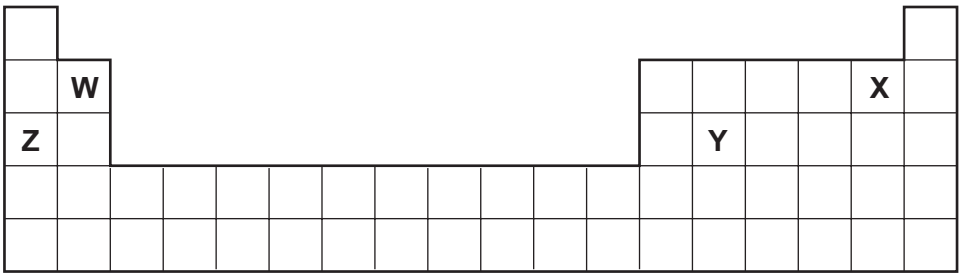

Part of the Periodic Table is shown.

The letters are not the chemical symbols of the elements.

Which statement about the elements is **not** correct.

A W has two electrons in the outermost shell.

B Y is in Group IV of the Periodic Table.

C X and Y bond covalently to form a molecule XY_4.

D Z has more metallic character than Y.

27 Astatine is an element in Group VII of the Periodic Table. It has only ever been produced in very small amounts.

What are the likely properties of astatine?

	colour	state	reaction with aqueous potassium iodide
A	black	solid	no reaction
B	dark brown	gas	brown colour
C	green	solid	no reaction
D	yellow	liquid	brown colour

www.dynamicpapers.com

28 The table shows the results of adding three metals, P, Q and R, to dilute hydrochloric acid and to water.

metal	dilute hydrochloric acid	water
P	hydrogen produced	hydrogen produced
Q	no reaction	no reaction
R	hydrogen produced	no reaction

What is the order of reactivity of the metals?

	most reactive →		least reactive
A	P	R	Q
B	P	Q	R
C	R	Q	P
D	R	P	Q

29

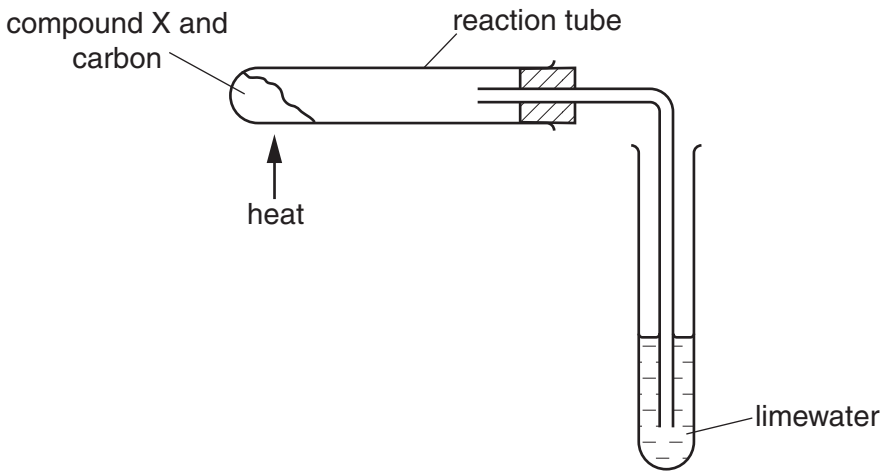

Compound X is heated with carbon using the apparatus shown.

A brown solid is formed in the reaction tube and the limewater turns cloudy.

What is compound X?

A calcium oxide

B copper(II) oxide

C magnesium oxide

D sodium oxide

www.dynamicpapers.com

30 Zinc is extracted from zinc blende. Zinc blende is an ore of zinc and consists mainly of zinc sulfide.

One of the steps in the process involves zinc sulfide reacting with oxygen from the air.

What is the equation for this reaction?

A $2ZnS + 3O_2 \rightarrow 2ZnO + 2SO_2$

B $2ZnS + O_2 \rightarrow 2Zn + SO_2$

C $2ZnS + O_2 \rightarrow 2ZnO + S$

D $ZnS + 2O_2 \rightarrow ZnSO_4$

31

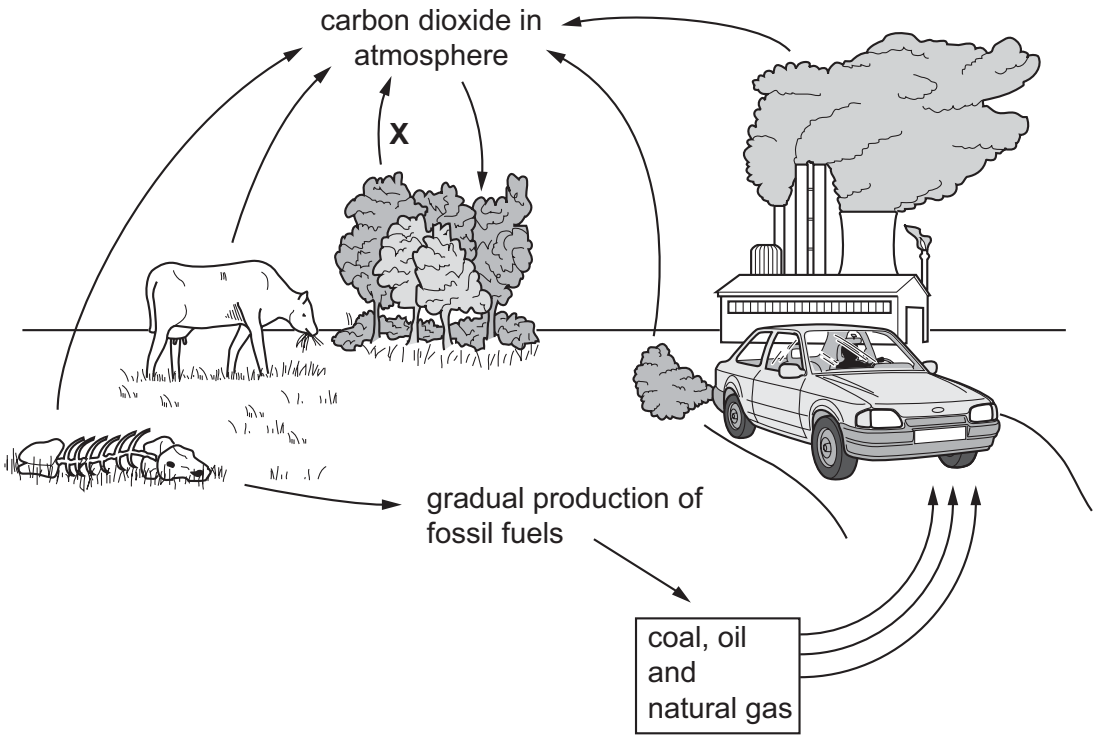

The diagram shows the carbon cycle.

Which process is shown by the arrow marked X?

A combustion

B photosynthesis

C respiration

D transpiration

www.dynamicpapers.com

32 A catalytic converter removes harmful gases from motor car exhausts.

Which reaction does **not** take place in a catalytic converter?

A $2CO + O_2 \rightarrow 2CO_2$

B $N_2 + 2CO_2 \rightarrow 2NO + 2CO$

C $2NO_2 \rightarrow N_2 + 2O_2$

D $2NO_2 + 4CO \rightarrow N_2 + 4CO_2$

33

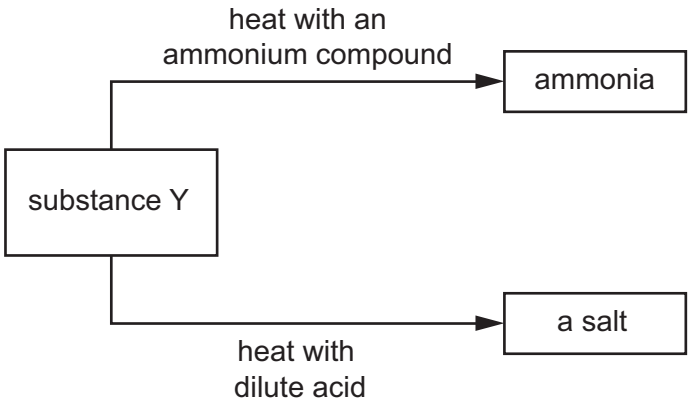

The diagram shows some reactions of substance Y.

Which type of substance is Y?

A an alcohol

B a base

C a catalyst

D a metal

www.dynamicpapers.com

34 Which row shows the conditions for the manufacture of sulfuric acid?

	pressure / atm	temperature / °C	catalyst
A	2	450	vanadium(V) oxide
B	2	250	iron
C	200	450	iron
D	200	250	vanadium(V) oxide

35

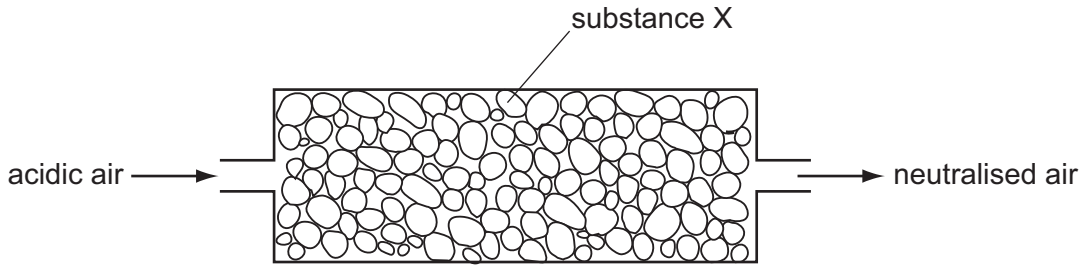

Air containing an acidic impurity was neutralised by passing it through a column containing substance X.

What is substance X?

A calcium oxide

B sand

C sodium chloride

D concentrated sulfuric acid

www.dynamicpapers.com

36

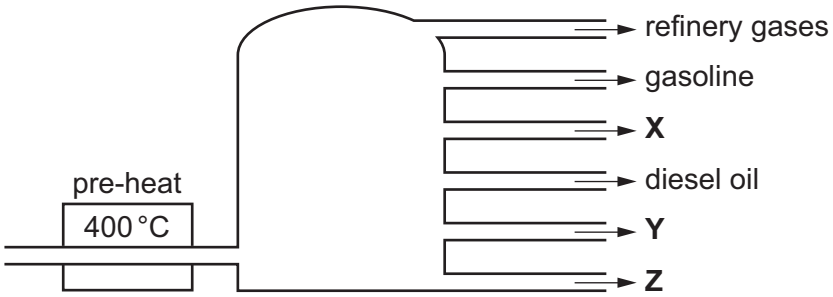

In an oil refinery, petroleum is separated into useful fractions.

The diagram shows some of these fractions.

What are fractions X, Y and Z?

	X	Y	Z
A	fuel oil	bitumen	paraffin (kerosene)
B	fuel oil	paraffin (kerosene)	bitumen
C	paraffin (kerosene)	bitumen	fuel oil
D	paraffin (kerosene)	fuel oil	bitumen

37 Which reaction does **not** take place in the dark?

A $CH_4 + 2O_2 \rightarrow CO_2 + 2H_2O$

B $CH_4 + Cl_2 \rightarrow CH_3Cl + HCl$

C $C_2H_4 + H_2O \rightarrow C_2H_5OH$

D $C_2H_4 + H_2 \rightarrow C_2H_6$

38 Ethane and ethene are both hydrocarbons.

Ethane reacts with chlorine and ethene reacts with bromine.

Which row describes the type of reaction that ethane and ethene undergo?

	ethane	ethene
A	addition	addition
B	addition	substitution
C	substitution	substitution
D	substitution	addition

© UCLES 2016

www.dynamicpapers.com

39

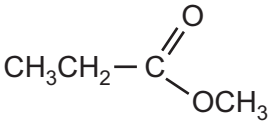

Esters are made by reacting an alcohol with a carboxylic acid.

Which acid and alcohol react together to form the following ester?

A propanoic acid and ethanol

B propanoic acid and methanol

C ethanoic acid and ethanol

D ethanoic acid and methanol

40 Which structure represents a polymer?

A

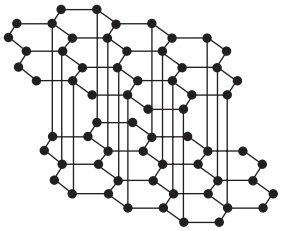

B

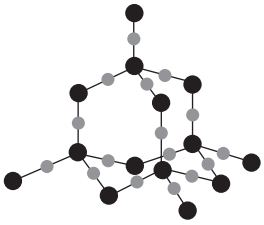

C

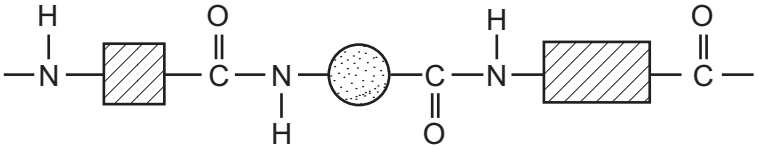

D

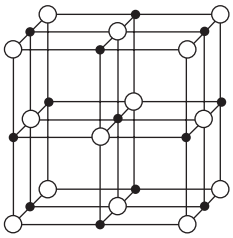

www.dynamicpapers.com

Key

atomic number
atomic symbol
name
relative atomic mass

Group																	
I	II											III	IV	V	VI	VII	VIII
							1 H hydrogen 1										2 He helium 4
3 Li lithium 7	4 Be beryllium 9											5 B boron 11	6 C carbon 12	7 N nitrogen 14	8 O oxygen 16	9 F fluorine 19	10 Ne neon 20
11 Na sodium 23	12 Mg magnesium 24											13 Al aluminium 27	14 Si silicon 28	15 P phosphorus 31	16 S sulfur 32	17 Cl chlorine 35.5	18 Ar argon 40
19 K potassium 39	20 Ca calcium 40	21 Sc scandium 45	22 Ti titanium 48	23 V vanadium 51	24 Cr chromium 52	25 Mn manganese 55	26 Fe iron 56	27 Co cobalt 59	28 Ni nickel 59	29 Cu copper 64	30 Zn zinc 65	31 Ga gallium 70	32 Ge germanium 73	33 As arsenic 75	34 Se selenium 79	35 Br bromine 80	36 Kr krypton 84
37 Rb rubidium 85	38 Sr strontium 88	39 Y yttrium 89	40 Zr zirconium 91	41 Nb niobium 93	42 Mo molybdenum 96	43 Tc technetium –	44 Ru ruthenium 101	45 Rh rhodium 103	46 Pd palladium 106	47 Ag silver 108	48 Cd cadmium 112	49 In indium 115	50 Sn tin 119	51 Sb antimony 122	52 Te tellurium 128	53 I iodine 127	54 Xe xenon 131
55 Cs caesium 133	56 Ba barium 137	57–71 lanthanoids	72 Hf hafnium 178	73 Ta tantalum 181	74 W tungsten 184	75 Re rhenium 186	76 Os osmium 190	77 Ir iridium 192	78 Pt platinum 195	79 Au gold 197	80 Hg mercury 201	81 Tl thallium 204	82 Pb lead 207	83 Bi bismuth 209	84 Po polonium –	85 At astatine –	86 Rn radon –
87 Fr francium –	88 Ra radium –	89–103 actinoids	104 Rf rutherfordium –	105 Db dubnium –	106 Sg seaborgium –	107 Bh bohrium –	108 Hs hassium –	109 Mt meitnerium –	110 Ds darmstadtium –	111 Rg roentgenium –	112 Cn copernicium –		114 Fl flerovium –		116 Lv livermorium –		

lanthanoids	57 La lanthanum 139	58 Ce cerium 140	59 Pr praseodymium 141	60 Nd neodymium 144	61 Pm promethium –	62 Sm samarium 150	63 Eu europium 152	64 Gd gadolinium 157	65 Tb terbium 159	66 Dy dysprosium 163	67 Ho holmium 165	68 Er erbium 167	69 Tm thulium 169	70 Yb ytterbium 173	71 Lu lutetium 175
actinoids	89 Ac actinium –	90 Th thorium 232	91 Pa protactinium 231	92 U uranium 238	93 Np neptunium –	94 Pu plutonium –	95 Am americium –	96 Cm curium –	97 Bk berkelium –	98 Cf californium –	99 Es einsteinium –	100 Fm fermium –	101 Md mendelevium –	102 No nobelium –	103 Lr lawrencium –

The volume of one mole of any gas is 24 dm^3 at room temperature and pressure (r.t.p.)

Permission to reproduce items where third-party owned material protected by copyright is included has been sought and cleared where possible. Every reasonable effort has been made by the publisher (UCLES) to trace copyright holders, but if any items requiring clearance have unwittingly been included, the publisher will be pleased to make amends at the earliest possible opportunity.

Cambridge International Examinations is part of the Cambridge Assessment Group. Cambridge Assessment is the brand name of University of Cambridge Local Examinations Syndicate (UCLES), which is itself a department of the University of Cambridge.

© UCLES 2016