www.dynamicpapers.com

Cambridge International Examinations
Cambridge International General Certificate of Secondary Education (9–1)

CHEMISTRY **0971/22**

Paper 2 Multiple Choice (Extended) **October/November 2018**

45 minutes

Additional Materials: Multiple Choice Answer Sheet
Soft clean eraser
Soft pencil (type B or HB is recommended)

READ THESE INSTRUCTIONS FIRST

Write in soft pencil.
Do not use staples, paper clips, glue or correction fluid.
Write your name, Centre number and candidate number on the Answer Sheet in the spaces provided unless this has been done for you.
DO **NOT** WRITE IN ANY BARCODES.

There are **forty** questions on this paper. Answer **all** questions. For each question there are four possible answers **A**, **B**, **C** and **D**.
Choose the **one** you consider correct and record your choice in **soft pencil** on the separate Answer Sheet.

Read the instructions on the Answer Sheet very carefully.

Each correct answer will score one mark. A mark will not be deducted for a wrong answer.
Any rough working should be done in this booklet.
A copy of the Periodic Table is printed on page 16.
Electronic calculators may be used.

This document consists of **16** printed pages.

© UCLES 2018

www.dynamicpapers.com

1 Oxygen and fluorine are gaseous elements next to each other in the Periodic Table.

Under the same conditions of temperature and pressure, oxygen diffuses .....1..... than fluorine because its .....2..... is less than that of fluorine.

Which words correctly complete gaps 1 and 2?

	1	2
A	faster	molecular mass
B	faster	reactivity
C	slower	molecular mass
D	slower	reactivity

2

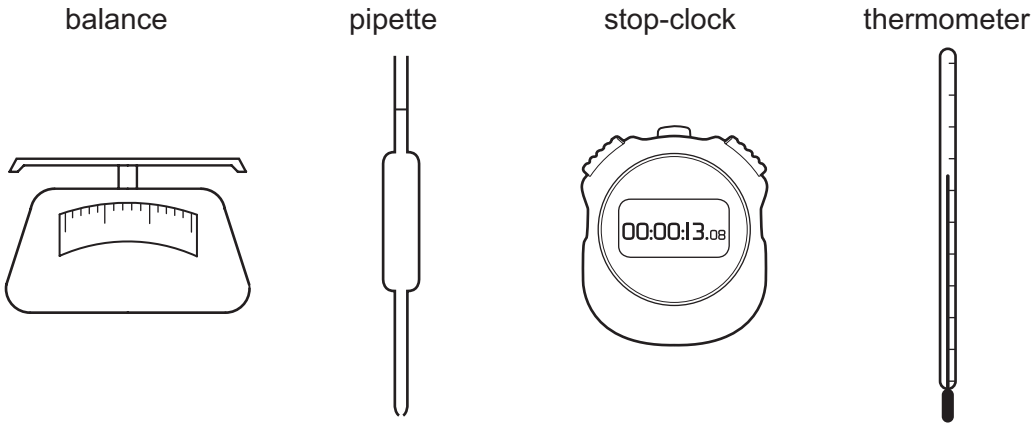

The diagrams show four pieces of laboratory equipment.

Which equipment is essential to find out if dissolving a salt in water is an exothermic process?

	balance	pipette	stop-clock	thermometer
A	✗	✗	✗	✓
B	✓	✗	✗	✓
C	✗	✓	✗	✓
D	✓	✗	✓	✗

3 How many neutrons are present in the atom $^{45}_{21}X$?

A 21 **B** 24 **C** 45 **D** 66

www.dynamicpapers.com

4 Two naturally occurring isotopes of oxygen are ^{16}O and ^{17}O.

Which statement is correct?

A Both isotopes react with iron to form rust.

B Neither isotope reacts with iron to form rust.

C Only ^{16}O reacts with iron to form rust.

D Only ^{17}O reacts with iron to form rust.

5 How many electrons are used to form covalent bonds in a molecule of methanol, CH_3OH?

A 5 **B** 6 **C** 8 **D** 10

6 Potassium bromide and methanol are both compounds.

Their melting points are different.

Which row is correct?

	substance with the higher melting point	reason why the melting points are different
A	methanol	the attractive forces between oppositely charged ions is greater than the attractive forces between molecules
B	methanol	the attractive forces between molecules is greater than the attractive forces between oppositely charged ions
C	potassium bromide	the attractive forces between oppositely charged ions is greater than the attractive forces between molecules
D	potassium bromide	the attractive forces between molecules is greater than the attractive forces between oppositely charged ions

7 Which gas sample contains the smallest number of molecules?

A 4 g of helium

B 16 g of oxygen

C 28 g of carbon monoxide

D 28 g of nitrogen

www.dynamicpapers.com

8 The equation for the reaction between calcium carbonate and dilute nitric acid is shown.

$$CaCO_3(s) + 2HNO_3(aq) \rightarrow Ca(NO_3)_2(aq) + CO_2(g) + H_2O(l)$$

25 g of calcium carbonate is reacted with an excess of dilute nitric acid.

Which mass of calcium nitrate and which volume of carbon dioxide is produced at room temperature and pressure?

	mass of calcium nitrate / g	volume of carbon dioxide / dm^3
A	29	6
B	29	12
C	41	6
D	41	12

9 The formulae of some ions are shown.

positive ion	negative ion
Ti^{4+}	PO_4^{3-}
Al^{3+}	SO_4^{2-}
Mg^{2+}	NO_3^-
K^+	Cl^-

Which formula is **not** correct?

A $Al_3(SO_4)_2$ **B** K_3PO_4 **C** $Mg(NO_3)_2$ **D** $TiCl_4$

© UCLES 2018

www.dynamicpapers.com

10

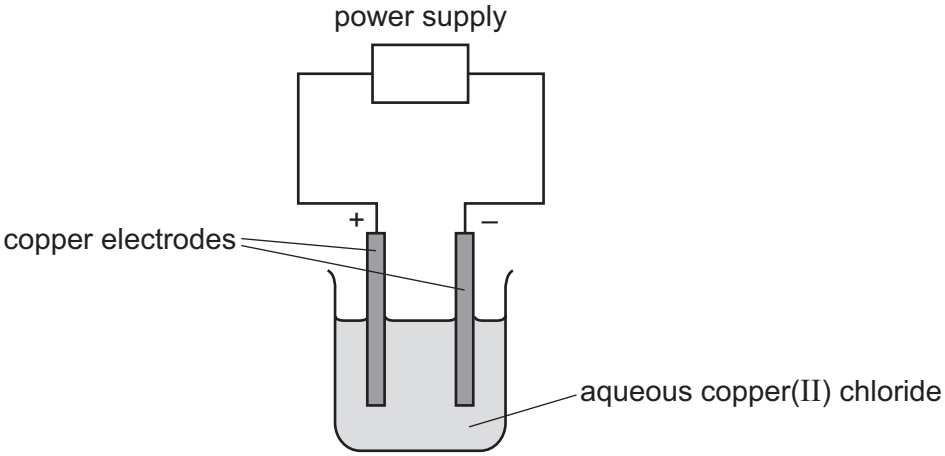

Concentrated aqueous copper(II) chloride is electrolysed using copper electrodes as shown.

What happens to the mass of each electrode during this process?

	positive electrode	negative electrode
A	decreases	decreases
B	decreases	increases
C	increases	decreases
D	increases	increases

www.dynamicpapers.com

11

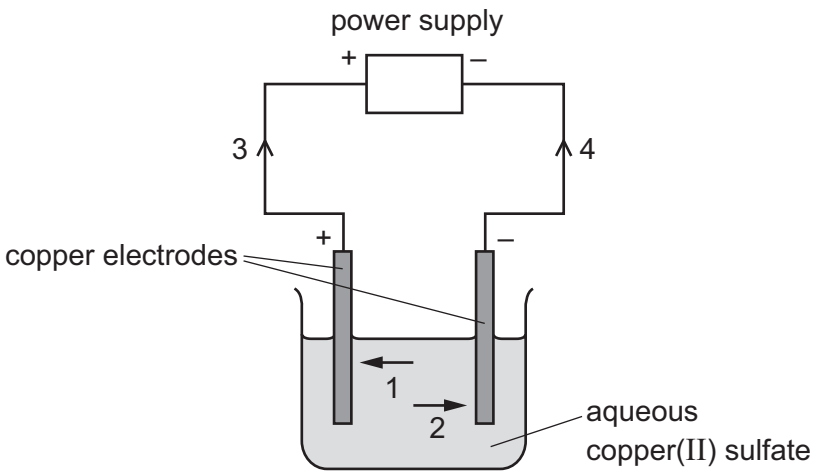

The diagram shows a circuit used to electrolyse aqueous copper(II) sulfate.

Which arrows indicate the movement of the copper ions in the electrolyte and of the electrons in the external circuit?

	copper ions	electrons
A	1	3
B	1	4
C	2	3
D	2	4

12 Hydrogen peroxide, H–O–O–H, decomposes to form water and oxygen.

$$2H_2O_2(g) \rightarrow 2H_2O(g) + O_2(g)$$

The bond energies are shown in the table. The reaction is exothermic.

bond	bond energy in kJ / mol
O–H	+460
O–O	+150
O=O	+496

What is the energy change for the reaction?

A –346 kJ / mol **B** –196 kJ / mol **C** +196 kJ / mol **D** +346 kJ / mol

www.dynamicpapers.com

13

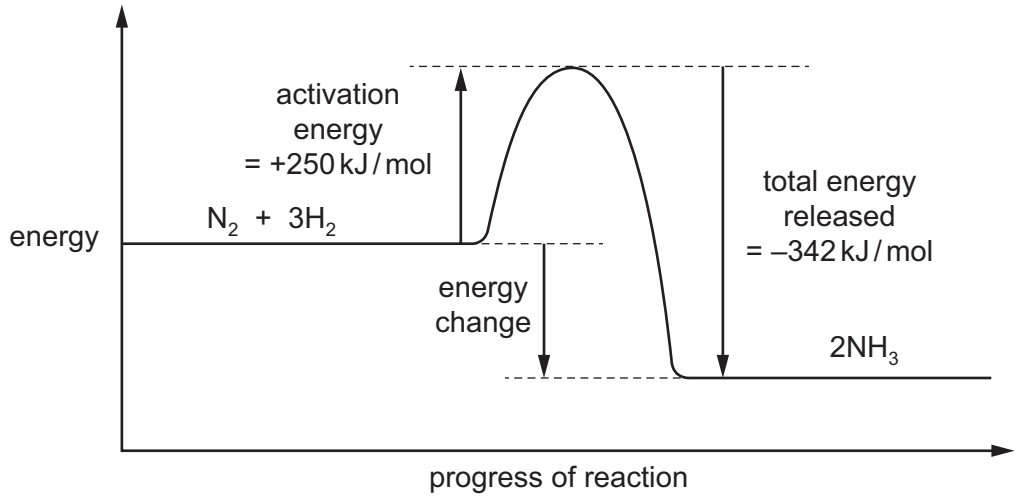

The equation for the formation of ammonia is shown.

$$N_2 + 3H_2 \rightarrow 2NH_3$$

The energy level diagram for the reaction is shown.

What is the energy change for the reaction?

A –592 kJ / mol

B –92 kJ / mol

C +92 kJ / mol

D +592 kJ / mol

14 The rate of reaction between magnesium ribbon and 2 mol / dm^3 hydrochloric acid at 25 °C to produce hydrogen gas is measured.

In another experiment, either the concentration of the hydrochloric acid or the temperature is changed. All other conditions are kept the same.

Which conditions increase the rate of reaction?

A 1 mol / dm^3 hydrochloric acid at 25 °C

B 2 mol / dm^3 hydrochloric acid at 10 °C

C 2 mol / dm^3 hydrochloric acid at 20 °C

D 3 mol / dm^3 hydrochloric acid at 25 °C

www.dynamicpapers.com

15 Methanol is prepared by the reversible reaction shown.

$$CO(g) + 2H_2(g) \rightleftharpoons CH_3OH(g)$$

The forward reaction is exothermic.

Which conditions produce the highest equilibrium yield of methanol?

	temperature	pressure
A	high	high
B	high	low
C	low	high
D	low	low

16 The thermite reaction can be used to produce iron from iron(III) oxide.

The equation for the reaction is shown.

$$2Al + Fe_2O_3 \rightarrow 2Fe + Al_2O_3$$

Which statements about this reaction are correct?

1 Aluminium is the oxidising agent.

2 Aluminium is less reactive than iron.

3 Electrons are transferred from aluminium to iron.

4 The iron in the iron(III) oxide is reduced.

A 1 and 3 **B** 1 and 4 **C** 2 and 3 **D** 3 and 4

17 In which row are the oxides correctly identified?

	acidic	basic
A	magnesium oxide, calcium oxide	sulfur dioxide, carbon dioxide
B	magnesium oxide, sulfur dioxide	carbon dioxide, calcium oxide
C	sulfur dioxide, carbon dioxide	calcium oxide, magnesium oxide
D	sulfur dioxide, magnesium oxide	calcium oxide, carbon dioxide

© UCLES 2018

www.dynamicpapers.com

18 When dilute sulfuric acid is added to solid X, a colourless solution is formed and a gas is produced.

What is X?

A copper(II) oxide

B sodium oxide

C copper(II) carbonate

D sodium carbonate

19 A few drops of methyl orange are added to a reaction mixture.

During the reaction, a gas is produced and the methyl orange turns from red to orange.

What are the reactants?

A aqueous sodium hydroxide and ammonium chloride

B aqueous sodium hydroxide and calcium carbonate

C dilute hydrochloric acid and magnesium

D dilute hydrochloric acid and aqueous sodium hydroxide

20 Some general rules for the solubility of salts in water are listed.

- Carbonates are insoluble (except ammonium carbonate, potassium carbonate and sodium carbonate).
- Chlorides are soluble (except lead(II) chloride and silver chloride).
- Nitrates are soluble.
- Sulfates are soluble (except barium sulfate, calcium sulfate and lead(II) sulfate).

Which substances produce an insoluble salt when aqueous solutions of them are mixed?

A barium chloride and magnesium nitrate

B calcium chloride and ammonium nitrate

C silver nitrate and zinc chloride

D sodium carbonate and potassium sulfate

www.dynamicpapers.com

21 Elements in Group I of the Periodic Table react with water.

Which row describes the products made in the reaction and the trend in reactivity of the elements?

	products	trend in reactivity
A	metal hydroxide and hydrogen	less reactive down the group
B	metal hydroxide and hydrogen	more reactive down the group
C	metal oxide and hydrogen	less reactive down the group
D	metal oxide and hydrogen	more reactive down the group

22 The equation shows the reaction between a halogen and aqueous bromide ions.

$$X_2 + 2Br^- \rightarrow 2X^- + Br_2$$

.....1..... .....2..... .....3.....

Which words complete gaps 1, 2 and 3?

	1	2	3
A	chlorine	brown	colourless
B	chlorine	colourless	brown
C	iodine	brown	colourless
D	iodine	colourless	brown

23 An inert gas R is used to fill weather balloons.

Which descriptions of R are correct?

	number of outer shell electrons in atoms of R	structure of gas R
A	2	diatomic molecules
B	2	single atoms
C	8	diatomic molecules
D	8	single atoms

© UCLES 2018

www.dynamicpapers.com

24 Heating copper(II) carbonate produces copper(II) oxide and carbon dioxide.

Heating the copper(II) oxide formed with carbon produces copper.

Which processes are involved in this conversion of copper(II) carbonate to copper?

A sublimation followed by oxidation

B sublimation followed by reduction

C thermal decomposition followed by oxidation

D thermal decomposition followed by reduction

25 Four metals, W, X, Y and Z, are separately reacted with water and dilute hydrochloric acid.

The results are shown.

	metal			
	W	X	Y	Z
reaction with water	fizzes	no reaction	fizzes vigorously	no reaction
reaction with dilute hydrochloric acid	fizzes	no reaction	fizzes violently	fizzes

What is the order of reactivity of the four metals starting with the least reactive?

	least reactive →			most reactive
A	X	W	Z	Y
B	X	Z	W	Y
C	Y	W	Z	X
D	Y	Z	W	X

26 Which statement about the uses of metals is **not** correct?

A Aluminium is used in aircraft because of its strength and good electrical conductivity.

B Copper is used in electrical wiring because of its good electrical conductivity.

C Stainless steel resists corrosion and is used to make cutlery.

D Transition elements are often used as catalysts.

www.dynamicpapers.com

27 Bauxite contains aluminium oxide.

Aluminium is extracted from aluminium oxide by electrolysis.

Why is cryolite added to the electrolytic cell used to extract aluminium?

A Cryolite prevents the carbon anodes being burned away.

B Cryolite removes impurities from the bauxite.

C Cryolite increases the rate at which aluminium ions are discharged.

D Molten cryolite dissolves the aluminium oxide.

28 Which statement about the Haber process is correct?

A The hydrogen used is obtained from the air.

B The nitrogen used is obtained from nitrates in the soil.

C Nitrogen reacts with hydrogen to make ammonia.

D The reaction takes place at room temperature and pressure.

29 Which statements about sulfur dioxide pollution are correct?

1 It increases the pH of rivers.

2 It damages limestone buildings.

3 It causes respiratory problems.

A 1 only **B** 2 only **C** 1 and 3 **D** 2 and 3

30 Argon is a noble gas used to fill light bulbs.

What is the approximate percentage of argon in air?

A 1% **B** 20% **C** 79% **D** 99%

www.dynamicpapers.com

31

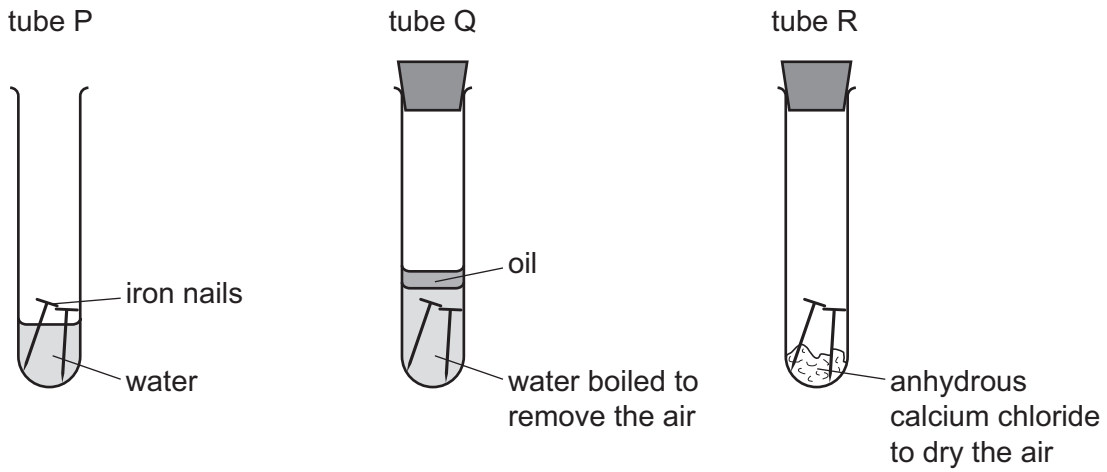

The diagrams show experiments involving the rusting of iron.

A student predicted the following results.

1 In tube P, the iron nails rust.

2 In tube Q, the iron nails do not rust.

3 In tube R, the iron nails do not rust.

Which predictions are correct?

A 1, 2 and 3 **B** 1 and 2 only **C** 1 and 3 only **D** 2 and 3 only

32 In the carbon cycle, which two processes add carbon dioxide to the atmosphere?

A combustion and carbonate formation

B combustion and photosynthesis

C combustion and respiration

D respiration and photosynthesis

33 Which statement about sulfur or one of its compounds is correct?

A Sulfur occurs naturally as the element sulfur.

B Sulfur dioxide is used to kill bacteria in drinking water.

C Sulfuric acid is a weak acid.

D Dilute sulfuric acid is a dehydrating agent.

www.dynamicpapers.com

34 What is **not** a use of lime?

A It is used as a bleach in the manufacture of wood pulp.

B It is used to desulfurise flue gases.

C It is used to neutralise acidic industrial waste.

D It is used to treat acidic soil.

35 Which equation representing a reaction of methane is correct?

A $CH_4 + Cl_2 \rightarrow CH_3Cl + HCl$

B $CH_4 + Cl_2 \rightarrow CH_4Cl_2$

C $CH_4 + Cl_2 \rightarrow CH_2Cl_2 + H_2$

D $2CH_4 + 2Cl_2 \rightarrow 2CH_3Cl + Cl_2 + H_2$

36 Which two compounds are molecules which both contain a double bond?

A ethane and ethanoic acid

B ethane and ethanol

C ethene and ethanoic acid

D ethene and ethanol

37 Ethanol can be formed by:

1 fermentation

2 reaction between steam and ethene.

Which of these processes use a catalyst?

	1	2
A	✓	✓
B	✓	✗
C	✗	✓
D	✗	✗

www.dynamicpapers.com

38 Ethanol is manufactured from ethene.

What is an advantage of this process?

A It is a continuous process.

B It has high labour costs.

C It needs high temperature and pressure.

D It uses non-renewable materials.

39 Which reaction can be used to make ethanoic acid?

A oxidation of ethanol

B oxidation of ethene

C reduction of ethanol

D reduction of ethene

40

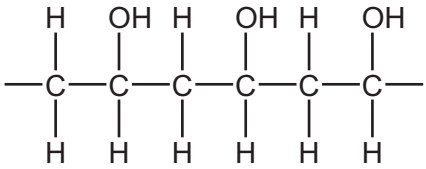

The structure of an addition polymer is shown.

Which monomer is used to make this polymer?

A

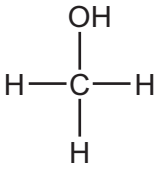

B

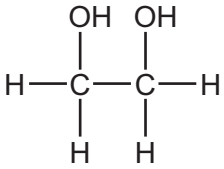

C

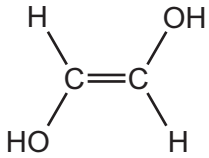

D

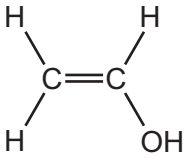

Permission to reproduce items where third-party owned material protected by copyright is included has been sought and cleared where possible. Every reasonable effort has been made by the publisher (UCLES) to trace copyright holders, but if any items requiring clearance have unwittingly been included, the publisher will be pleased to make amends at the earliest possible opportunity.

To avoid the issue of disclosure of answer-related information to candidates, all copyright acknowledgements are reproduced online in the Cambridge International Examinations Copyright Acknowledgements Booklet. This is produced for each series of examinations and is freely available to download at www.cie.org.uk after the live examination series.

Cambridge International Examinations is part of the Cambridge Assessment Group. Cambridge Assessment is the brand name of University of Cambridge Local Examinations Syndicate (UCLES), which is itself a department of the University of Cambridge.

© UCLES 2018

The Periodic Table of Elements

Key

atomic number
atomic symbol
name
relative atomic mass

Group	I	II											III	IV	V	VI	VII	VIII
							1 H hydrogen 1											2 He helium 4
	3 Li lithium 7	4 Be beryllium 9											5 B boron 11	6 C carbon 12	7 N nitrogen 14	8 O oxygen 16	9 F fluorine 19	10 Ne neon 20
	11 Na sodium 23	12 Mg magnesium 24											13 Al aluminium 27	14 Si silicon 28	15 P phosphorus 31	16 S sulfur 32	17 Cl chlorine 35.5	18 Ar argon 40
	19 K potassium 39	20 Ca calcium 40	21 Sc scandium 45	22 Ti titanium 48	23 V vanadium 51	24 Cr chromium 52	25 Mn manganese 55	26 Fe iron 56	27 Co cobalt 59	28 Ni nickel 59	29 Cu copper 64	30 Zn zinc 65	31 Ga gallium 70	32 Ge germanium 73	33 As arsenic 75	34 Se selenium 79	35 Br bromine 80	36 Kr krypton 84
	37 Rb rubidium 85	38 Sr strontium 88	39 Y yttrium 89	40 Zr zirconium 91	41 Nb niobium 93	42 Mo molybdenum 96	43 Tc technetium –	44 Ru ruthenium 101	45 Rh rhodium 103	46 Pd palladium 106	47 Ag silver 108	48 Cd cadmium 112	49 In indium 115	50 Sn tin 119	51 Sb antimony 122	52 Te tellurium 128	53 I iodine 127	54 Xe xenon 131
	55 Cs caesium 133	56 Ba barium 137	57–71 lanthanoids	72 Hf hafnium 178	73 Ta tantalum 181	74 W tungsten 184	75 Re rhenium 186	76 Os osmium 190	77 Ir iridium 192	78 Pt platinum 195	79 Au gold 197	80 Hg mercury 201	81 Tl thallium 204	82 Pb lead 207	83 Bi bismuth 209	84 Po polonium –	85 At astatine –	86 Rn radon –
	87 Fr francium –	88 Ra radium –	89–103 actinoids	104 Rf rutherfordium –	105 Db dubnium –	106 Sg seaborgium –	107 Bh bohrium –	108 Hs hassium –	109 Mt meitnerium –	110 Ds darmstadtium –	111 Rg roentgenium –	112 Cn copernicium –		114 Fl flerovium –		116 Lv livermorium –		

lanthanoids	57 La lanthanum 139	58 Ce cerium 140	59 Pr praseodymium 141	60 Nd neodymium 144	61 Pm promethium –	62 Sm samarium 150	63 Eu europium 152	64 Gd gadolinium 157	65 Tb terbium 159	66 Dy dysprosium 163	67 Ho holmium 165	68 Er erbium 167	69 Tm thulium 169	70 Yb ytterbium 173	71 Lu lutetium 175
actinoids	89 Ac actinium –	90 Th thorium 232	91 Pa protactinium 231	92 U uranium 238	93 Np neptunium –	94 Pu plutonium –	95 Am americium –	96 Cm curium –	97 Bk berkelium –	98 Cf californium –	99 Es einsteinium –	100 Fm fermium –	101 Md mendelevium –	102 No nobelium –	103 Lr lawrencium –

The volume of one mole of any gas is 24 dm^3 at room temperature and pressure (r.t.p.).