www.dynamicpapers.com

Write your name here

Surname	Other names

Centre Number | Candidate Number

Pearson Edexcel International GCSE

Mathematics A

Paper 3HR

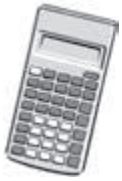

Higher Tier

Thursday 25 May 2017 – Morning
Time: 2 hours

Paper Reference
4MA0/3HR

You must have:
Ruler graduated in centimetres and millimetres, protractor, compasses, pen, HB pencil, eraser, calculator. Tracing paper may be used.

Total Marks

Instructions

- Use **black** ink or ball-point pen.
- **Fill in the boxes** at the top of this page with your name, centre number and candidate number.
- Answer **all** questions.
- Without sufficient working, correct answers may be awarded no marks.
- Answer the questions in the spaces provided – *there may be more space than you need.*
- **Calculators may be used.**
- You must **NOT** write anything on the formulae page. Anything you write on the formulae page will gain NO credit.

Information

- The total mark for this paper is 100.
- The marks for **each** question are shown in brackets – *use this as a guide as to how much time to spend on each question.*

Advice

- Read each question carefully before you start to answer it.
- Check your answers if you have time at the end.

Turn over ▶

P48488A

©2017 Pearson Education Ltd.

1/1/1/

P 4 8 4 8 8 A 0 1 2 4

Pearson

www.dynamicpapers.com

International GCSE MATHEMATICS
FORMULAE SHEET – HIGHER TIER

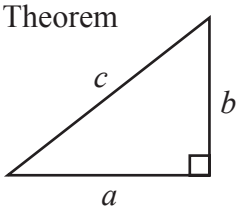

Pythagoras' Theorem

$a^2 + b^2 = c^2$

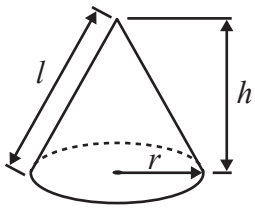

Volume of cone = $\frac{1}{3}\pi r^2 h$

Curved surface area of cone = $\pi r l$

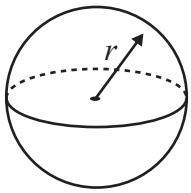

Volume of sphere = $\frac{4}{3}\pi r^3$

Surface area of sphere = $4\pi r^2$

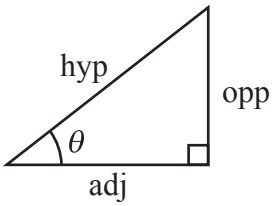

adj = hyp × cos θ
opp = hyp × sin θ
opp = adj × tan θ

or $\sin\theta = \dfrac{\text{opp}}{\text{hyp}}$

$\cos\theta = \dfrac{\text{adj}}{\text{hyp}}$

$\tan\theta = \dfrac{\text{opp}}{\text{adj}}$

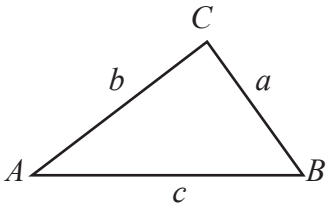

In any triangle ABC

Sine rule: $\dfrac{a}{\sin A} = \dfrac{b}{\sin B} = \dfrac{c}{\sin C}$

Cosine rule: $a^2 = b^2 + c^2 - 2bc\cos A$

Area of triangle = $\frac{1}{2}ab\sin C$

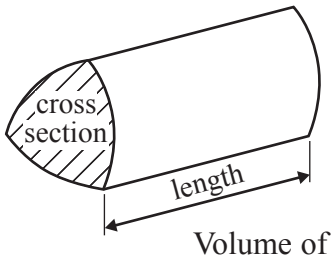

Volume of prism = area of cross section × length

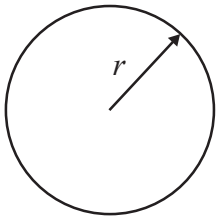

Circumference of circle = $2\pi r$

Area of circle = πr^2

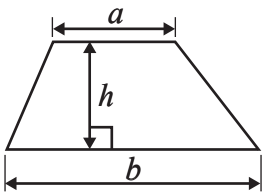

Area of a trapezium = $\frac{1}{2}(a + b)h$

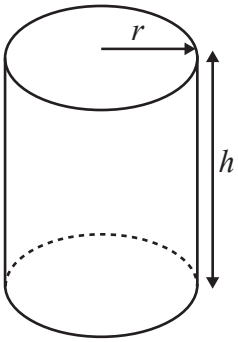

Volume of cylinder = $\pi r^2 h$

Curved surface area of cylinder = $2\pi rh$

The Quadratic Equation
The solutions of $ax^2 + bx + c = 0$, where $a \neq 0$, are given by

$$x = \frac{-b \pm \sqrt{b^2 - 4ac}}{2a}$$

DO NOT WRITE IN THIS AREA
DO NOT WRITE IN THIS AREA
DO NOT WRITE IN THIS AREA

www.dynamicpapers.com

DO NOT WRITE IN THIS AREA
DO NOT WRITE IN THIS AREA
DO NOT WRITE IN THIS AREA

Answer ALL TWENTY ONE questions.

Write your answers in the spaces provided.

You must write down all the stages in your working.

1 $a = 6$ $b = 2.84$ $c = \sqrt{5}$

Work out the value of $\dfrac{a - b}{c^2}$

.....

(Total for Question 1 is 2 marks)

2 Solve $5x - 8 = x - 10$
Show clear algebraic working.

$x =$ .....

(Total for Question 2 is 3 marks)

www.dynamicpapers.com

3

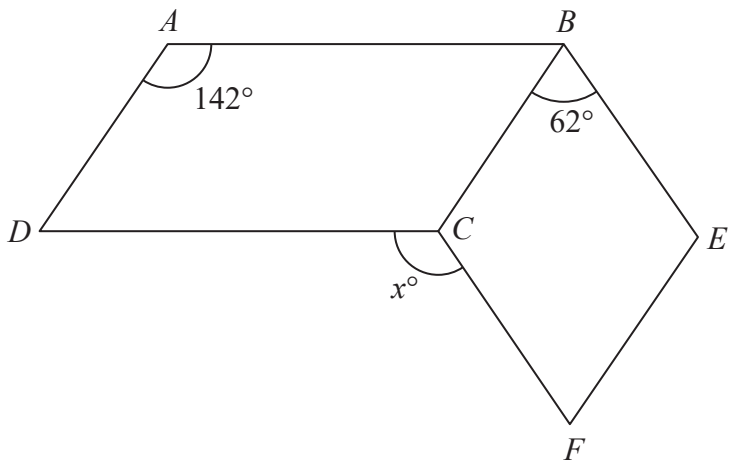

Diagram **NOT** accurately drawn

ABCD is a parallelogram.
BEFC is a rhombus.

Angle *DAB* = 142°
Angle *CBE* = 62°

Calculate the value of *x*.

x = ...

(Total for Question 3 is 3 marks)

DO NOT WRITE IN THIS AREA
DO NOT WRITE IN THIS AREA
DO NOT WRITE IN THIS AREA

www.dynamicpapers.com

DO NOT WRITE IN THIS AREA

4 The currency in Bangladesh is the taka.
1 pound (£) = 119 taka

(a) Change 3500 taka to pounds.
Give your answer correct to 2 decimal places.

£.....
(2)

The currency in Thailand is the baht.
1 pound (£) = 52 baht

(b) Change 8500 baht to taka.
Give your answer correct to the nearest whole number.

..... taka
(3)

An aeroplane takes 2 hours and 24 minutes to fly from Bangkok to Dhaka.
The aeroplane flies a distance of 1534 km.

(c) Work out the average speed of the aeroplane.
Give your answer in kilometres per hour correct to 3 significant figures.

..... kilometres per hour
(3)

(Total for Question 4 is 8 marks)

www.dynamicpapers.com

5 There is a World Peace Bell in South Korea.

At its widest, the bell has a circular cross section with a diameter of 2.5 m.

(a) Work out the circumference of a circle with diameter 2.5 m.
Give your answer correct to 3 significant figures.

..... m
(2)

The World Peace Bell in South Korea has a height of 4.7 m.
At its widest, the bell has a circular cross section with a diameter of 2.5 m.

A scale model is made of the bell.
At its widest, the scale model has a circular cross section with a diameter 10 cm.

(b) Work out the height of the scale model.
Give your answer in centimetres.

..... cm
(2)

(Total for Question 5 is 4 marks)

DO NOT WRITE IN THIS AREA
DO NOT WRITE IN THIS AREA
DO NOT WRITE IN THIS AREA

www.dynamicpapers.com

DO NOT WRITE IN THIS AREA

6 Ahmed, Beth and Cleo are three friends.

The mean age, in years, of Ahmed, Beth and Cleo is 21
The mean age, in years, of Ahmed and Beth is 19

(a) Work out Cleo's age.

..... years
(3)

Ahmed is the youngest of the three friends.
The median age, in years, of the three friends is 20

(b) Find the range of their ages.

..... years
(3)

(Total for Question 6 is 6 marks)

www.dynamicpapers.com

7 Write 336 as a product of its prime factors.
Show your working clearly.

.....

(Total for Question 7 is 3 marks)

8

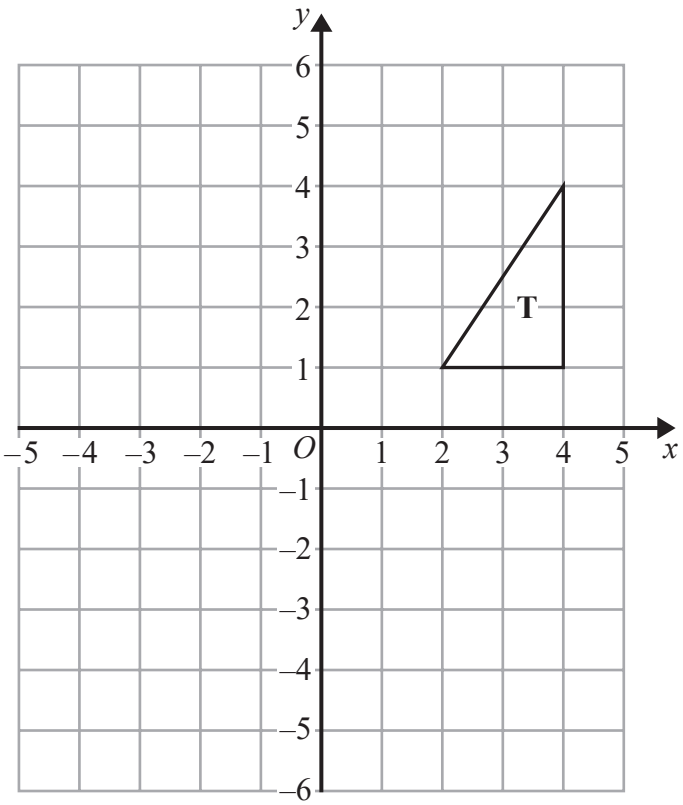

(a) On the grid above, rotate triangle **T** 90° clockwise about (0, 2).

(2)

DO NOT WRITE IN THIS AREA
DO NOT WRITE IN THIS AREA
DO NOT WRITE IN THIS AREA

P 4 8 4 8 8 A 0 8 2 4

www.dynamicpapers.com

DO NOT WRITE IN THIS AREA

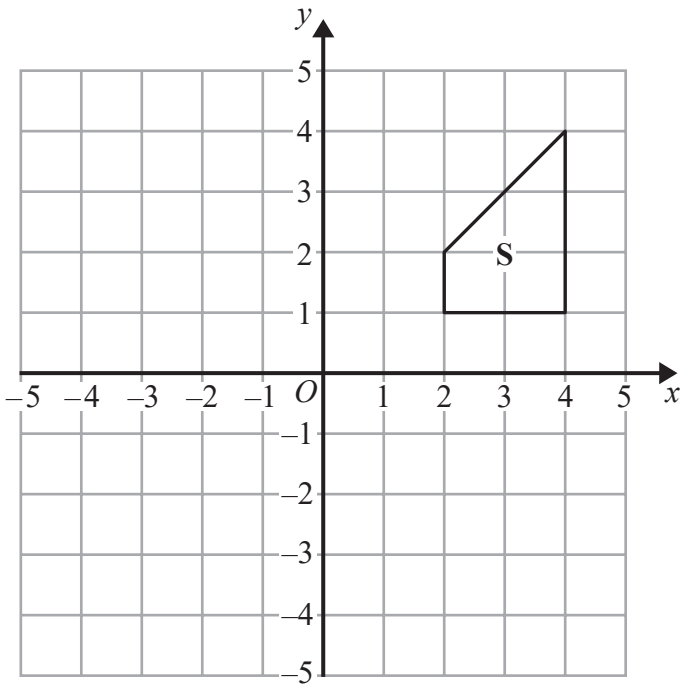

(b) On the grid, translate shape **S** by the vector $\begin{pmatrix} -1 \\ -3 \end{pmatrix}$.

(1)

(Total for Question 8 is 3 marks)

---

9 (a) Simplify $2e^2f \times 5e^3f$

.....

(2)

(b) Factorise $x^2 - 5x - 6$

.....

(2)

(Total for Question 9 is 4 marks)

www.dynamicpapers.com

10 The price of 1 kg of silver on 1st January 2010 was \$607
By 1st January 2015, the price of 1 kg of silver had decreased by 9.4%

(a) Work out the price of 1 kg of silver on 1st January 2015.
Give your answer correct to the nearest dollar (\$).

\$.....
(3)

Between 1st January 2010 and 1st January 2015, the price of 1 tonne of copper decreased by 20%

This was a decrease of \$1320

(b) Work out the price of 1 tonne of copper on 1st January 2010.

\$.....
(3)

(Total for Question 10 is 6 marks)

DO NOT WRITE IN THIS AREA
DO NOT WRITE IN THIS AREA
DO NOT WRITE IN THIS AREA

www.dynamicpapers.com

DO NOT WRITE IN THIS AREA

11 There are 9 red counters and 11 blue counters in a bag.
There are no other counters in the bag.

Emeka takes at random a counter from the bag and writes down the colour of the counter.
He puts the counter back in the bag.
Natasha takes at random a counter from the bag and writes down the colour of the counter.

(a)

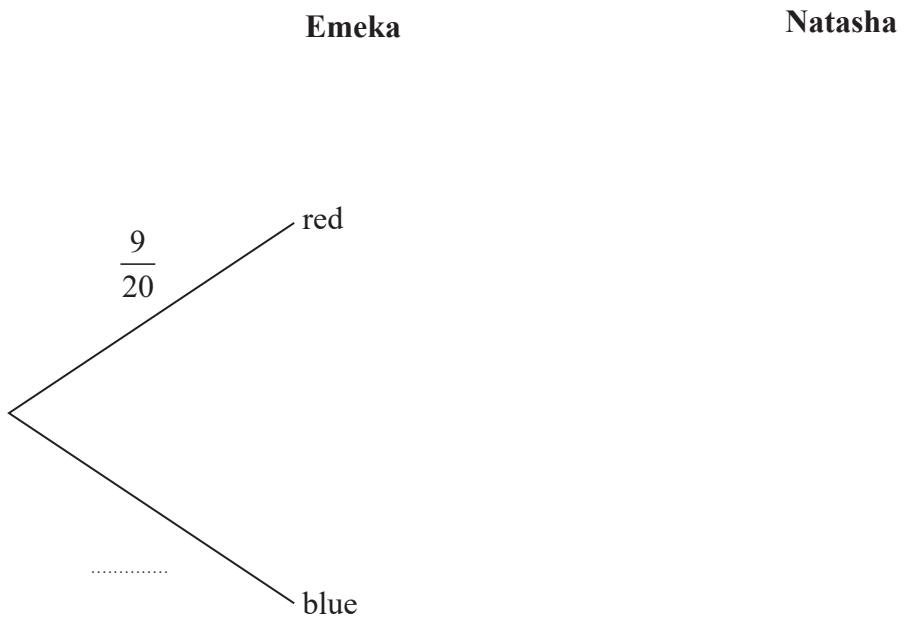

Complete the probability tree diagram.

(2)

(b) Work out the probability that Emeka takes a red counter from the bag and Natasha takes a blue counter from the bag.

.....

(2)

(c) Work out the probability that both counters taken from the bag are the same colour.

.....

(3)

(Total for Question 11 is 7 marks)

www.dynamicpapers.com

12 The table gives information about the number of males in each age group in a survey of 100 males working in Singapore in 2014.

Age (A years)	Frequency
$15 \leqslant A < 20$	2
$20 \leqslant A < 25$	7
$25 \leqslant A < 30$	9
$30 \leqslant A < 35$	10
$35 \leqslant A < 40$	11
$40 \leqslant A < 45$	12
$45 \leqslant A < 50$	12
$50 \leqslant A < 55$	12
$55 \leqslant A < 60$	11
$60 \leqslant A < 65$	14

(a) Complete the cumulative frequency table.

Age (A years)	Cumulative frequency
$15 \leqslant A < 20$	
$15 \leqslant A < 25$	
$15 \leqslant A < 30$	
$15 \leqslant A < 35$	
$15 \leqslant A < 40$	
$15 \leqslant A < 45$	
$15 \leqslant A < 50$	
$15 \leqslant A < 55$	
$15 \leqslant A < 60$	
$15 \leqslant A < 65$	

(1)

(b) On the grid, draw a cumulative frequency graph for your table.

(2)

(c) Use your graph to find an estimate for the lower quartile.

..... years

(2)

DO NOT WRITE IN THIS AREA
DO NOT WRITE IN THIS AREA
DO NOT WRITE IN THIS AREA

www.dynamicpapers.com

DO NOT WRITE IN THIS AREA
DO NOT WRITE IN THIS AREA
DO NOT WRITE IN THIS AREA

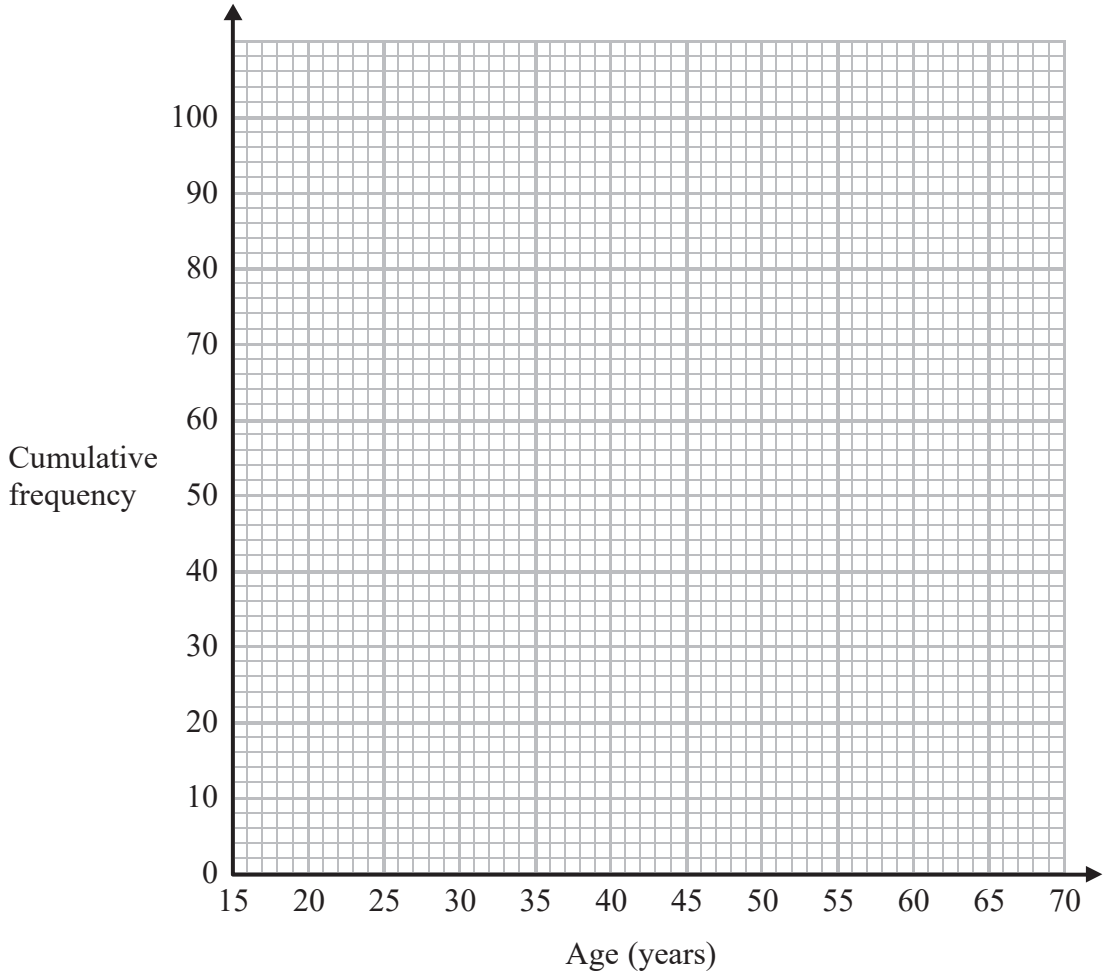

The total number of males aged under 65 working in Singapore in 2014 was 1 200 000

Using this information and your graph,

(d) work out an estimate for the number of males working in Singapore in 2014 who were less than 52 years old.

.....

(3)

(Total for Question 12 is 8 marks)

www.dynamicpapers.com

13

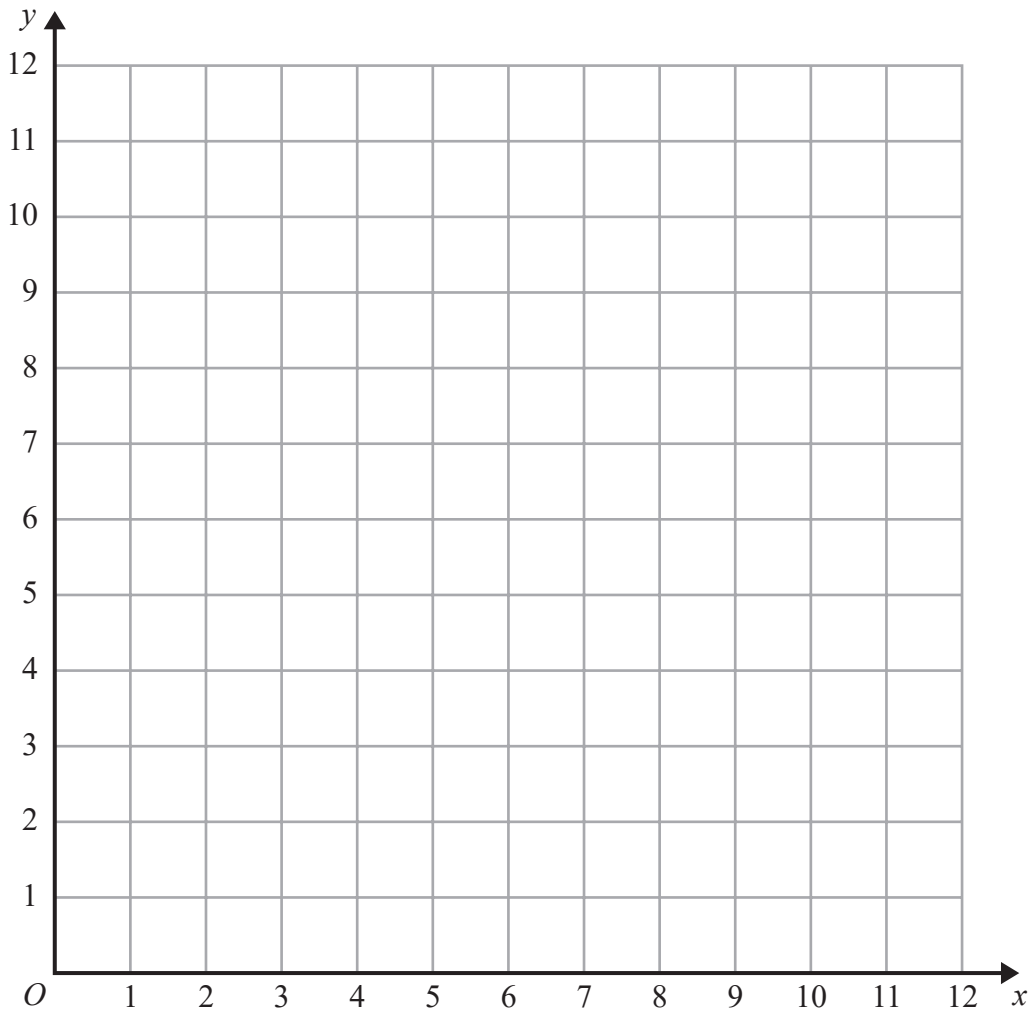

On the grid, show by shading the region defined by the inequalities

$$y > 5 \quad \text{and} \quad y < 2x + 1 \quad \text{and} \quad x + y < 10$$

Label your region **R**.

(Total for Question 13 is 3 marks)

DO NOT WRITE IN THIS AREA
DO NOT WRITE IN THIS AREA
DO NOT WRITE IN THIS AREA

www.dynamicpapers.com

DO NOT WRITE IN THIS AREA

14

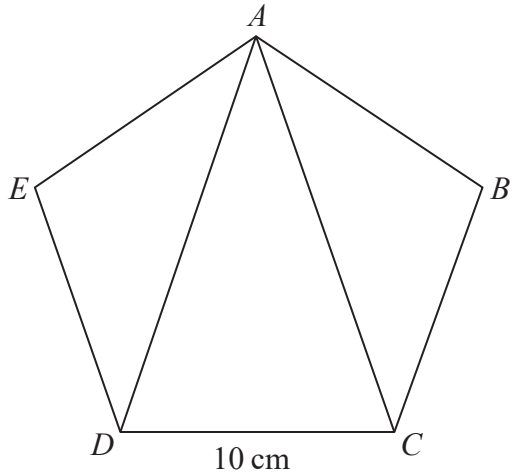

Diagram **NOT** accurately drawn

ABCDE is a regular pentagon with sides of length 10 cm.

Calculate the area of triangle *ACD*.
Give your answer correct to 3 significant figures.

.....cm^2

(Total for Question 14 is 6 marks)

www.dynamicpapers.com

15 For the curve **C** with equation

$$y = 2x^3 - 3x^2 - 12x + 9$$

(a) find $\frac{dy}{dx}$

.....

(2)

(b) Find the gradient of **C** at the point with coordinates (2, −11)

.....

(2)

The curve **C** has a gradient of –12 at the point where $x = k$ and at the point where $x = m$.
Given that $k > m$

(c) find the value of k and the value of m.

$k =$ .....

$m =$ .....

(3)

(Total for Question 15 is 7 marks)

DO NOT WRITE IN THIS AREA
DO NOT WRITE IN THIS AREA
DO NOT WRITE IN THIS AREA

www.dynamicpapers.com

DO NOT WRITE IN THIS AREA

16 Make x the subject of the formula $y = \dfrac{ax + b}{cx + d}$

.....

(Total for Question 16 is 4 marks)

www.dynamicpapers.com

17

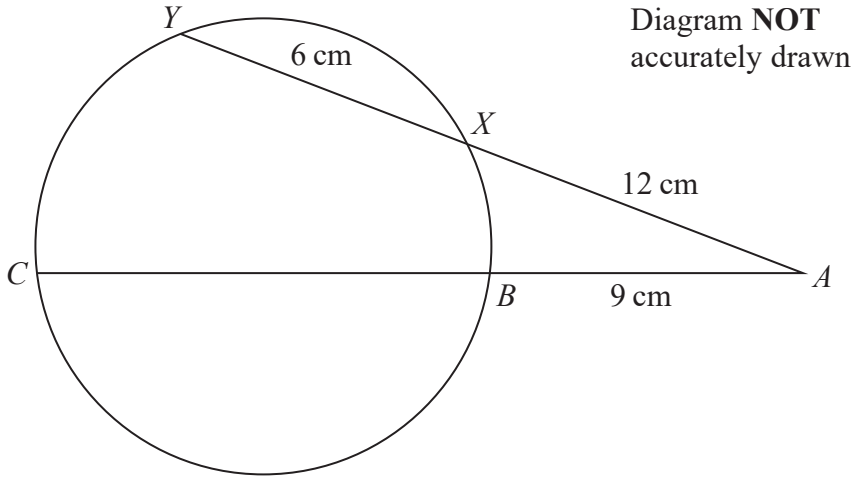

The points B, C, Y and X lie on a circle.
AXY and ABC are straight lines.
$AX = 12$ cm $\quad XY = 6$ cm $\quad AB = 9$ cm

Calculate the length of BC.

.....cm

(Total for Question 17 is 3 marks)

DO NOT WRITE IN THIS AREA
DO NOT WRITE IN THIS AREA
DO NOT WRITE IN THIS AREA

www.dynamicpapers.com

DO NOT WRITE IN THIS AREA

18 Solve the simultaneous equations

$$y^2 + 4x = 12$$

$$2x + 3y = 10$$

Show clear algebraic working.

.....

(Total for Question 18 is 6 marks)

www.dynamicpapers.com

19

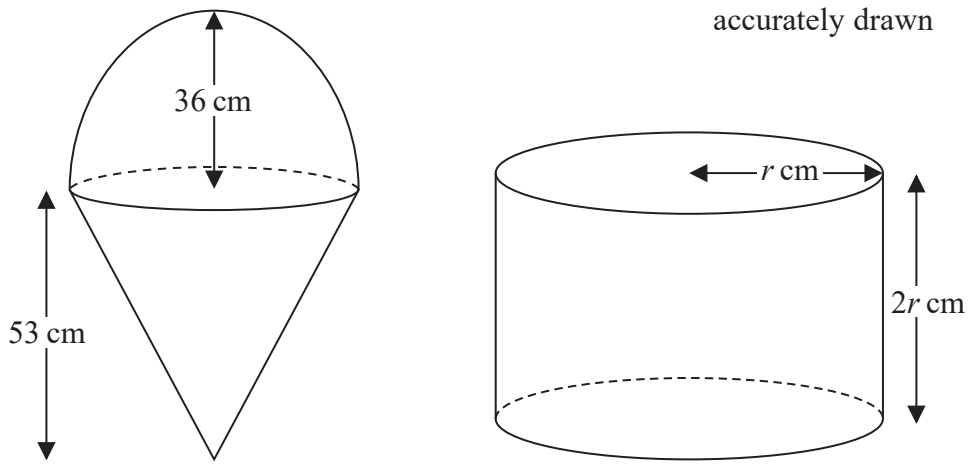

Diagram **NOT** accurately drawn

The diagram shows two solid shapes, shape **A** and shape **B**.
Shape **A** is made of a hemisphere and a cone.
Shape **B** is a cylinder.

A **B**

For shape **A**

radius of the hemisphere is 36 cm
radius of the base of the cone is 36 cm
height of the cone is 53 cm

For shape **B**

radius of the cylinder is r cm
height of the cylinder is $2r$ cm

The volume of shape **A** = the volume of shape **B**

Calculate the height of shape **B**.

DO NOT WRITE IN THIS AREA
DO NOT WRITE IN THIS AREA
DO NOT WRITE IN THIS AREA

www.dynamicpapers.com

DO NOT WRITE IN THIS AREA

DO NOT WRITE IN THIS AREA

DO NOT WRITE IN THIS AREA

.....cm

(Total for Question 19 is 6 marks)

www.dynamicpapers.com

20 $k = 2^p - 1$ where p is an integer >1

$N = k^2 - 1$

Show that 2^{p+1} is a factor of N

(Total for Question 20 is 3 marks)

DO NOT WRITE IN THIS AREA
DO NOT WRITE IN THIS AREA
DO NOT WRITE IN THIS AREA

www.dynamicpapers.com

DO NOT WRITE IN THIS AREA

21

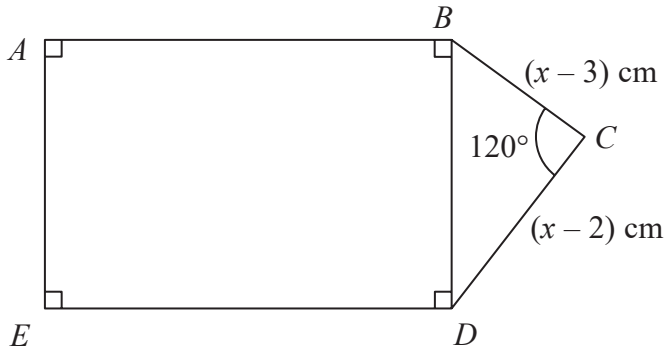

Diagram **NOT** accurately drawn

Here is a shape *ABCDE*.

ABDE is a rectangle in which $AB = 2BD$
BCD is a triangle in which angle $BCD = 120°$

$BC = (x - 3)$ cm $\qquad CD = (x - 2)$ cm

The area of the rectangle *ABDE* is S cm^2

Show that S can be expressed in the form $S = ax^2 + bx + c$
where a, b and c are integers to be found.

$S =$ .....

(Total for Question 21 is 5 marks)

TOTAL FOR PAPER IS 100 MARKS

www.dynamicpapers.com

DO NOT WRITE IN THIS AREA
DO NOT WRITE IN THIS AREA
DO NOT WRITE IN THIS AREA

BLANK PAGE

Do NOT write on this page