www.dynamicpapers.com

Cambridge Assessment International Education

Cambridge IGCSE™

COMBINED SCIENCE **0653/23**

Paper 2 Multiple Choice (Extended) **October/November 2020**

45 minutes

You must answer on the multiple choice answer sheet.

You will need: Multiple choice answer sheet
Soft clean eraser
Soft pencil (type B or HB is recommended)

INSTRUCTIONS

- There are **forty** questions on this paper. Answer **all** questions.
- For each question there are four possible answers **A**, **B**, **C** and **D**. Choose the **one** you consider correct and record your choice in soft pencil on the multiple choice answer sheet.
- Follow the instructions on the multiple choice answer sheet.
- Write in soft pencil.
- Write your name, centre number and candidate number on the multiple choice answer sheet in the spaces provided unless this has been done for you.
- Do **not** use correction fluid.
- Do **not** write on any bar codes.
- You may use a calculator.

INFORMATION

- The total mark for this paper is 40.
- Each correct answer will score one mark. A mark will not be deducted for a wrong answer.
- Any rough working should be done on this question paper.
- The Periodic Table is printed in the question paper.

This document has **16** pages. Blank pages are indicated.

IB20 11_0653_23/4RP
© UCLES 2020

www.dynamicpapers.com

1

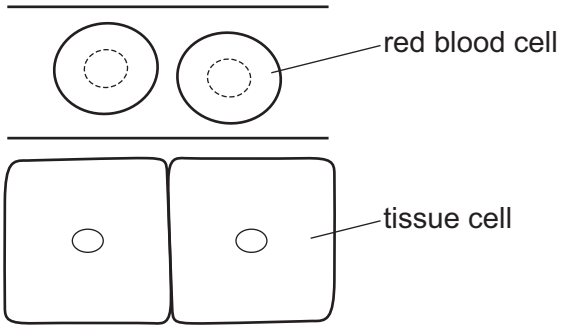

The diagram shows two red blood cells inside a capillary and two tissue cells near this capillary.

How does the oxygen in the red blood cells reach the tissue cells?

A by absorption

B by diffusion

C by respiration

D by transpiration

2

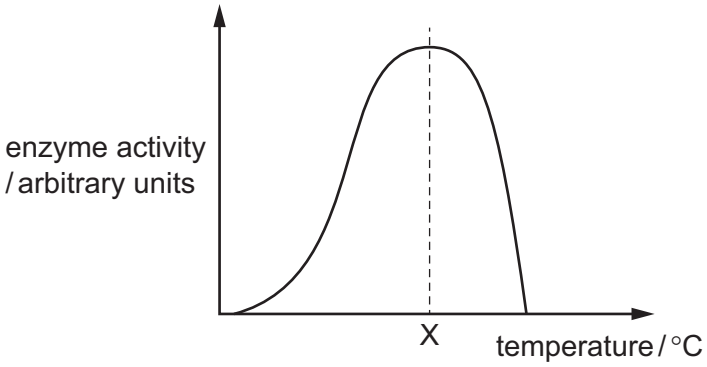

The diagram shows how the activity of an enzyme changes with temperature.

This enzyme works in the human body.

What is the most likely value of temperature X?

A 10 °C **B** 40 °C **C** 70 °C **D** 100 °C

3 Which row shows the results of mechanical digestion?

	food is broken down into		
	smaller pieces	smaller molecules	soluble molecules
A	✗	✓	✓
B	✗	✗	✓
C	✓	✗	✗
D	✓	✗	✓

© UCLES 2020

www.dynamicpapers.com

4 Protease breaks down protein.

What is the protein broken down into?

A amino acids

B fatty acids

C glycerol

D starch

5

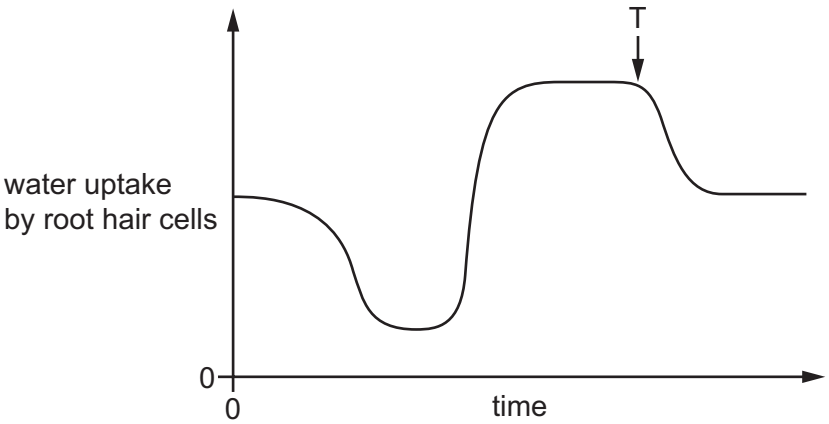

The graph shows the uptake of water by root hair cells over many hours during a day.

What could have caused the change in the rate of uptake at T?

A decrease in temperature

B decrease in humidity

C increase in light intensity

D increase in temperature

6 How does mucus benefit the gas exchange system?

A It absorbs carbon monoxide before it reaches the alveoli.

B It prevents friction between the air and the trachea.

C It removes the nicotine in cigarette smoke.

D It traps pathogens.

7 Which shows the balanced chemical equation for aerobic respiration?

A $6CO_2 + C_6H_{12}O_6 \rightarrow 6O_2 + 6H_2O$

B $6CO_2 + 6H_2O \rightarrow C_6H_{12}O_6 + 6O_2$

C $C_6H_{12}O_6 + 6O_2 \rightarrow 6CO_2 + 6H_2O$

D $6O_2 + 6H_2O \rightarrow 6CO_2 + C_6H_{12}O_6$

www.dynamicpapers.com

8 A person's body secretes adrenaline in response to a frightening experience.

Which statement is correct?

A The person's blood glucose concentration decreases.

B The person's breathing rate does not change.

C The person's pulse rate increases.

D The person's pupils become narrower.

www.dynamicpapers.com

9

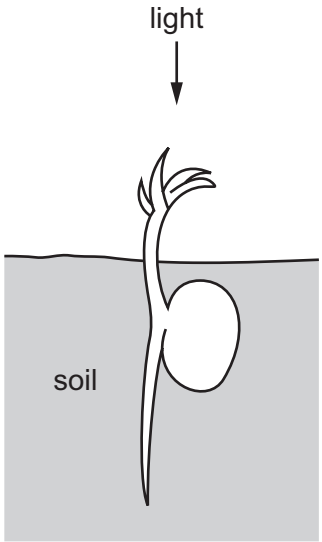

The diagram shows a germinating seed.

What does the germinating seed show?

	shoot	root
A	negative phototropism	negative gravitropism
B	negative phototropism	positive gravitropism
C	positive phototropism	negative gravitropism
D	positive phototropism	positive gravitropism

10 Which row describes asexual reproduction?

	number of parents	a zygote is produced	offspring identical to the parent
A	1	no	yes
B	1	yes	no
C	2	no	yes
D	2	yes	no

www.dynamicpapers.com

11

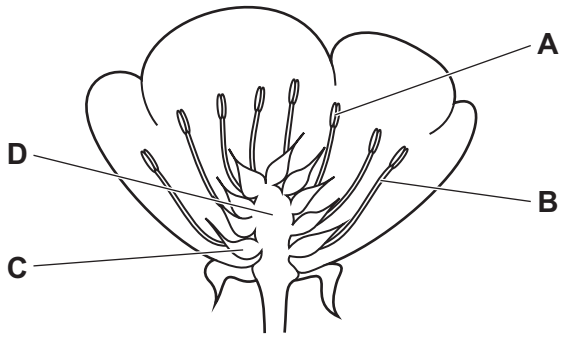

The diagram shows a section through a buttercup flower.

Which structure produces pollen grains?

12

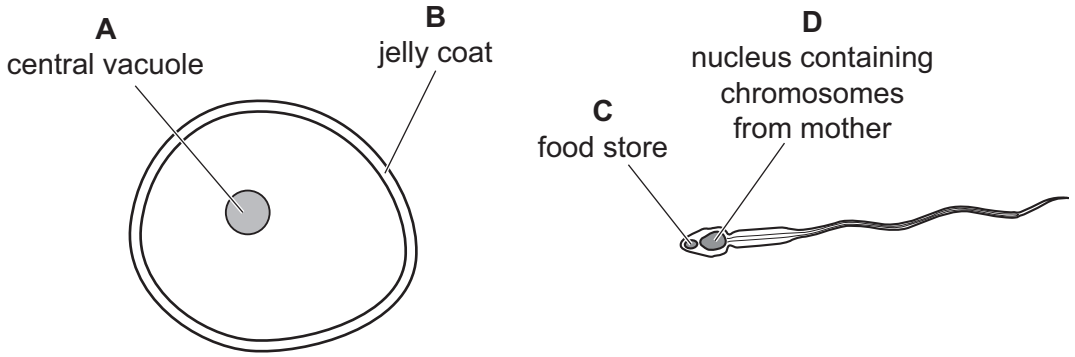

The diagram shows a male gamete and a female gamete.

Which label is correct?

13 Some stages in the process of eutrophication are listed.

1 reduction in dissolved oxygen

2 increased aerobic respiration by decomposers

3 increased availability of nitrates

4 death of organisms requiring dissolved oxygen

5 increased growth of producers and increased decomposition after death of producers

In which sequence do these stages take place?

A $1 \rightarrow 4 \rightarrow 3 \rightarrow 5 \rightarrow 2$

B $3 \rightarrow 1 \rightarrow 5 \rightarrow 2 \rightarrow 4$

C $3 \rightarrow 5 \rightarrow 2 \rightarrow 1 \rightarrow 4$

D $4 \rightarrow 3 \rightarrow 1 \rightarrow 2 \rightarrow 5$

www.dynamicpapers.com

14 The temperature and pressure of oxygen in two different containers are shown.

	temperature / °C	pressure / kN/m^2
container 1	20	200
container 2	50	150

Which statement about the oxygen molecules in container 1 compared to container 2 is correct?

A In container 1 they are closer together and moving faster.

B In container 1 they are closer together and moving slower.

C In container 1 they are further apart and moving faster.

D In container 1 they are further apart and moving slower.

15

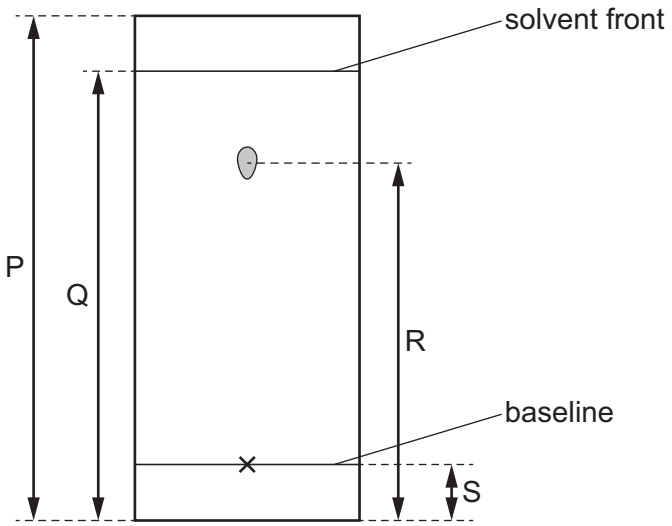

A pure sample of a coloured dye is tested using chromatography.

The chromatogram obtained is shown.

How is the R_f value of the dye calculated?

A $\frac{R}{P}$ **B** $\frac{R}{Q}$ **C** $\frac{R-S}{Q-S}$ **D** $\frac{R-S}{P-S}$

16 Which statement describes a mixture?

A It contains molecules made from the same type of atom.

B It contains only one type of atom.

C It contains two different types of atom joined by chemical bonds.

D It contains two different types of atom that can be separated by physical processes.

www.dynamicpapers.com

17 Which equation is **not** correctly balanced?

A $Ca + 2H_2O \rightarrow Ca(OH)_2 + H_2$

B $CaCO_3 + 2HCl \rightarrow CaCl_2 + H_2O + CO_2$

C $CaO + 2HCl \rightarrow CaCl_2 + H_2O$

D $Ca(OH)_2 + 2HCl \rightarrow CaCl_2 + H_2O$

18 What happens to cations during electrolysis?

A They gain electrons.

B They gain oxygen.

C They lose electrons.

D They lose oxygen.

19

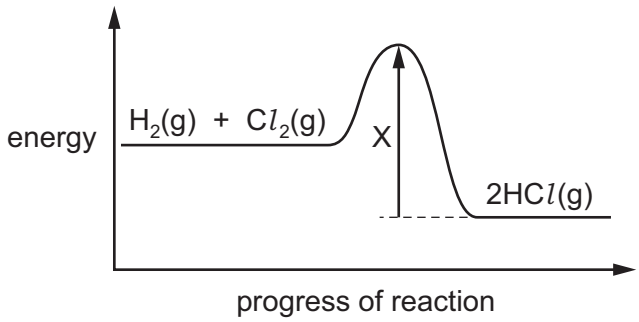

The equation and the energy level diagram for the reaction between hydrogen and chlorine are shown.

$$H_2(g) + Cl_2(g) \rightarrow 2HCl(g)$$

Which statement about this reaction is correct?

A The reaction is endothermic.

B The products have less energy than the reactants.

C X is the activation energy.

D More bonds are being broken than are being formed.

www.dynamicpapers.com

20 Dilute hydrochloric acid reacts with solid calcium carbonate.

Decreasing the temperature and diluting the acid both decrease the rate of reaction.

Which statement explains why these changes cause the rate of reaction to decrease?

A Both result in the acid particles having less energy.

B Both result in a lower proportion of collisions between reacting particles being successful.

C Both result in fewer acid particles per cm^3 of solution.

D Both result in a lower frequency of collisions between reacting particles.

21 The equation for the reaction between zinc oxide and copper is shown.

$$ZnO + Cu \rightarrow Zn + CuO$$

Which statement about this reaction is correct?

A Copper is the oxidising agent.

B Copper oxide is being oxidised.

C Zinc is the reducing agent.

D Zinc oxide is being reduced.

22 Which two substances both react with dilute sulfuric acid to make the salt magnesium sulfate?

A magnesium carbonate and magnesium chloride

B magnesium chloride and magnesium nitrate

C magnesium oxide and magnesium carbonate

D magnesium oxide and magnesium nitrate

www.dynamicpapers.com

23 Acid X reacts with metal Y.

A colourless gas is given off and a pale green solution is produced.

Two tests are carried out on the solution.

test	reagent(s) added	result
1	aqueous silver nitrate and nitric acid	white precipitate
2	aqueous sodium hydroxide	green precipitate

What are acid X and metal Y?

	acid	metal
A	hydrochloric	iron
B	hydrochloric	zinc
C	sulfuric	iron
D	sulfuric	zinc

24 X, Y and Z are elements in Group VII.

X reacts with potassium iodide but not with potassium bromide.

Y reacts with potassium bromide but not with sodium chloride.

Z does not react with potassium bromide or with potassium iodide.

What are X, Y and Z?

	X	Y	Z
A	bromine	chlorine	iodine
B	bromine	iodine	chlorine
C	chlorine	bromine	iodine
D	iodine	chlorine	bromine

© UCLES 2020

www.dynamicpapers.com

25 Some physical properties of four elements are shown.

Which element can act as a catalyst?

	melting point / °C	conductivity as a solid	density / g/cm^3
A	98	good	0.97
B	113	poor	2.07
C	1455	good	8.9
D	1683	poor	2.32

26 Which method is used to extract copper from copper(II) oxide?

A dissolving copper(II) oxide in hydrochloric acid and then filtering

B dissolving copper(II) oxide in water and then filtering

C heating the copper(II) oxide

D heating the copper(II) oxide mixed with carbon

27 Which statement describes a hydrocarbon?

A a compound that burns to form carbon dioxide and hydrogen

B a compound that contains carbon and hydrogen only

C a compound that only contains ionic bonds

D a compound that reacts easily with metals

28

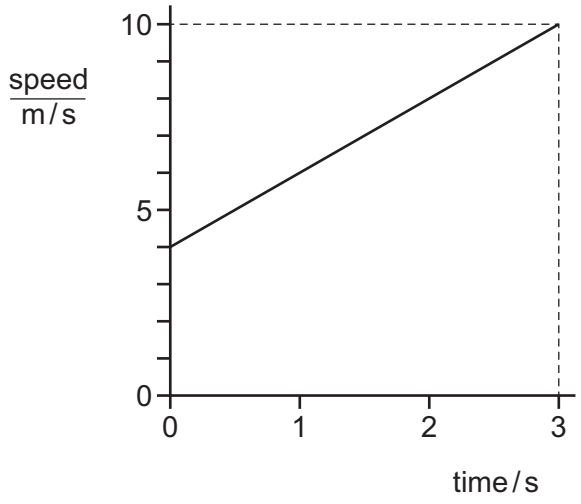

The diagram shows a speed–time graph for an object.

What is the average speed of the object?

A 2.0 m/s **B** 4.0 m/s **C** 7.0 m/s **D** 10 m/s

www.dynamicpapers.com

29 A load is hung from a spring. Measurements are taken to determine the spring constant of the spring.

Which calculation is used to obtain the spring constant?

A $\frac{\text{extension of spring}}{\text{mass of load}}$

B $\frac{\text{extension of spring}}{\text{weight of load}}$

C $\frac{\text{mass of load}}{\text{extension of spring}}$

D $\frac{\text{weight of load}}{\text{extension of spring}}$

30

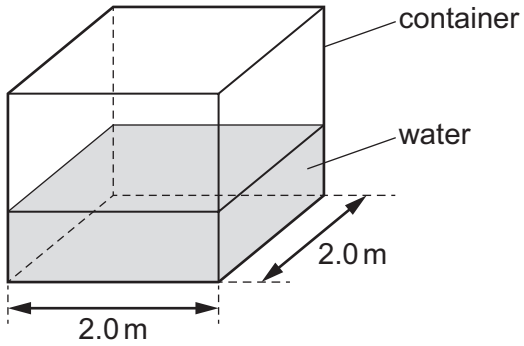

A container has a square base of side 2.0 m.

The pressure due to the water on the base of the container is 20 000 N / m^2.

What is the force due to the water on the base of the container?

A 5000 N **B** 10 000 N **C** 40 000 N **D** 80 000 N

31 A crane raises a mass of 200 kg through a vertical distance of 12 m.

The gravitational field strength *g* is 10 N / kg.

How much work is done on the mass?

A 17 J **B** 170 J **C** 2400 J **D** 24 000 J

32 A car of mass 1200 kg travels at a speed of 15 m / s.

The speed of the car now increases to 25 m / s.

What is the increase in the kinetic energy of the car?

A 60 000 J **B** 135 000 J **C** 240 000 J **D** 375 000 J

www.dynamicpapers.com

33 For which energy resource is the Sun the only source?

A geothermal

B natural gas

C nuclear

D tidal

34 The molecules in a substance vibrate about fixed positions.

The substance is now cooled.

Which row gives the state of the substance and the effect of cooling on the distance between its molecules?

	state of substance	effect on distance between molecules
A	solid	decreases
B	solid	increases
C	liquid	decreases
D	liquid	increases

35 In which states of matter can convection occur?

	in a solid	in a liquid	in a gas
A	no	no	yes
B	no	yes	yes
C	yes	no	no
D	yes	yes	no

www.dynamicpapers.com

36

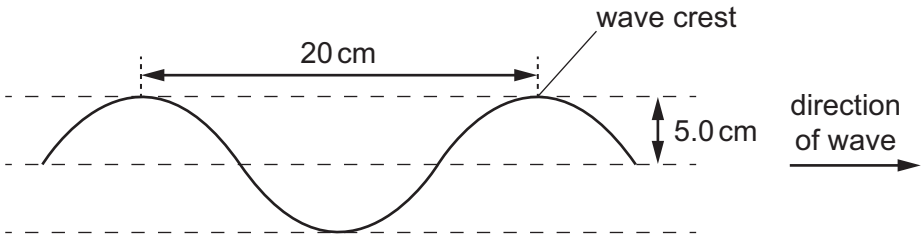

The diagram shows a section of a rope.

Four wave crests pass a point on the rope every second.

Each wave crest travels 80 cm in one second.

What is the speed of the wave?

A 4.0 cm / s **B** 5.0 cm / s **C** 20 cm / s **D** 80 cm / s

37

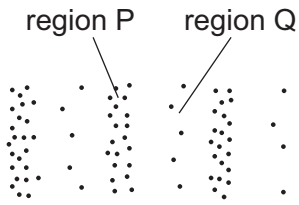

The diagram represents a wave in air. Molecules are closer together in region P than they are in region Q.

What are the names of regions P and Q, and which type of wave is represented?

	region P	region Q	type of wave
A	compression	rarefaction	longitudinal
B	compression	rarefaction	transverse
C	rarefaction	compression	longitudinal
D	rarefaction	compression	transverse

38 A power supply causes a current in a circuit.

The electromotive force (e.m.f.) of the power supply and the resistance of the circuit are both changed.

Which pair of changes **must** result in a smaller current in the circuit?

	e.m.f.	resistance
A	decreased	decreased
B	decreased	increased
C	increased	decreased
D	increased	increased

www.dynamicpapers.com

39 A circuit includes a lamp, a switch and an ammeter. The switch is open.

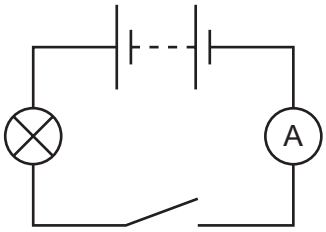

The switch is now closed and the ammeter displays the current reading shown.

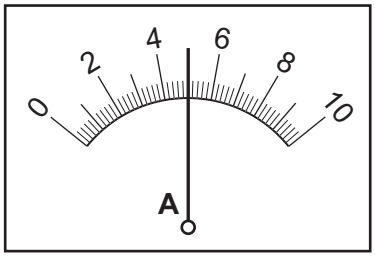

The switch remains closed for 20 seconds before it is opened again.

What is the charge that flows while the switch is closed?

A 0.25 C **B** 4.0 C **C** 90 C **D** 100 C

40 What is the purpose of a fuse in an electrical appliance?

A to maintain the correct current in the appliance

B to maintain the correct voltage across the appliance

C to prevent the insulation around the cables from becoming too thin

D to protect the wires from overheating when the current is too large

Permission to reproduce items where third-party owned material protected by copyright is included has been sought and cleared where possible. Every reasonable effort has been made by the publisher (UCLES) to trace copyright holders, but if any items requiring clearance have unwittingly been included, the publisher will be pleased to make amends at the earliest possible opportunity.

To avoid the issue of disclosure of answer-related information to candidates, all copyright acknowledgements are reproduced online in the Cambridge Assessment International Education Copyright Acknowledgements Booklet. This is produced for each series of examinations and is freely available to download at www.cambridgeinternational.org after the live examination series.

Cambridge Assessment International Education is part of the Cambridge Assessment Group. Cambridge Assessment is the brand name of the University of Cambridge Local Examinations Syndicate (UCLES), which itself is a department of the University of Cambridge.

© UCLES 2020

www.dynamicpapers.com

The Periodic Table of Elements

Key

atomic number
atomic symbol
name
relative atomic mass

Group I	Group II											Group III	Group IV	Group V	Group VI	Group VII	Group VIII
							1 **H** hydrogen 1										2 **He** helium 4
3 **Li** lithium 7	4 **Be** beryllium 9											5 **B** boron 11	6 **C** carbon 12	7 **N** nitrogen 14	8 **O** oxygen 16	9 **F** fluorine 19	10 **Ne** neon 20
11 **Na** sodium 23	12 **Mg** magnesium 24											13 **Al** aluminium 27	14 **Si** silicon 28	15 **P** phosphorus 31	16 **S** sulfur 32	17 **Cl** chlorine 35.5	18 **Ar** argon 40
19 **K** potassium 39	20 **Ca** calcium 40	21 **Sc** scandium 45	22 **Ti** titanium 48	23 **V** vanadium 51	24 **Cr** chromium 52	25 **Mn** manganese 55	26 **Fe** iron 56	27 **Co** cobalt 59	28 **Ni** nickel 59	29 **Cu** copper 64	30 **Zn** zinc 65	31 **Ga** gallium 70	32 **Ge** germanium 73	33 **As** arsenic 75	34 **Se** selenium 79	35 **Br** bromine 80	36 **Kr** krypton 84
37 **Rb** rubidium 85	38 **Sr** strontium 88	39 **Y** yttrium 89	40 **Zr** zirconium 91	41 **Nb** niobium 93	42 **Mo** molybdenum 96	43 **Tc** technetium –	44 **Ru** ruthenium 101	45 **Rh** rhodium 103	46 **Pd** palladium 106	47 **Ag** silver 108	48 **Cd** cadmium 112	49 **In** indium 115	50 **Sn** tin 119	51 **Sb** antimony 122	52 **Te** tellurium 128	53 **I** iodine 127	54 **Xe** xenon 131
55 **Cs** caesium 133	56 **Ba** barium 137	57–71 lanthanoids	72 **Hf** hafnium 178	73 **Ta** tantalum 181	74 **W** tungsten 184	75 **Re** rhenium 186	76 **Os** osmium 190	77 **Ir** iridium 192	78 **Pt** platinum 195	79 **Au** gold 197	80 **Hg** mercury 201	81 **Tl** thallium 204	82 **Pb** lead 207	83 **Bi** bismuth 209	84 **Po** polonium –	85 **At** astatine –	86 **Rn** radon –
87 **Fr** francium –	88 **Ra** radium –	89–103 actinoids	104 **Rf** rutherfordium –	105 **Db** dubnium –	106 **Sg** seaborgium –	107 **Bh** bohrium –	108 **Hs** hassium –	109 **Mt** meitnerium –	110 **Ds** darmstadtium –	111 **Rg** roentgenium –	112 **Cn** copernicium –		114 **Fl** flerovium –		116 **Lv** livermorium –		

lanthanoids	57 **La** lanthanum 139	58 **Ce** cerium 140	59 **Pr** praseodymium 141	60 **Nd** neodymium 144	61 **Pm** promethium –	62 **Sm** samarium 150	63 **Eu** europium 152	64 **Gd** gadolinium 157	65 **Tb** terbium 159	66 **Dy** dysprosium 163	67 **Ho** holmium 165	68 **Er** erbium 167	69 **Tm** thulium 169	70 **Yb** ytterbium 173	71 **Lu** lutetium 175
actinoids	89 **Ac** actinium –	90 **Th** thorium 232	91 **Pa** protactinium 231	92 **U** uranium 238	93 **Np** neptunium –	94 **Pu** plutonium –	95 **Am** americium –	96 **Cm** curium –	97 **Bk** berkelium –	98 **Cf** californium –	99 **Es** einsteinium –	100 **Fm** fermium –	101 **Md** mendelevium –	102 **No** nobelium –	103 **Lr** lawrencium –

The volume of one mole of any gas is 24 dm^3 at room temperature and pressure (r.t.p.).

© UCLES 2020