www.dynamicpapers.com

Cambridge IGCSE

Cambridge International Examinations
Cambridge International General Certificate of Secondary Education

CANDIDATE NAME	

CENTRE NUMBER						CANDIDATE NUMBER				

1682856973

COMBINED SCIENCE **0653/51**

Paper 5 Practical Test **October/November 2016**

1 hour 30 minutes

Candidates answer on the Question Paper.

Additional Materials: As listed in the Confidential Instructions.

READ THESE INSTRUCTIONS FIRST

Write your Centre number, candidate number and name on all the work you hand in.
Write in dark blue or black pen.
You may use an HB pencil for any diagrams or graphs.
Do not use staples, paper clips, glue or correction fluid.
DO **NOT** WRITE IN ANY BARCODES.

Answer **all** questions.
Electronic calculators may be used.
You may lose marks if you do not show your working or if you do not use appropriate units.
Notes for Use in Qualitative Analysis for this paper are printed on page 12.

At the end of the examination, fasten all your work securely together.
The number of marks is given in brackets [ ] at the end of each question or part question.

For Examiner's Use	
1	
2	
3	
Total	

This document consists of **11** printed pages and **1** blank page.

DC (KN/SG) 131256/2
© UCLES 2016

CAMBRIDGE International Examinations

www.dynamicpapers.com

1 Solution **J** contains a mixture of two salts with the same anion. One of the cations in **J** is the ammonium ion. Solid **L** is an element.

You are going to carry out some experiments to identify the anion, the other cation in **J** and the element **L**.

(a) Carry out tests in test-tubes to identify the other cation and the anion in solution **J**, choosing **only** from the following reagents.

barium nitrate solution
dilute nitric acid
silver nitrate solution
sodium hydroxide solution

Use only small amounts of solution **J** for each test.

Record the tests, observations and conclusions which identify the other cation and the anion in **J**.

cation

test .....

.....

.....

observations .....

.....

.....

conclusion .....

anion

test .....

.....

.....

observations .....

.....

.....

conclusion .....

[4]

www.dynamicpapers.com

(b) (i)
- Place a spatula-full of solid **L** in a test-tube. Add dilute hydrochloric acid until the test-tube is half-full.
- Warm the test-tube gently for a short time to increase the rate of reaction.
- Test the gas produced.
- Stir carefully and allow the mixture to react for a further three minutes.
- Record your observations, the gas test and result of the gas test and the name of the gas produced.
- **Keep the mixture for (b)(ii).**

observations .....

.....

.....

gas test and result .....

.....

.....

gas produced .....

[4]

(ii) Filter the mixture from **(b)(i)** into a large test-tube.

Slowly add sodium hydroxide solution to the filtrate in the large test-tube until there are no further changes.

Record your observations and identify the element **L**.

observations .....

.....

.....

element **L** is .....

[2]

www.dynamicpapers.com

2

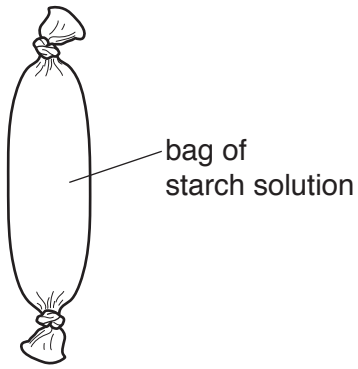

Fig. 2.1

You are going to investigate the movement of molecules through a membrane.

(a) Read through the whole of the question and then complete the headings in Table 2.1. [2]

- Take a piece of dialysis tubing. It is closed at one end with a knot.
- Rub gently at the open end to separate the sides and open the end without the knot.
- Using a syringe, add 2 cm^3 of starch solution to the inside of the dialysis tubing. Take care not to spill any on the outside of the dialysis tubing. Tie the open end with a knot to enclose the starch solution inside and make a soft tubing bag, as shown in Fig. 2.1.

- Rinse the outside of the bag with water and dry the outside with a paper towel, ensuring that there is no starch solution on the outside, particularly in the creases by the knots. Place the bag on a clean paper towel.
- Repeat the procedure to make another bag of starch solution with the second piece of dialysis tubing.

(b) (i) In Table 2.1, record the colour of the starch solution inside the tubing bags for time = 0. [1]

- Half fill beaker **A** with water.

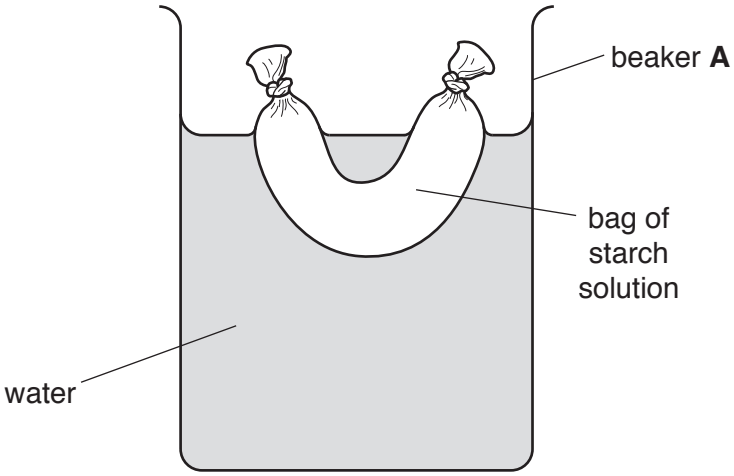

Fig. 2.2

- Place one bag into beaker **A** as shown in Fig. 2.2. Push gently with the stirring rod to submerge the centre of the bag if necessary.

www.dynamicpapers.com

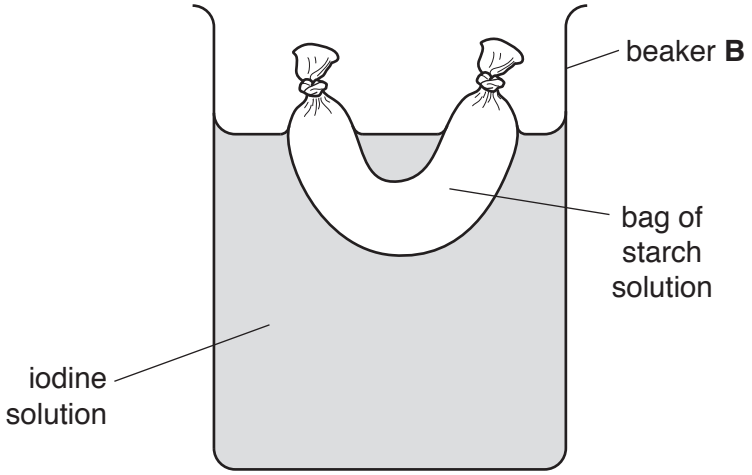

Fig. 2.3

- Beaker **B** contains iodine solution. Place the second bag into beaker **B** as shown in Fig. 2.3. Use the stirring rod to gently submerge the centre of the bag if necessary.
- Take care, as iodine solution can stain skin and clothing.

(ii) Start the stopwatch and record in Table 2.1 the colour of the solution inside the tubing bags every 2 minutes for 10 minutes. [3]

Table 2.1

...../.....	.....	.....
0		
2		
4		
6		
8		
10		

www.dynamicpapers.com

(c) Dialysis tubing allows some molecules to pass through it, but starch molecules are too large to pass through.

Use this information and your results for beaker **B** to explain your observations.

.....

.....

.....

.....[3]

(d) Amylase is an enzyme that breaks down starch into reducing sugar.

Predict what you would observe if you now add amylase to the contents of the bag in beaker **B** and leave it in a warm place for a few minutes. Do **not** carry out this procedure.

.....

.....[1]

© UCLES 2016

www.dynamicpapers.com

3 You are going to investigate the period of a simple pendulum and determine a value for the acceleration due to gravity.

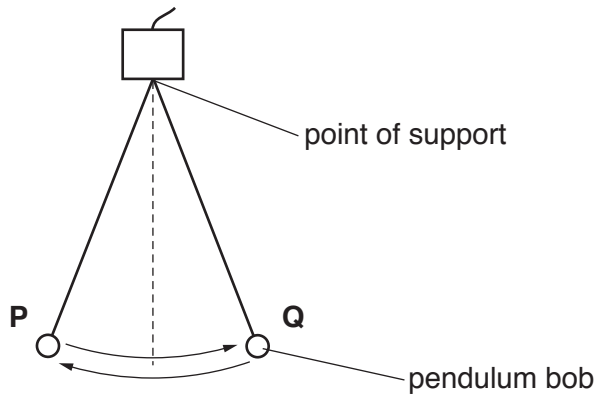

Fig. 3.1

The period of a pendulum is the time for one complete swing (oscillation) of the pendulum. This is shown in Fig. 3.1, where the period is the time taken for the bob to swing from **P** to **Q** and back to **P** again.

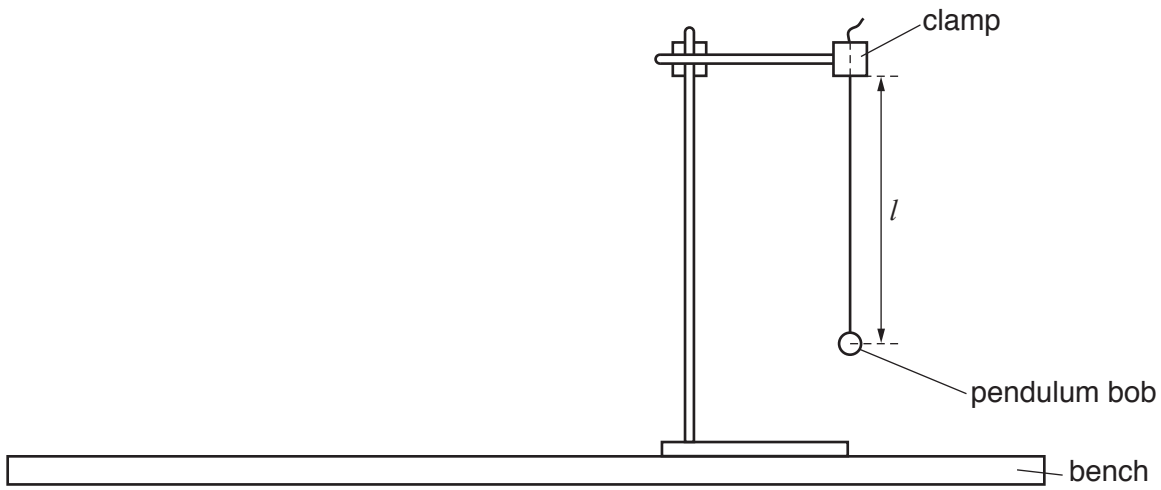

Fig. 3.2

The pendulum has been set up for you as shown in Fig. 3.2.

The length l of the pendulum is the distance from the point of support to the centre of the pendulum bob.

The pendulum has been set up for you with a length l of 60.0 cm.

www.dynamicpapers.com

(a) **(i)** Give the pendulum bob a small sideways displacement (between 5 cm and 10 cm) and release it so that it oscillates.

Measure and record in Table 3.1 the time taken for 20 oscillations.

Record this time to one decimal place. [1]

(ii) Adjust the length l of the pendulum until it is 50.0 cm.

Repeat the procedure described in **(a)(i)**. [1]

(iii) Repeat the procedure in **(a)(i)** for lengths l of 40.0 cm, 30.0 cm and 20.0 cm. [1]

Table 3.1

l / cm	time for 20 oscillations / s	period T / s	T^2 / s^2
60.0			
50.0			
40.0			
30.0			
20.0			

(b) **(i)** Use your results in Table 3.1 to calculate the period T of the pendulum for each set of readings. Remember that the period is the time for **one** oscillation.

Record your values in Table 3.1. [1]

(ii) Calculate the value of T^2 for each set of readings and record in Table 3.1 your values to one decimal place. [1]

© UCLES 2016

www.dynamicpapers.com

(c)

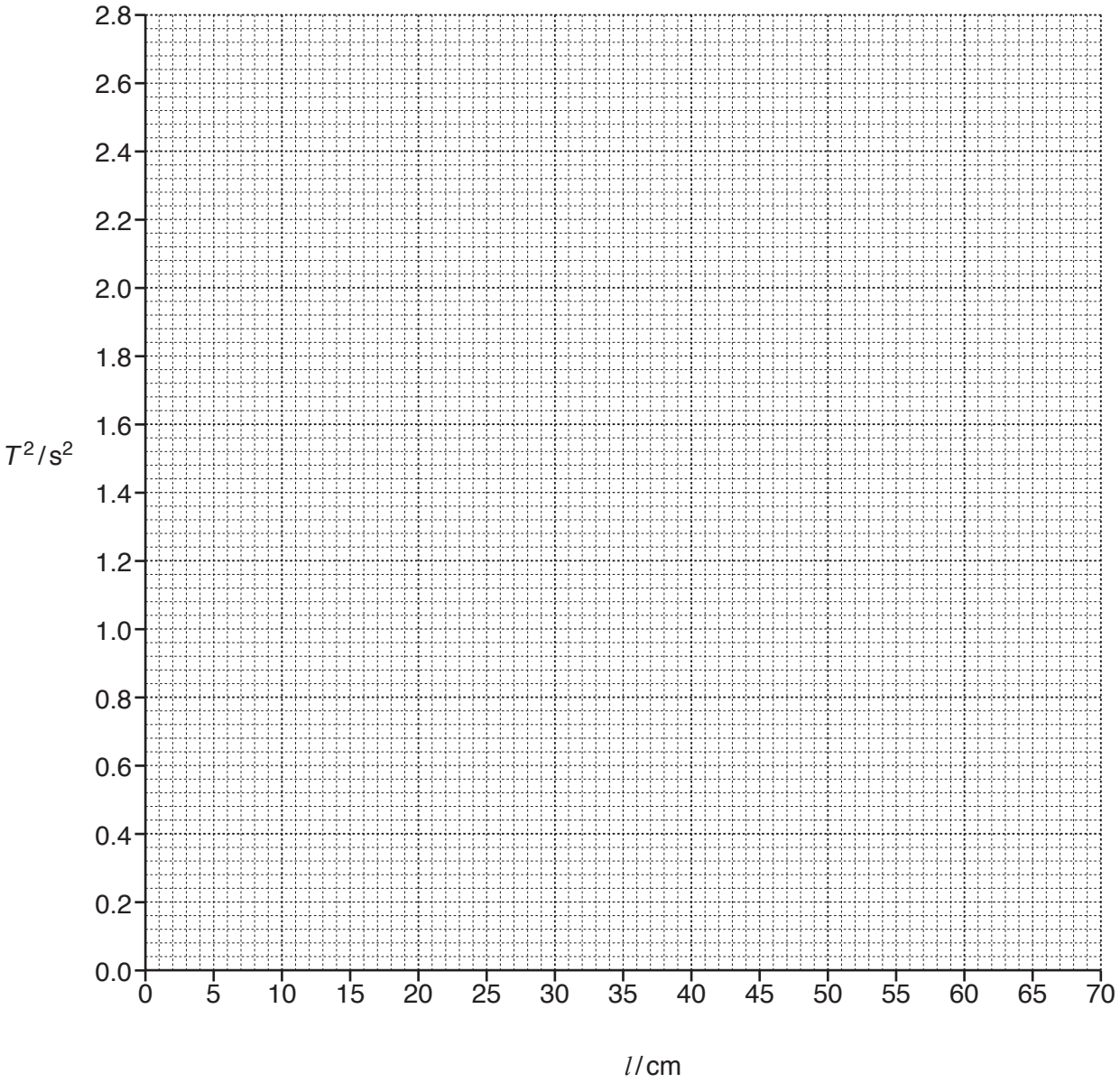

(i) On the grid provided, plot a graph of T^2 (vertical axis) against l (horizontal axis). Start both axes of your graph from the origin (0, 0). Draw the best-fit straight line.

[2]

(ii) Calculate the gradient of your line. Show all working and indicate on your graph the values you chose to enable the gradient to be calculated.

gradient of line = …….....[2]

www.dynamicpapers.com

(d) The acceleration due to gravity g is given by the equation shown.

$$g = \frac{0.395}{\text{gradient}}$$

Use this equation to calculate a value for g.

g = ...m / s^2 [1]

www.dynamicpapers.com

BLANK PAGE

www.dynamicpapers.com

NOTES FOR USE IN QUALITATIVE ANALYSIS

Tests for anions

anion	*test*	*test result*
carbonate (CO_3^{2-})	add dilute acid	effervescence, carbon dioxide produced
chloride (Cl^-) [in solution]	acidify with dilute nitric acid, then add aqueous silver nitrate	white ppt.
nitrate (NO_3^-) [in solution]	add aqueous sodium hydroxide, then aluminium foil; warm carefully	ammonia produced
sulfate (SO_4^{2-}) [in solution]	acidify with dilute nitric acid, then add aqueous barium nitrate	white ppt.

Tests for aqueous cations

cation	*effect of aqueous sodium hydroxide*	*effect of aqueous ammonia*
ammonium (NH_4^+)	ammonia produced on warming	–
copper(II) (Cu^{2+})	light blue ppt., insoluble in excess	light blue ppt., soluble in excess, giving a dark blue solution
iron(II) (Fe^{2+})	green ppt., insoluble in excess	green ppt., insoluble in excess
iron(III) (Fe^{3+})	red-brown ppt., insoluble in excess	red-brown ppt., insoluble in excess
zinc (Zn^{2+})	white ppt., soluble in excess, giving a colourless solution	white ppt., soluble in excess, giving a colourless solution

Tests for gases

gas	*test and test result*
ammonia (NH_3)	turns damp red litmus paper blue
carbon dioxide (CO_2)	turns limewater milky
chlorine (Cl_2)	bleaches damp litmus paper
hydrogen (H_2)	‘pops’ with a lighted splint
oxygen (O_2)	relights a glowing splint

Permission to reproduce items where third-party owned material protected by copyright is included has been sought and cleared where possible. Every reasonable effort has been made by the publisher (UCLES) to trace copyright holders, but if any items requiring clearance have unwittingly been included, the publisher will be pleased to make amends at the earliest possible opportunity.

To avoid the issue of disclosure of answer-related information to candidates, all copyright acknowledgements are reproduced online in the Cambridge International Examinations Copyright Acknowledgements Booklet. This is produced for each series of examinations and is freely available to download at www.cie.org.uk after the live examination series.

Cambridge International Examinations is part of the Cambridge Assessment Group. Cambridge Assessment is the brand name of University of Cambridge Local Examinations Syndicate (UCLES), which is itself a department of the University of Cambridge.

© UCLES 2016