www.dynamicpapers.com

Cambridge International Examinations
Cambridge International General Certificate of Secondary Education

COMBINED SCIENCE **0653/13**

Paper 1 Multiple Choice **October/November 2015**

45 minutes

Additional Materials: Multiple Choice Answer Sheet
Soft clean eraser
Soft pencil (type B or HB is recommended)

READ THESE INSTRUCTIONS FIRST

Write in soft pencil.
Do not use staples, paper clips, glue or correction fluid.
Write your name, Centre number and candidate number on the Answer Sheet in the spaces provided unless this has been done for you.
DO **NOT** WRITE IN ANY BARCODES.

There are **forty** questions on this paper. Answer **all** questions. For each question there are four possible answers **A**, **B**, **C** and **D**.
Choose the **one** you consider correct and record your choice in **soft pencil** on the separate Answer Sheet.

Read the instructions on the Answer Sheet very carefully.

Each correct answer will score one mark. A mark will not be deducted for a wrong answer.
Any rough working should be done in this booklet.
A copy of the Periodic Table is printed on page 20.
Electronic calculators may be used.

This document consists of **18** printed pages and **2** blank pages.

© UCLES 2015

www.dynamicpapers.com

1 What are three characteristics of living organisms?

	characteristic 1	characteristic 2	characteristic 3
A	breathing	reproduction	sensitivity
B	digestion	growth	movement
C	excretion	nutrition	transpiration
D	nutrition	reproduction	sensitivity

2

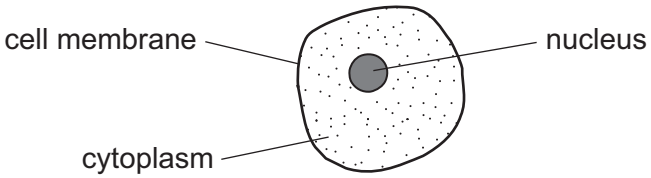

The diagram shows a liver cell, as seen using a light microscope.

Which of the labelled structures would also be present in a palisade cell?

A all of them

B cell membrane only

C cell membrane and cytoplasm only

D cytoplasm and nucleus only

© UCLES 2015

www.dynamicpapers.com

3

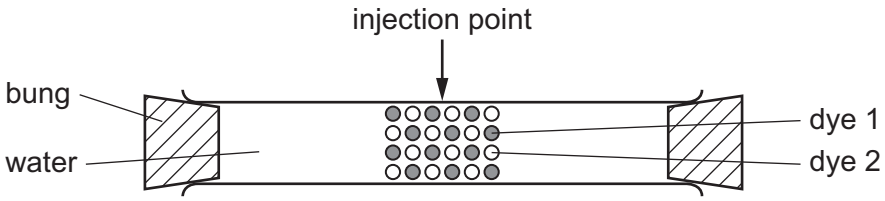

A student carries out an experiment to investigate diffusion.
Two dyes are injected into the middle of a sealed tube of water.
The diagram shows the particles of dye in the tube just after the dyes are injected.

The tube is left for an hour.

Which diagram shows the distribution of the particles of dye after this time?

A

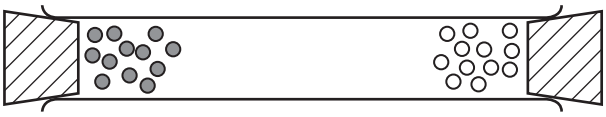

B

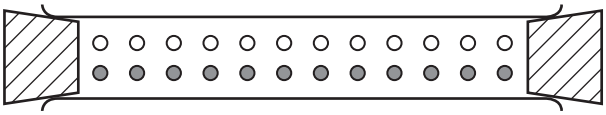

C

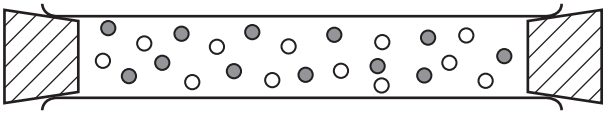

D

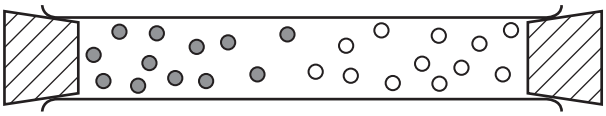

4

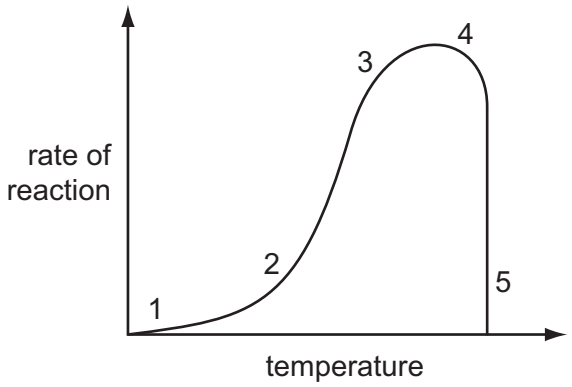

The graph shows the effect of temperature on the rate of an enzyme-controlled reaction.

Where on the graph has all the enzyme been denatured?

A 1 **B** 2 and 3 **C** 3 and 4 **D** 5

www.dynamicpapers.com

5

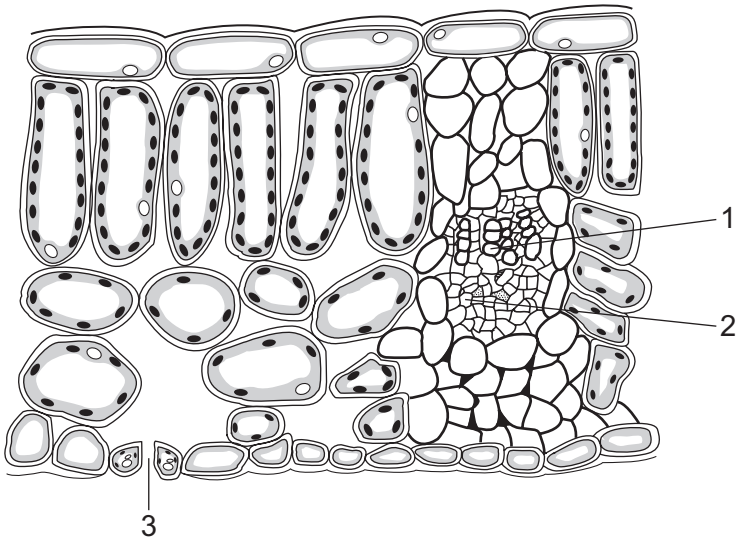

The diagram shows a section through a leaf.

Where does carbon dioxide enter the leaf and where does water leave?

	carbon dioxide enters	water leaves
A	1	2
B	1	3
C	3	1
D	3	3

6

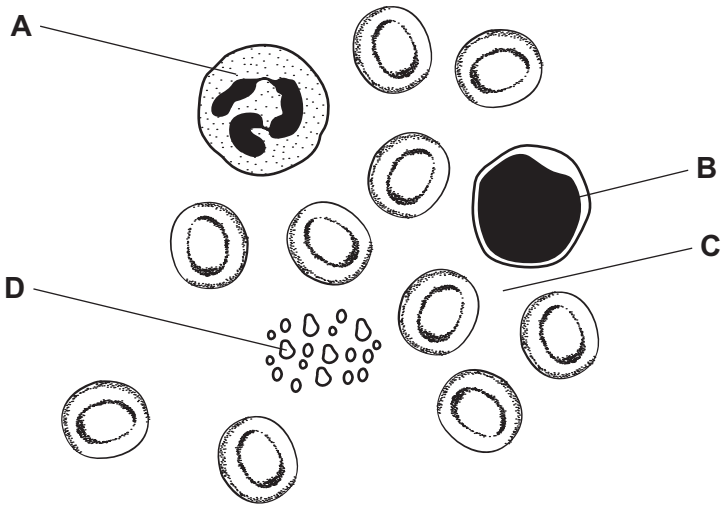

The drawing shows some blood, as it appears under the microscope.

Which part carries glucose to muscles?

www.dynamicpapers.com

7

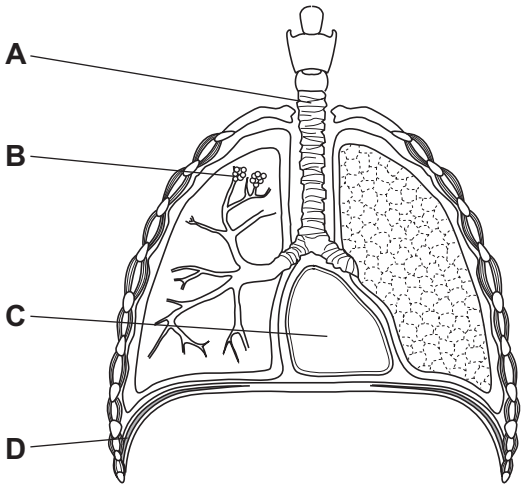

The diagram shows some structures in the human thorax (chest).

Into which part does carbon dioxide pass immediately after leaving the blood?

www.dynamicpapers.com

8 Carbon dioxide turns limewater milky (cloudy).

Which diagram shows apparatus being used to demonstrate that expired air contains more carbon dioxide than inspired air?

A

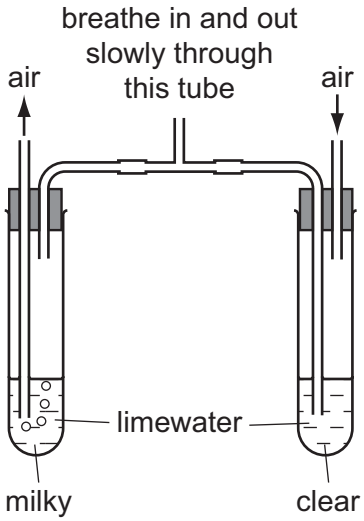

B

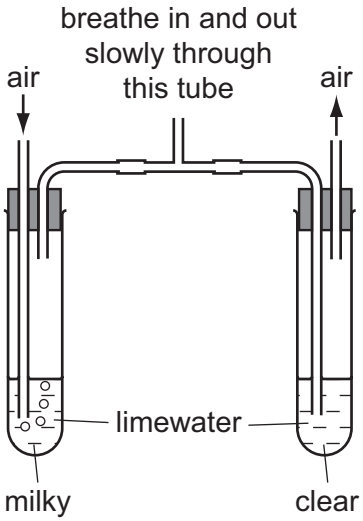

C

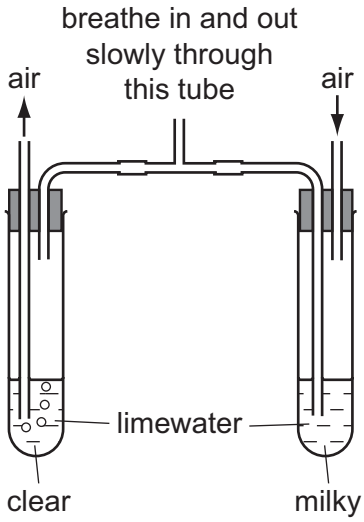

D

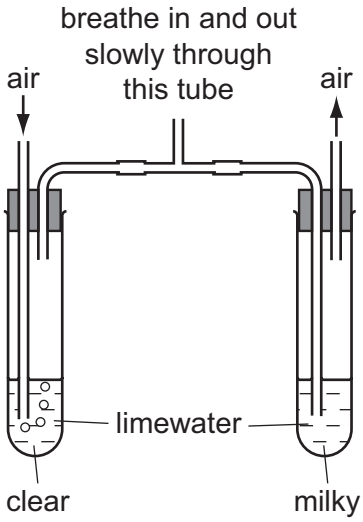

9 Which are effects of the hormone adrenaline?

	increase in blood glucose concentration	decrease in pulse rate
A	✓	✓
B	✓	✗
C	✗	✓
D	✗	✗

www.dynamicpapers.com

10

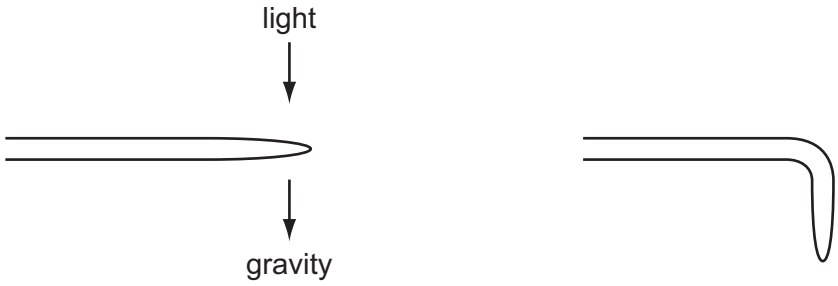

The diagram shows the root of a plant exposed to light and gravity, and the same root a day later.

Light does **not** influence the growth of roots in this plant.

Which row shows how the root has responded?

	geotropism	phototropism
A	grows away from the stimulus	no response
B	grows towards the stimulus	no response
C	no response	grows away from the stimulus
D	no response	grows towards the stimulus

11 Which structure in a flower produces pollen?

A sepal

B stamen

C stigma

D style

12

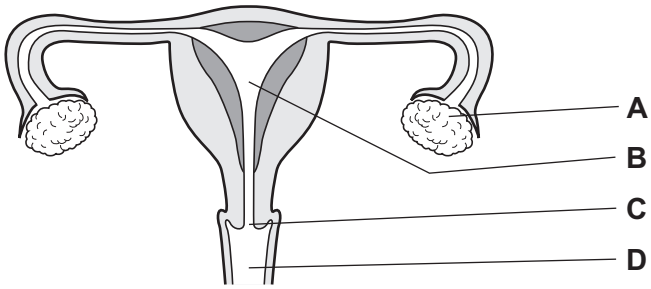

The diagram shows the female reproductive system.

Which labelled structure is the cervix?

www.dynamicpapers.com

13

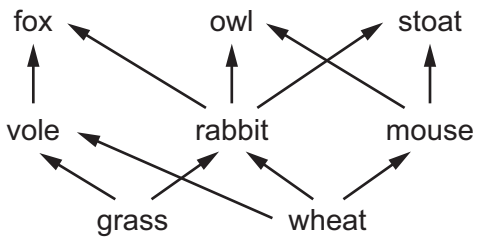

The diagram shows a food web.

Which food chain is part of this food web?

A grass → mouse → owl

B grass → vole → stoat

C wheat → mouse → owl

D wheat → vole → stoat

14

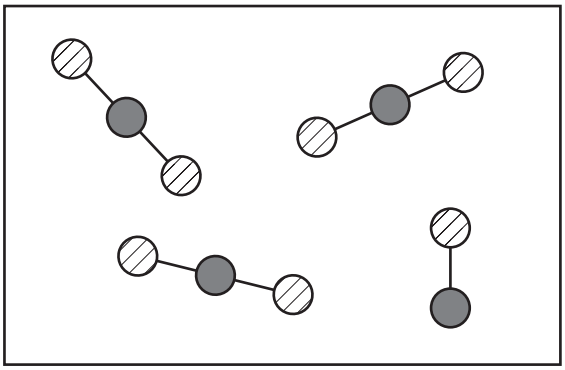

The diagram represents a mixture of carbon dioxide, CO_2, and carbon monoxide, CO.

Which statement is correct?

A The mixture contains 4 elements.

B The mixture contains 4 molecules.

C The mixture contains 11 elements.

D The mixture contains 11 molecules.

www.dynamicpapers.com

15

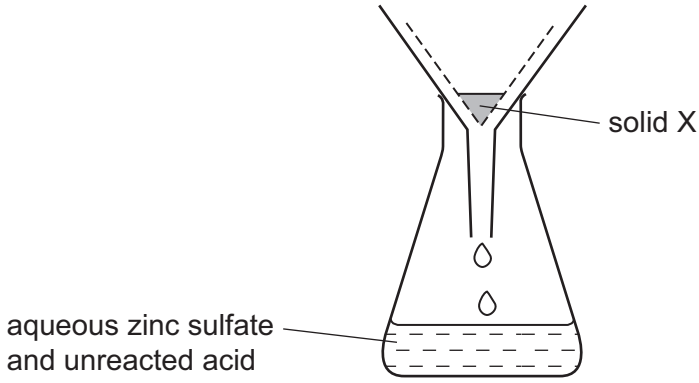

In an experiment, a mixture of 0.5 g of copper and 3 g of zinc is added to an excess of dilute sulfuric acid.

The copper acts as a catalyst.

After all the zinc has dissolved, the resulting mixture is filtered.

What is solid X and what is its mass?

	solid X	mass of pure X
A	copper	less than 0.5 g
B	copper	0.5 g
C	copper(II) oxide	0.5 g
D	copper(II) oxide	greater than 0.5 g

16 Element Y has a proton number of 18 and a nucleon number of 40.

Which statements about element Y are correct?

1 It has 40 neutrons in its nucleus.

2 It has 22 electrons.

3 It is unreactive.

4 It is in Group 0 of the Periodic Table.

A 1 and 2 **B** 2 and 3 **C** 2 and 4 **D** 3 and 4

17

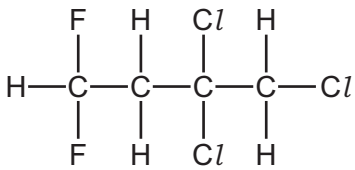

The structure of a compound is shown.

What is the formula of the compound?

A $CHClF$ **B** $C_4H_5Cl_2F_2$ **C** $C_4H_5Cl_3F_2$ **D** $C_4H_5Cl_3F$

www.dynamicpapers.com

18

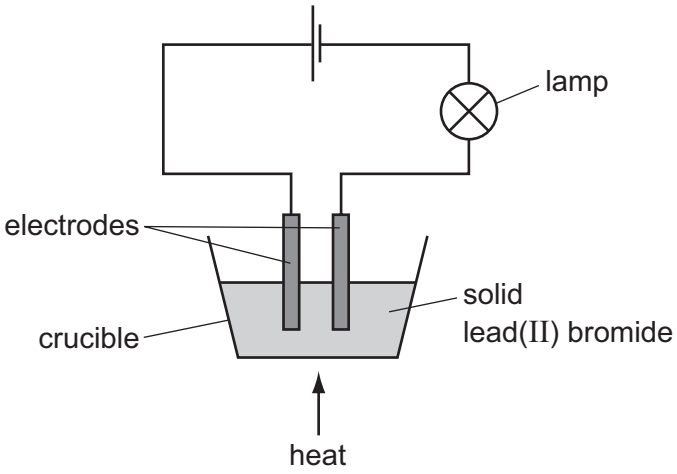

The apparatus shown is set up.

The crucible needs to be heated for the lamp to give out light.

Why is heat needed?

A An exothermic reaction takes place in the crucible.

B Electrodes only conduct electricity when hot.

C Heat causes the lead(II) bromide to react with air.

D The lead(II) bromide must be molten.

www.dynamicpapers.com

19

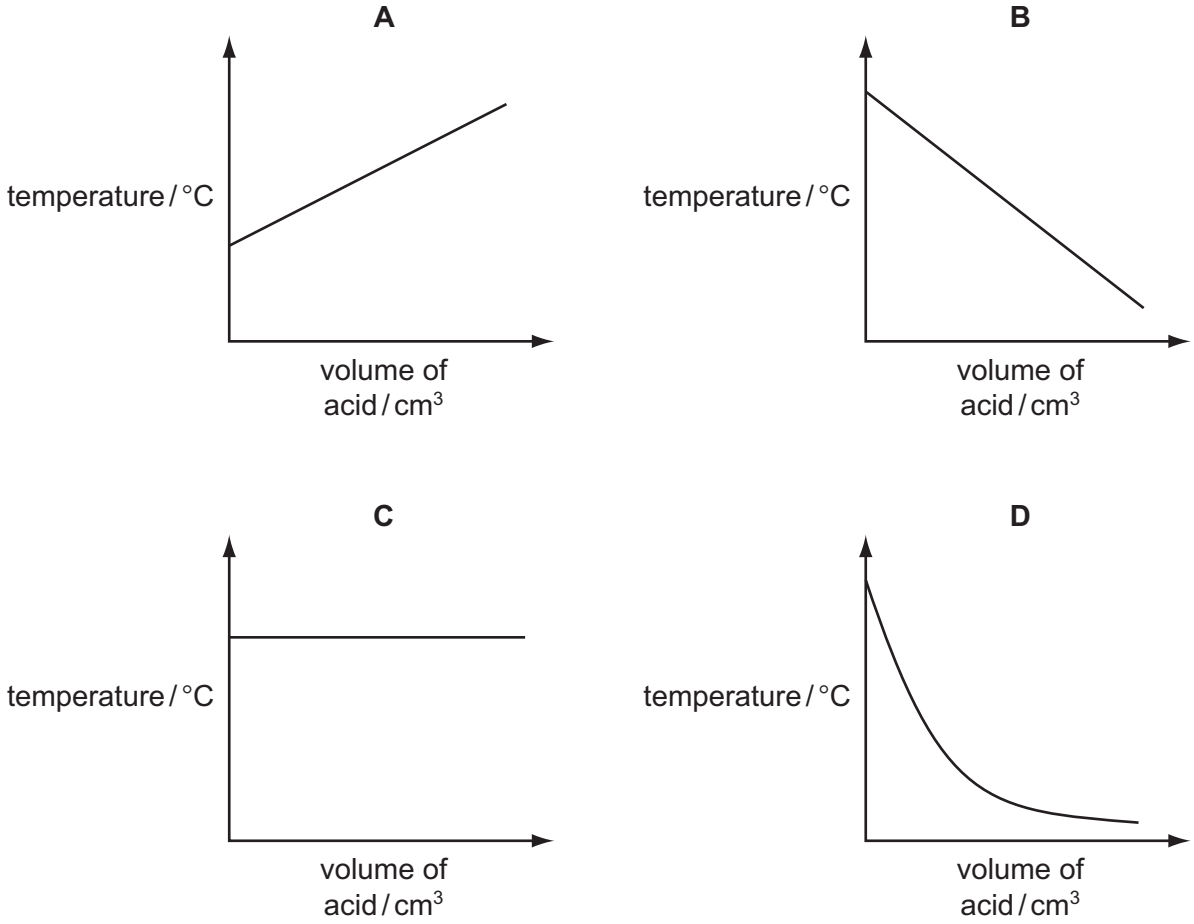

Hydrochloric acid is slowly added to sodium hydroxide in an insulated beaker.

The reaction is exothermic.

Which graph shows how the temperature changes during the reaction?

20

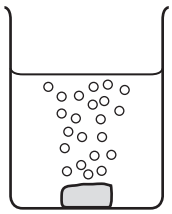

When a solid lump of calcium carbonate is added to excess hydrochloric acid, it reacts and bubbles can be seen.

Which change does **not** increase the rate of reaction?

A Increase the concentration of the acid.

B Increase the surface area of the solid.

C Increase the temperature.

D Increase the volume of the acid.

www.dynamicpapers.com

21 Copper sulfate crystals are prepared by reacting copper oxide with sulfuric acid.

Which process is **not** used in the preparation of copper sulfate crystals?

A chromatography

B crystallisation

C evaporation

D filtration

22 A substance reacts with dilute acid, producing a gas.

The gas ignites with a pop when tested with a lighted splint.

What is the substance?

A copper

B copper(II) oxide

C magnesium

D magnesium carbonate

23

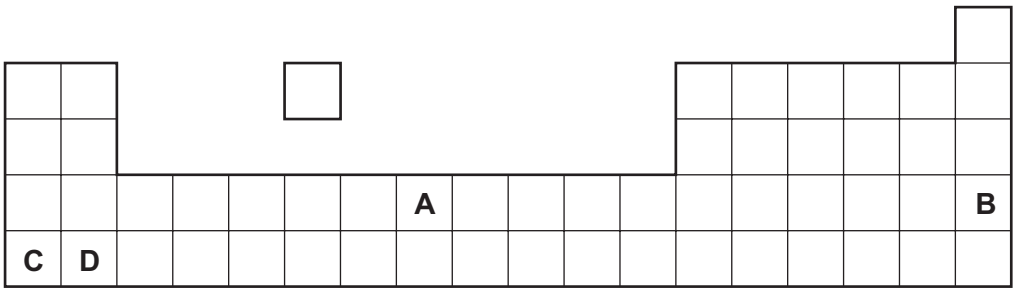

The positions of four elements are shown in the outline of the Periodic Table.

Which element has a high melting point and forms coloured compounds?

24 Element X has a high density and is used as a catalyst.

What is X?

A carbon

B sodium

C sulfur

D vanadium

www.dynamicpapers.com

25 A metal is added to water. It floats and reacts vigorously.

What is the pH of the resulting solution?

A 1 **B** 5 **C** 7 **D** 14

26 What is a chemical test for water?

A Blue cobalt chloride paper turns pink.

B Measure its boiling point which is 100 °C.

C Measure its melting point which is 0 °C.

D Pink cobalt chloride paper turns blue.

27 Gas oil is a fraction formed when petroleum is fractionally distilled.

What is a use of gas oil?

A bottled gas

B cooking

C diesel engine fuel

D heating

28 A tunnel is 50 km long. A train takes 20 min to travel between the two ends of the tunnel.

What is the average speed of the train in the tunnel?

A 2.5 km / hour

B 16.6 km / hour

C 150 km / hour

D 1000 km / hour

29 Which of the following has the same unit as weight?

A density

B energy

C force

D mass

www.dynamicpapers.com

30 Which items of apparatus are used to determine the density of a liquid?

A balance and measuring cylinder

B balance and thermometer

C metre rule and measuring cylinder

D metre rule and thermometer

31 What is the unit for work and what is the unit for power?

	work	power
A	J	N
B	J	W
C	N	W
D	W	J

32

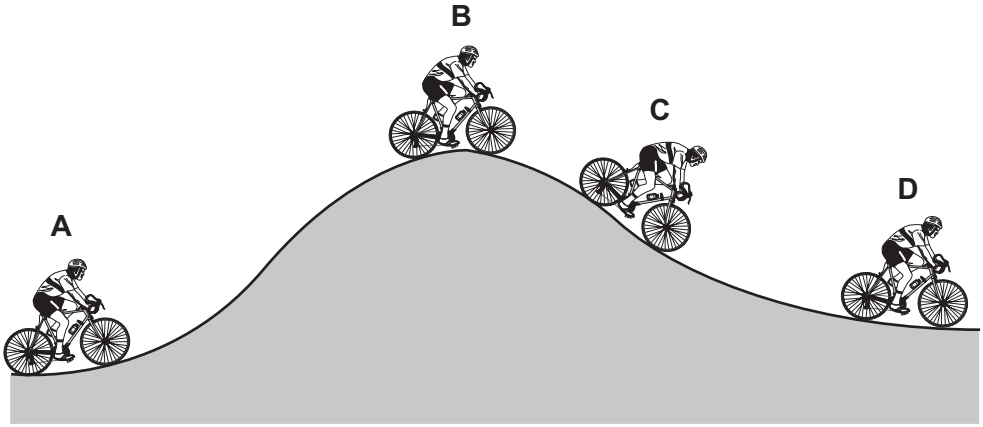

The diagram shows a cyclist riding along a hilly road.

At which position does the cyclist have the least gravitational (potential) energy?

33 Which statement describes the molecules in a gas?

A They are close together and move about quickly.

B They are close together and move about slowly.

C They are far apart and move about quickly.

D They are far apart and move about slowly.

www.dynamicpapers.com

34

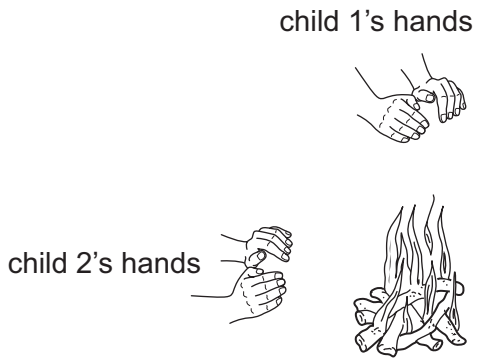

On a cold night, two children sit next to a camp fire to warm their hands. Their hands are the same distance from the fire. Child 1 holds his hands over the fire and child 2 holds her hands in front of the fire.

How does the heat from the fire reach each child's hands?

	child 1	child 2
A	convection only	radiation only
B	convection and radiation	radiation only
C	radiation only	convection and radiation
D	radiation only	convection only

35

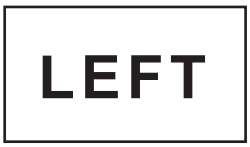

A girl writes the word **LEFT** on a piece of card.

She looks at the image of this card, made by reflection by a plane mirror.

What does she see?

A

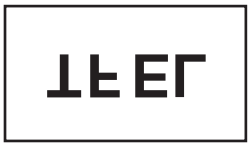

B

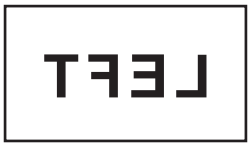

C

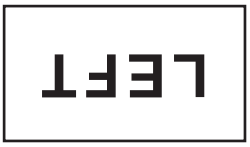

D

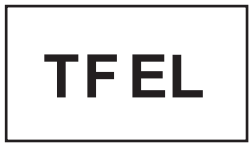

www.dynamicpapers.com

36

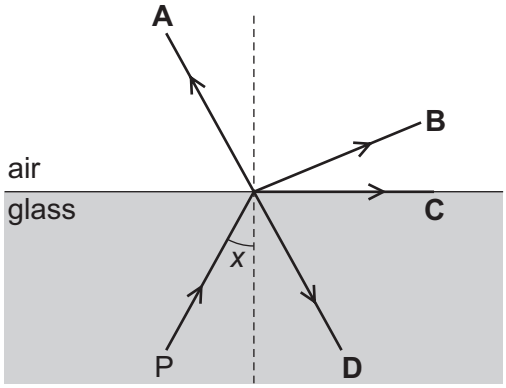

The diagram shows a ray of light travelling in glass from point P. Angle *x* is greater than the critical angle.

In which labelled direction does the ray continue?

37

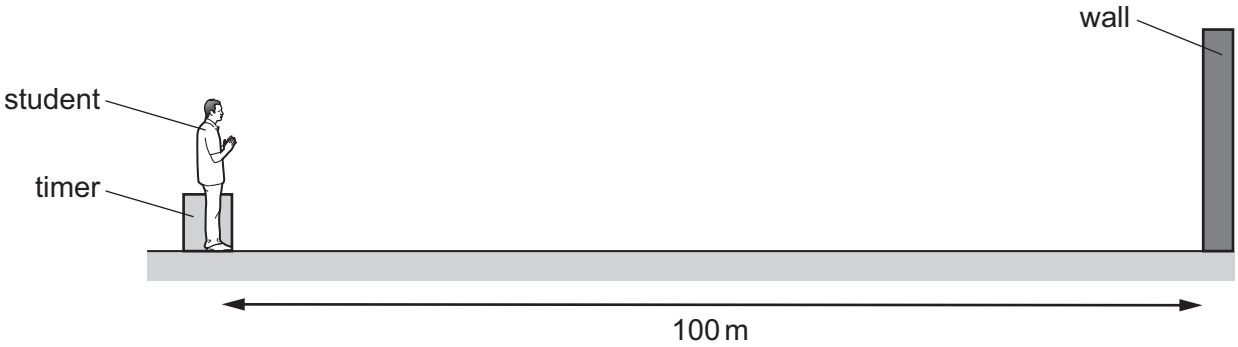

A student measures the speed of sound. He claps his hands and the sound reflects from a wall which is 100 m away from him.

An electronic timer detects the echo of the sound 0.60 s after it is made.

Which calculation should the student use to determine the speed of sound?

A $\frac{100}{0.60}$ m/s **B** $\frac{100}{1.2}$ m/s **C** $\frac{200}{0.30}$ m/s **D** $\frac{200}{0.60}$ m/s

38

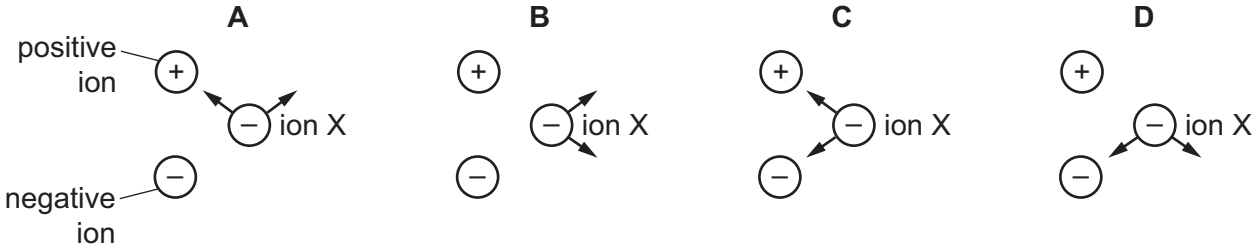

A negative ion X is close to a positive ion and another negative ion. Electrical forces act on ion X because of the charges in the other two ions.

Which diagram shows the directions of the two forces acting on ion X?

www.dynamicpapers.com

39

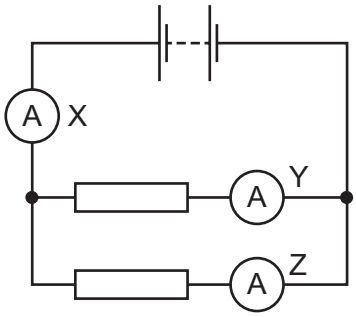

The diagram shows a circuit with three ammeters X, Y and Z.

Which set of readings on the ammeters is possible?

	X	Y	Z
A	2 A	3 A	5 A
B	3 A	2 A	5 A
C	3 A	3 A	3 A
D	5 A	2 A	3 A

40

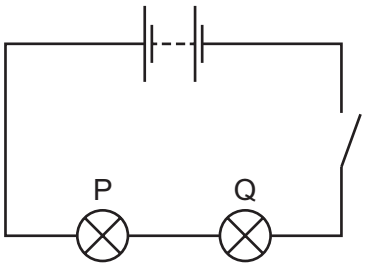

Two identical lamps P and Q are connected in a circuit as shown in the diagram.

The circuit is now switched on.

Which statement is correct?

A Each lamp can be switched off independently.

B If lamp Q breaks, lamp P stays alight.

C Lamp P is brighter than lamp Q.

D The current is the same in both lamps.

www.dynamicpapers.com

BLANK PAGE

www.dynamicpapers.com

BLANK PAGE

DATA SHEET
The Periodic Table of the Elements

Group I	Group II											Group III	Group IV	Group V	Group VI	Group VII	Group 0
							1 **H** Hydrogen 1										4 **He** Helium 2
7 **Li** Lithium 3	9 **Be** Beryllium 4											11 **B** Boron 5	12 **C** Carbon 6	14 **N** Nitrogen 7	16 **O** Oxygen 8	19 **F** Fluorine 9	20 **Ne** Neon 10
23 **Na** Sodium 11	24 **Mg** Magnesium 12											27 **Al** Aluminium 13	28 **Si** Silicon 14	31 **P** Phosphorus 15	32 **S** Sulfur 16	35.5 **Cl** Chlorine 17	40 **Ar** Argon 18
39 **K** Potassium 19	40 **Ca** Calcium 20	45 **Sc** Scandium 21	48 **Ti** Titanium 22	51 **V** Vanadium 23	52 **Cr** Chromium 24	55 **Mn** Manganese 25	56 **Fe** Iron 26	59 **Co** Cobalt 27	59 **Ni** Nickel 28	64 **Cu** Copper 29	65 **Zn** Zinc 30	70 **Ga** Gallium 31	73 **Ge** Germanium 32	75 **As** Arsenic 33	79 **Se** Selenium 34	80 **Br** Bromine 35	84 **Kr** Krypton 36
85 **Rb** Rubidium 37	88 **Sr** Strontium 38	89 **Y** Yttrium 39	91 **Zr** Zirconium 40	93 **Nb** Niobium 41	96 **Mo** Molybdenum 42	**Tc** Technetium 43	101 **Ru** Ruthenium 44	103 **Rh** Rhodium 45	106 **Pd** Palladium 46	108 **Ag** Silver 47	112 **Cd** Cadmium 48	115 **In** Indium 49	119 **Sn** Tin 50	122 **Sb** Antimony 51	128 **Te** Tellurium 52	127 **I** Iodine 53	131 **Xe** Xenon 54
133 **Cs** Caesium 55	137 **Ba** Barium 56	139 **La** Lanthanum 57 *	178 **Hf** Hafnium 72	181 **Ta** Tantalum 73	184 **W** Tungsten 74	186 **Re** Rhenium 75	190 **Os** Osmium 76	192 **Ir** Iridium 77	195 **Pt** Platinum 78	197 **Au** Gold 79	201 **Hg** Mercury 80	204 **Tl** Thallium 81	207 **Pb** Lead 82	209 **Bi** Bismuth 83	209 **Po** Polonium 84	210 **At** Astatine 85	222 **Rn** Radon 86
223 **Fr** Francium 87	226 **Ra** Radium 88	227 **Ac** Actinium 89 †															

140 **Ce** Cerium 58	141 **Pr** Praseodymium 59	144 **Nd** Neodymium 60	147 **Pm** Promethium 61	150 **Sm** Samarium 62	152 **Eu** Europium 63	157 **Gd** Gadolinium 64	159 **Tb** Terbium 65	162 **Dy** Dysprosium 66	165 **Ho** Holmium 67	167 **Er** Erbium 68	169 **Tm** Thulium 69	173 **Yb** Ytterbium 70	175 **Lu** Lutetium 71
232 **Th** Thorium 90	231 **Pa** Protactinium 91	238 **U** Uranium 92	237 **Np** Neptunium 93	244 **Pu** Plutonium 94	243 **Am** Americium 95	247 **Cm** Curium 96	247 **Bk** Berkelium 97	251 **Cf** Californium 98	252 **Es** Einsteinium 99	257 **Fm** Fermium 100	258 **Md** Mendelevium 101	259 **No** Nobelium 102	260 **Lr** Lawrencium 103

*58-71 Lanthanoid series
†90-103 Actinoid series

Key

a
X
b

a = relative atomic mass
X = atomic symbol
b = proton (atomic) number

The volume of one mole of any gas is 24 dm^3 at room temperature and pressure (r.t.p.).

To avoid the issue of disclosure of answer-related information to candidates, all copyright acknowledgements are reproduced online in the Cambridge International Examinations Copyright Acknowledgements Booklet. This is produced for each series of examinations and is freely available to download at www.cie.org.uk after the live examination series.

© UCLES 2015