www.dynamicpapers.com

Cambridge International Examinations
Cambridge International General Certificate of Secondary Education

GEOGRAPHY **0460/41**

Paper 4 Alternative to Coursework **October/November 2017**

INSERT

1 hour 30 minutes

READ THESE INSTRUCTIONS FIRST

The Insert contains Figs. 1 and 3, Tables 1 and 3 for Question 1, and Tables 4, 5, 6 and Fig. 10 for Question 2.

The Insert is **not** required by the Examiner.

The syllabus is approved for use in England, Wales and Northern Ireland as a Cambridge International Level 1/Level 2 Certificate.

This document consists of **8** printed pages.

DC (CE/CGW) 132841/4
© UCLES 2017

CAMBRIDGE International Examinations

[Turn over

www.dynamicpapers.com

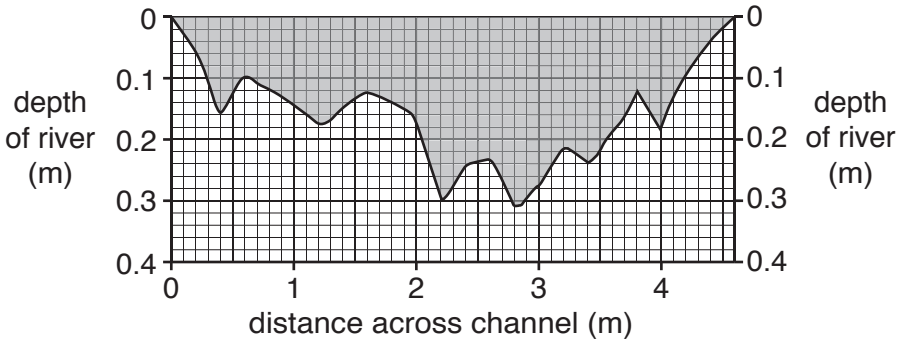

Fig. 1 for Question 1

Cross section at site 2

Table 1 for Question 1

Results of measurements of river depth at site 5

Distance across channel (m)	Depth of river (m)
0.0	0.00
0.2	0.03
0.4	0.12
0.6	0.16
0.8	0.13
1.0	0.18
1.2	0.23
1.4	0.31
1.6	0.26
1.8	0.29
2.0	0.32
2.2	0.35
2.4	0.33
2.6	0.34
2.8	0.39
3.0	0.42
3.2	0.40
3.4	0.44
3.6	0.47
3.8	0.43

© UCLES 2017

www.dynamicpapers.com

Table 1 for Question 1 (continued)

Distance across channel (m)	Depth of river (m)
4.0	0.45
4.2	0.51
4.4	0.58
4.6	0.54
4.8	0.58
5.0	0.56
5.2	0.52
5.4	0.56
5.6	**0.40**
5.8	**0.48**
6.0	**0.43**
6.2	0.39
6.4	0.34
6.6	0.33
6.8	0.35
7.0	0.30
7.2	0.32
7.4	0.27
7.6	0.22
7.8	0.18
8.0	0.14
8.2	0.09
8.4	0.00

© UCLES 2017

www.dynamicpapers.com

Fig. 3 for Question 1

Visual pollution survey sheet

Site 3

Evidence	0 points	1 point	2 points	3 points	4 points
Suspended solids	Very clear	Clear	Fairly clear	Slightly cloudy / murky	Cloudy / Murky
Colour	Very clear	Clear	Slightly brown	Dark brown	Black
Stones	Clean and bare	Clean	Lightly covered in brown deposits	Coated with brown deposits	Covered in brown and grey deposits
Water weed	None	A little in shallow water	Lots in shallow water	Lots throughout the river	River is full of weed
Grey sewage fungus	None	Very little	Little	Present in patches	Plenty
Scum / froth / oil	None	A few bubbles	Noticeable islands of foam	Large quantities	Covers whole river
Dumped rubbish	None	A few small items	A few large items	Large and small items	Many different large items

Total score	Description
0–3	very clean
4–9	clean
10–15	fairly clean
16–21	slightly polluted
more than 21	badly polluted

© UCLES 2017

www.dynamicpapers.com

Table 3 for Question 1

Results of fieldwork

Site	Distance downstream (km)	Total pollution score	Main land use
1	3	3	Fields for animal farming
2	**7**	**6**	Fields with crops growing in them
3	11	11	Shopping area and car park
4	15	17	Factory processing raw materials
5	23	9	Estate of modern houses
6	37	7	Countryside park attracting visitors

www.dynamicpapers.com

Table 4 for Question 2

Shops and services in the CBD

Shops and services	Percentage
shop selling high-order goods	39
high-order service	27
shop selling low-order goods	**20**
low-order service	**14**

Table 5 for Question 2

Answers to Question 2:
Which settlement have you come from today?

Settlement	Number of people
Riograndina	17
Nova Friburgo	14
Bom Jardim	12
Sumidouro	**10**
Amparo	8
Boca do Mato	8
Campo do Coelho	6
Cordeiro	6
São Lourenço	6
Cachoeiras de Macacu	5
Santo André	3
São Jorge	**3**
Rio Bonito	2
Total	100

© UCLES 2017

www.dynamicpapers.com

Table 6 for Question 2

Answers to Question 3:
How did you travel to the CBD today?

Method of travel	Number of people
bus	47
car	**30**
walk	14
bicycle/motorbike	**9**

www.dynamicpapers.com

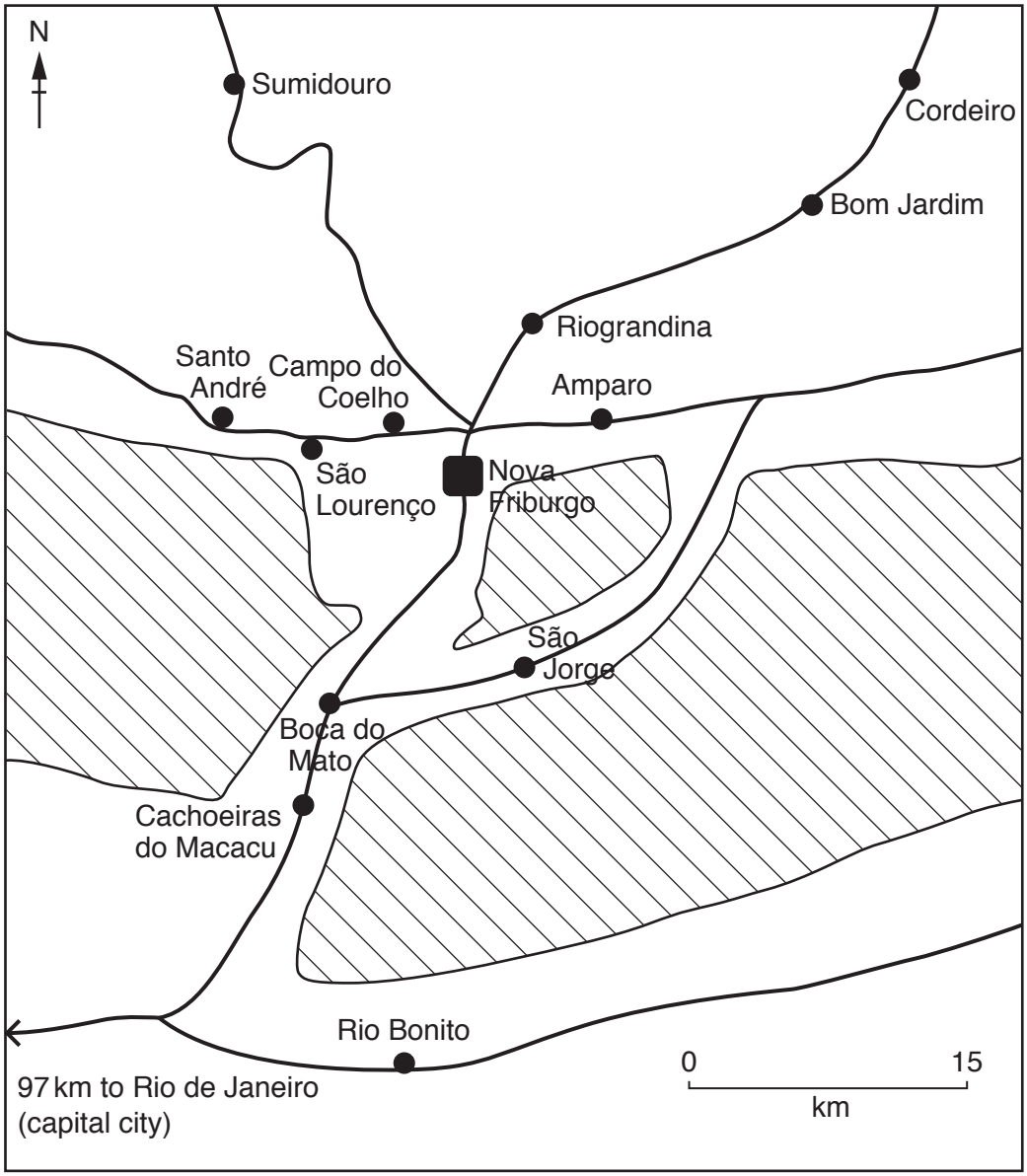

Fig. 10 for Question 2

Area around Nova Friburgo

Key

main roads

settlement

upland area

Permission to reproduce items where third-party owned material protected by copyright is included has been sought and cleared where possible. Every reasonable effort has been made by the publisher (UCLES) to trace copyright holders, but if any items requiring clearance have unwittingly been included, the publisher will be pleased to make amends at the earliest possible opportunity.

To avoid the issue of disclosure of answer-related information to candidates, all copyright acknowledgements are reproduced online in the Cambridge International Examinations Copyright Acknowledgements Booklet. This is produced for each series of examinations and is freely available to download at www.cie.org.uk after the live examination series.

Cambridge International Examinations is part of the Cambridge Assessment Group. Cambridge Assessment is the brand name of University of Cambridge Local Examinations Syndicate (UCLES), which is itself a department of the University of Cambridge.

© UCLES 2017