www.dynamicpapers.com

Cambridge Assessment International Education
Cambridge International General Certificate of Secondary Education (9–1)

BIOLOGY **0970/22**

Paper 2 Multiple Choice (Extended) **May/June 2019**

45 minutes

Additional Materials: Multiple Choice Answer Sheet
Soft clean eraser
Soft pencil (type B or HB is recommended)

READ THESE INSTRUCTIONS FIRST

Write in soft pencil.
Do not use staples, paper clips, glue or correction fluid.
Write your name, centre number and candidate number on the Answer Sheet in the spaces provided unless this has been done for you.
DO **NOT** WRITE IN ANY BARCODES.

There are **forty** questions on this paper. Answer **all** questions. For each question there are four possible answers **A**, **B**, **C** and **D**.
Choose the **one** you consider correct and record your choice in **soft pencil** on the separate Answer Sheet.

Read the instructions on the Answer Sheet very carefully.

Each correct answer will score one mark. A mark will not be deducted for a wrong answer.
Any rough working should be done in this booklet.
Electronic calculators may be used.

This document consists of **16** printed pages.

© UCLES 2019

www.dynamicpapers.com

1 Carbon dioxide diffuses into a leaf.

Which characteristic of living things requires this?

A excretion

B movement

C nutrition

D respiration

2 The diagram shows how *Homo sapiens* (modern people) could have evolved from earlier ancestors.

Homo sapiens (modern people)

↑

Homo heidelbergensis

↑

Homo erectus

↑

Homo habilis

Which statement about modern people and their ancestors is correct?

A They are in the same species and the same genus.

B They are in the same species but not the same genus.

C They are in the same genus but not the same species.

D They are neither the same species nor the same genus.

3 Heart muscle cells have a high rate of metabolism.

Which structure do they require to be present in high numbers?

A chloroplasts

B mitochondria

C cell walls

D vacuoles

© UCLES 2019

www.dynamicpapers.com

4 Which features are possessed by **all** plant cells?

	a cell wall	chloroplasts
A	✓	✓
B	✓	✗
C	✗	✓
D	✗	✗

key
✓ = present
✗ = absent

5

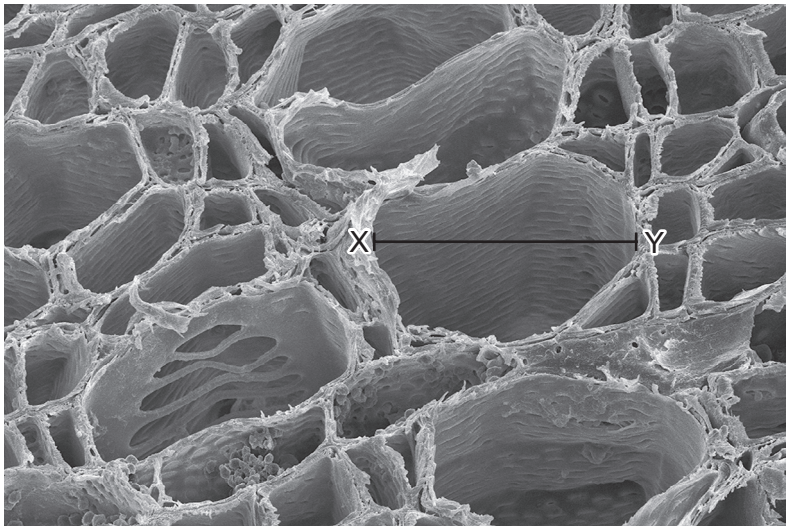

The diagram shows a xylem vessel in a plant stem. The magnification is ×400.

×400

What is the actual width of the xylem vessel along the line XY?

A 8.75 μm **B** 14 μm **C** 87.5 μm **D** 140 μm

www.dynamicpapers.com

6

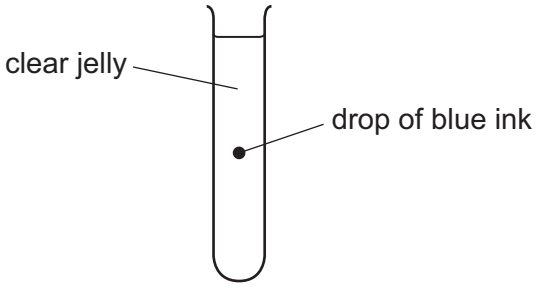

The diagram shows a test-tube containing clear jelly. A drop of blue ink is injected into the middle of the jelly.

The blue colour of the ink spreads throughout the jelly.

By which process does the blue ink spread through the jelly?

A active transport

B catalysis

C diffusion

D osmosis

7 Which process describes osmosis?

A diffusion of water through a cell wall

B diffusion of water through a partially permeable membrane

C diffusion of water through the cell sap

D diffusion of water through the cytoplasm

8 Which row shows the chemical elements contained in fats?

	carbon	hydrogen	nitrogen	oxygen
A	✓	✓	✗	✓
B	✓	✓	✓	✓
C	✗	✓	✓	✗
D	✓	✗	✓	✓

key
✓ = present
✗ = absent

9 Small molecules are used as the basic units in the synthesis of large food molecules.

Which statement is correct?

A Amino acids are basic units of carbohydrates.

B Fatty acids are basic units of glycogen.

C Glycerol is a basic unit of oils.

D Simple sugar is a basic unit of protein.

www.dynamicpapers.com

10

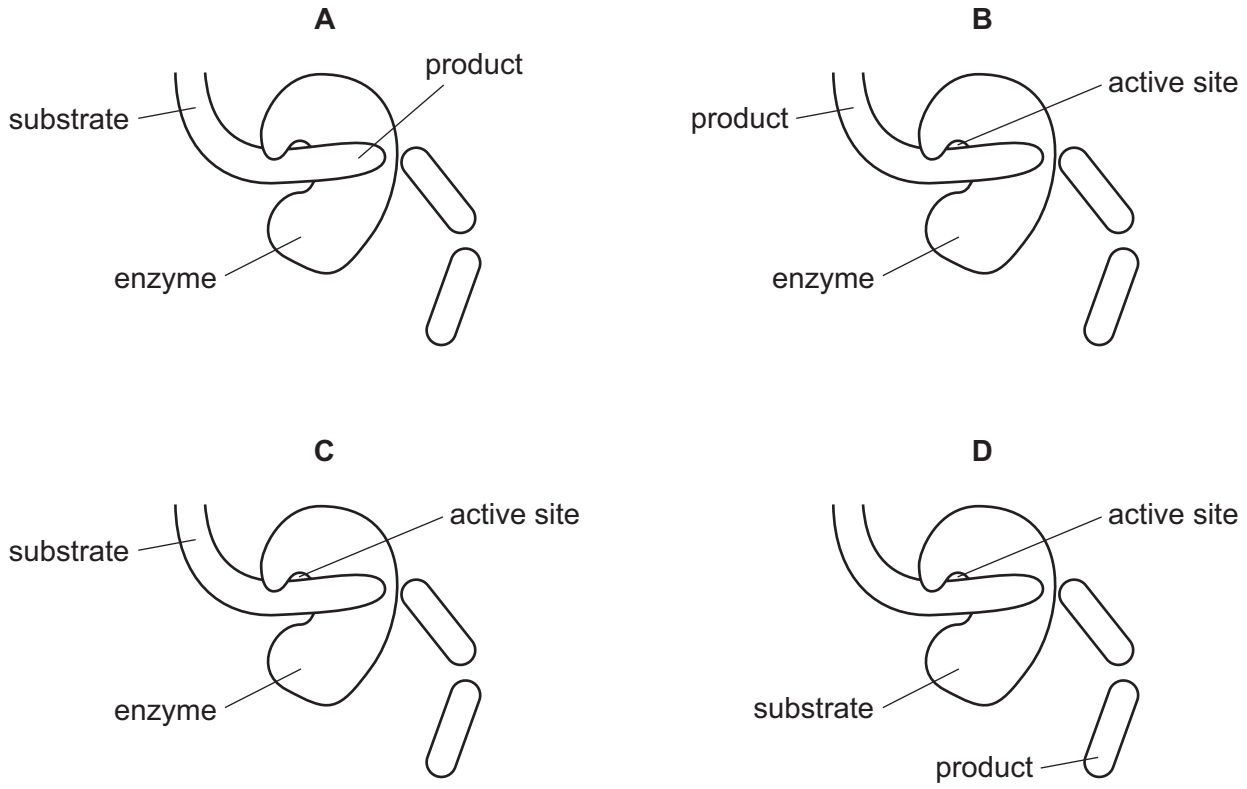

The diagrams show a protease enzyme catalysing the breaking of part of a protein molecule into smaller pieces.

Which diagram has three correct labels?

11

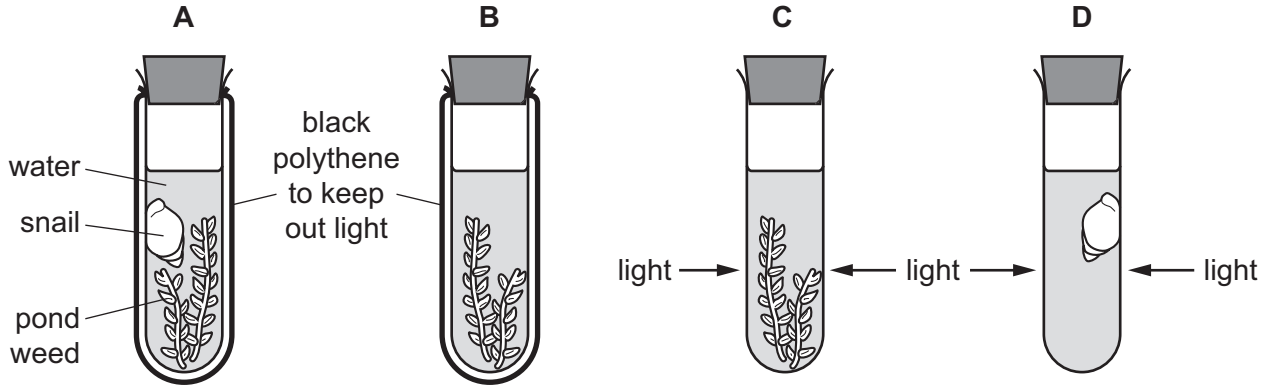

The diagram shows an experiment to investigate the balance between respiration and photosynthesis.

In which tube are photosynthesis and respiration taking place at the same time?

www.dynamicpapers.com

12 Some gardeners use Epsom salts (magnesium sulfate) as a fertiliser for their plants. Epsom salts release magnesium ions into the soil.

How would this benefit the plants?

A prevents pests from eating the leaves

B prevents the leaves from going yellow

C prevents water loss from the leaves

D prevents the growth of weeds

13 The food label is from a packet of cereal.

The label can help someone who is concerned about their diet.

Nutrition	
Typical values	100 g contains
Energy	985 kJ 235 kcal
Fat	1.5 g
of which saturates	0.3 g
Carbohydrate	45.5 g
of which sugars	3.8 g
Fibre	2.8 g
Protein	7.7 g
Salt	0.5 g

A person eats 45 g of cereal.

One of the food types listed in the label can help prevent constipation.

How many grams of this food type does the person eat?

A 1.3 g **B** 2.8 g **C** 3.5 g **D** 7.7 g

© UCLES 2019

www.dynamicpapers.com

14 The cholera bacterium produces toxins that cause chloride ions to be secreted into the small intestine.

How does this affect the water potential of blood in the intestinal capillaries and the intestinal contents?

	water potential	
	blood in capillaries	contents of small intestine
A	lowered	lowered
B	lowered	raised
C	raised	lowered
D	raised	raised

15 A person eats some cheese which contains a lot of fats and protein.

Which row shows the combination of substances that will digest the cheese most effectively?

	substances present			
	amylase	bile	lipase	protease
A	✓	✗	✓	✗
B	✗	✓	✗	✓
C	✓	✗	✓	✓
D	✗	✓	✓	✓

key

✓ = present

✗ = absent

www.dynamicpapers.com

16

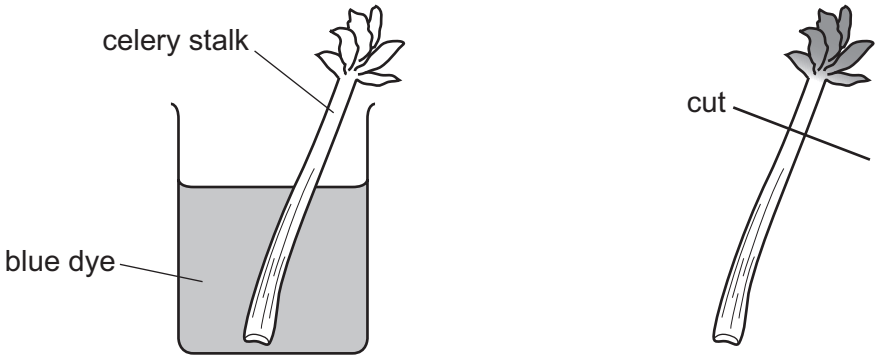

A celery stalk was placed into a beaker of blue dye. When the dye reached the leaves, the stalk was taken out and a section was cut, as shown in the diagram.

Which diagram shows the appearance of the cut end of the stalk?

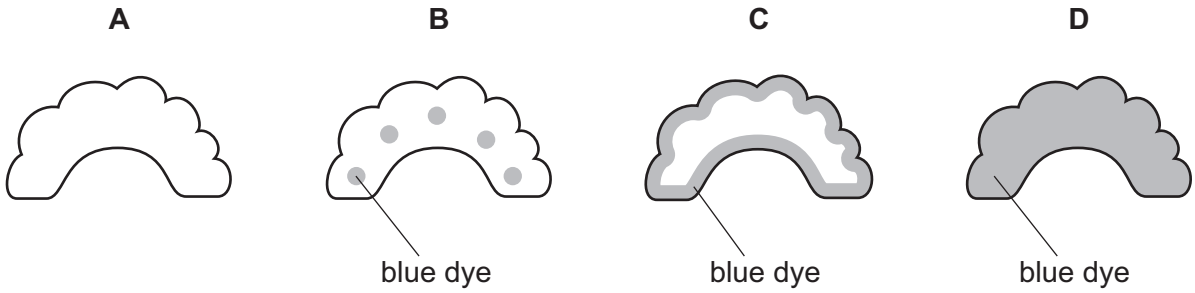

17 The table shows the rate of water flow through a tree over a 12 hour period.

time of day	rate of flow / cm per hour
7:00	100
9:00	120
11:00	140
13:00	250
15:00	300
17:00	260
19:00	180

What conclusion can be drawn from the table?

A Between 7:00 and 17:00 hours the rate of flow continuously increases.

B The greatest increase in rate of flow in a two-hour period is between 11:00 and 13:00 hours.

C Water does not flow up through a tree at night.

D Water flow is affected by humidity.

www.dynamicpapers.com

18

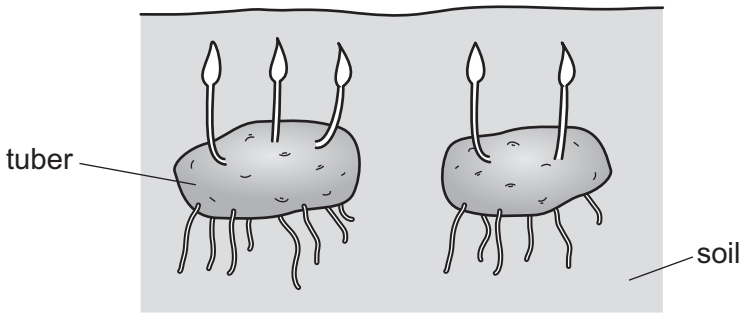

The diagram shows some potato tubers. New shoots are beginning to grow.

Sucrose is being translocated from source to sink.

Which statement is correct?

A The tuber is a sink.

B The soil is a sink.

C The shoots are sources.

D The shoots are sinks.

19

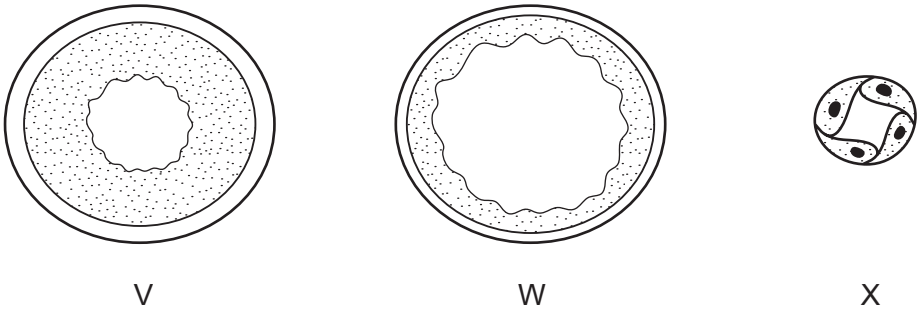

The diagram shows cross-sections through three types of blood vessel, **not** drawn to the same scale.

Which section is from a vein and which is from a capillary?

	vein	capillary
A	V	W
B	W	V
C	W	X
D	X	W

www.dynamicpapers.com

20 Which disease is transmissible?

A cholera

B coronary heart disease

C lung cancer

D scurvy

21

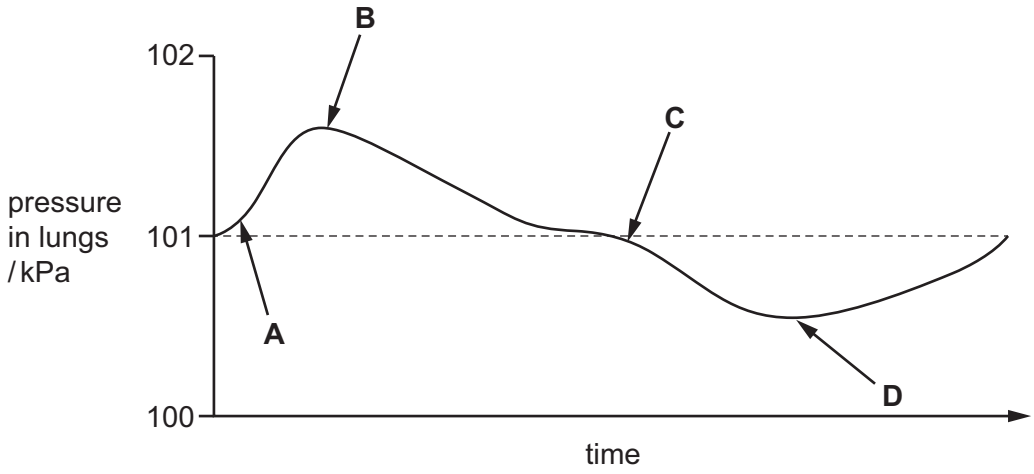

The diagram illustrates changes in air pressure taking place inside the lungs during a complete cycle of breathing. Atmospheric pressure is 101 kPa.

At which point on the diagram are the ribs beginning to be lowered?

22 Which pathway is followed by air passing into the body?

A larynx → trachea → bronchi → bronchioles → alveoli

B larynx → trachea → bronchioles → bronchi → alveoli

C trachea → larynx → bronchi → alveoli → bronchioles

D trachea → larynx → bronchi → bronchioles → alveoli

23 Oxygen is required for aerobic respiration.

How many molecules of oxygen are required for the aerobic respiration of three molecules of glucose?

A 3 **B** 6 **C** 12 **D** 18

www.dynamicpapers.com

24 Which statement about involuntary responses is correct?

A They always result in the same response to the same stimulus.

B They are learned responses.

C They are slower than voluntary responses.

D They never use voluntary muscles.

25

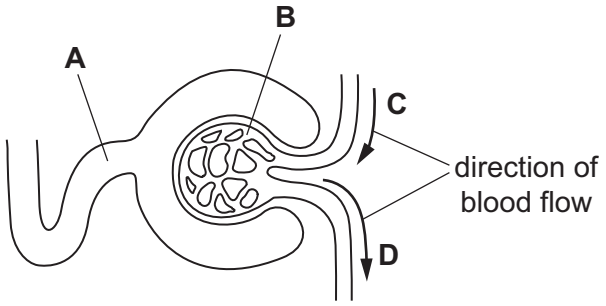

The diagram shows the first part of a kidney tubule and its blood supply.

During filtration, protein molecules do not pass through the wall of the glomerulus.

Which part contains the highest concentration of protein?

26

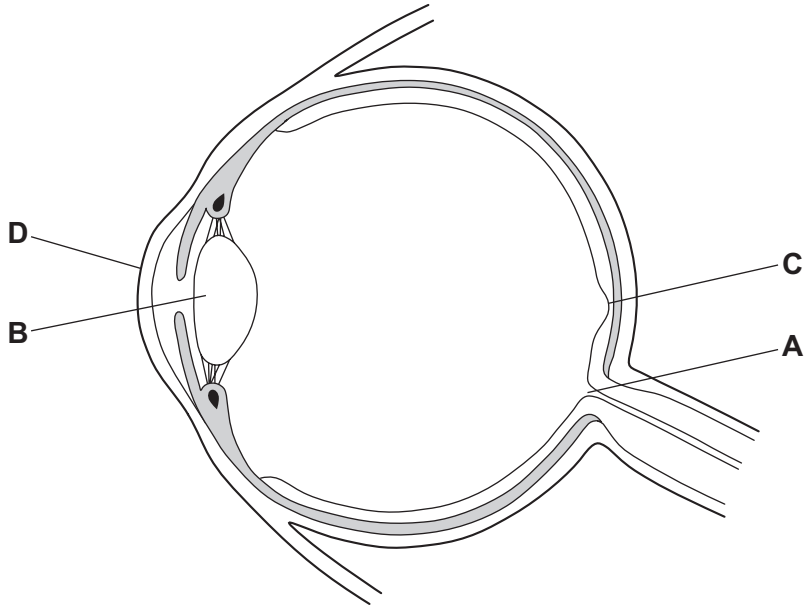

The diagram shows a cross-section of the human eye.

Which label points to the spot in the eye where vision is the sharpest?

www.dynamicpapers.com

27

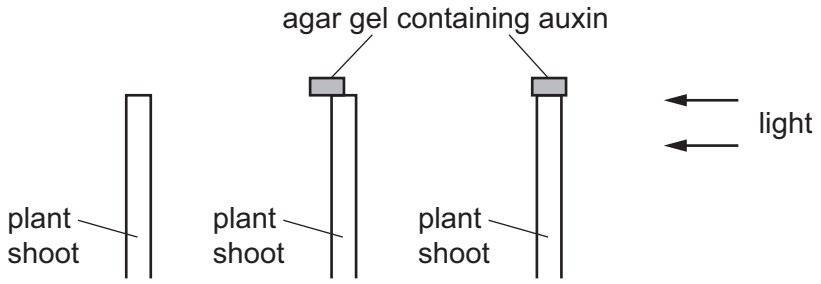

Three plant shoots have their tips removed. Two of the shoots have a piece of agar gel placed on them, as shown in the diagram. The agar gel contains auxin. The shoots are exposed to light coming from one direction.

What is the appearance of the shoots after two days?

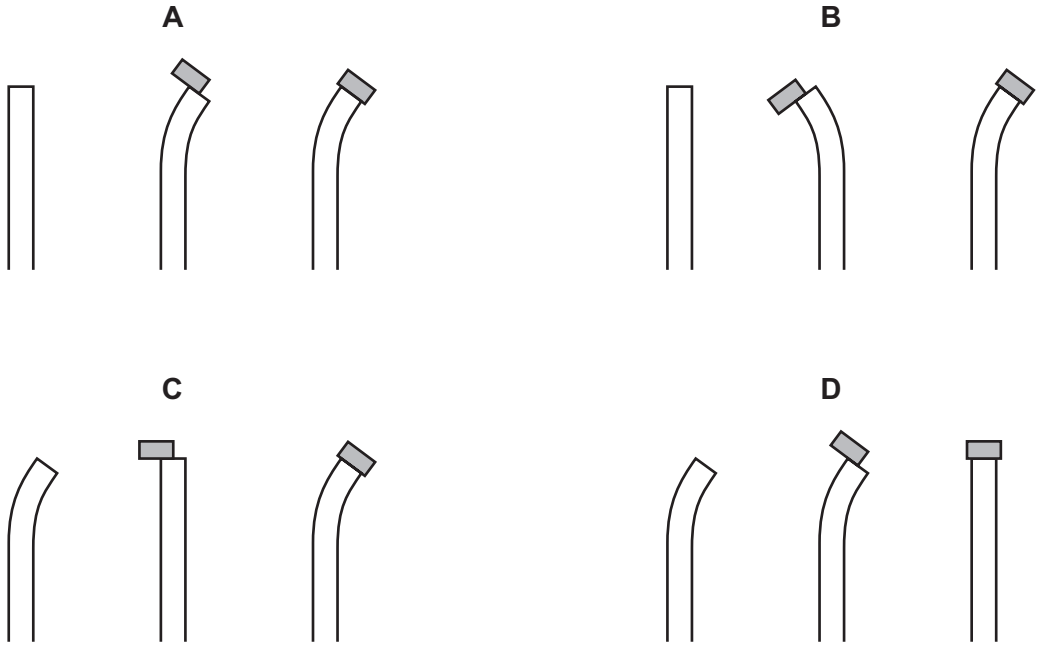

28

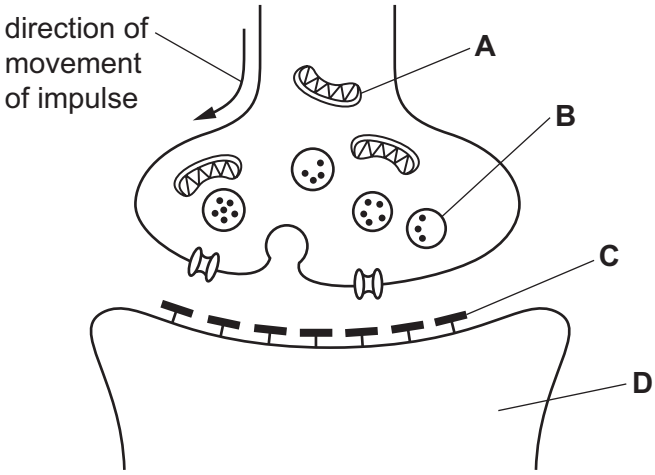

The diagram shows a synapse.

Heroin affects the neurone.

Which labelled part does the heroin directly affect?

www.dynamicpapers.com

29 What is an advantage of self-pollination?

A Evolution is not possible.

B Genetic variation cannot occur.

C Isolated individuals can reproduce.

D It does not require gametes.

30 Which feature allows the sperm to dissolve the jelly coating of the egg cell?

A acrosome

B flagellum

C mitochondria

D nucleus

31

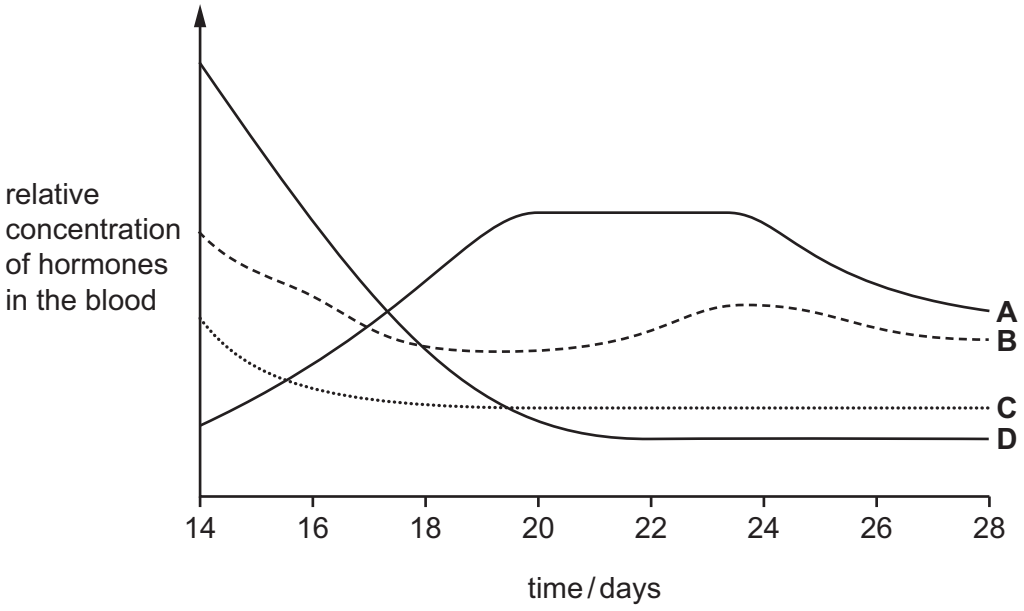

The graph shows the relative concentration of hormones in the blood during days 14–28 of the menstrual cycle.

Which letter represents the hormone progesterone in a woman who is not pregnant?

www.dynamicpapers.com

32

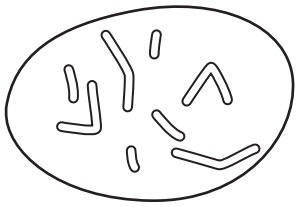

The diagram shows the chromosomes in the nucleus of a cell that divides by mitosis.

Which diagram shows the chromosomes in the nucleus of one of the daughter cells produced?

A

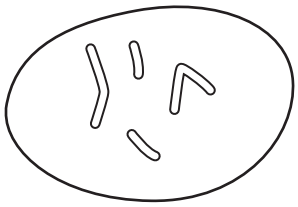

B

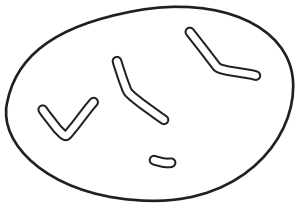

C

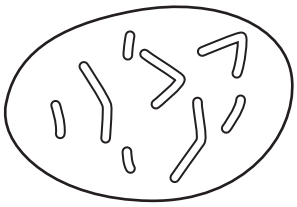

D

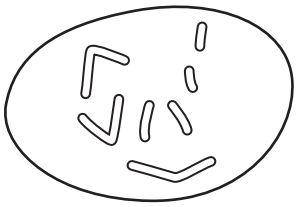

33 The diploid number for mice is 40 chromosomes.

How many chromosomes will be in a mouse cell formed by meiosis?

A 10 **B** 20 **C** 40 **D** 80

34 Which statement is correct?

A People who are heterozygous for the sickle-cell allele have a resistance to malaria.

B Sickle-cell anaemia is caused by a change in the amino acid sequence of the haemoglobin gene.

C Sickle-cell anaemia is caused by both genetic and environmental factors interacting.

D The sickle-cell allele is rare in human populations in areas where there is malaria.

35 When antibiotics are overused they become less effective.

Which statement is correct?

A Artificial selection results in resistant strains of bacteria.

B Patients become resistant to the antibiotic.

C The antibiotic causes the bacteria to mutate.

D The antibiotic does not kill resistant bacteria.

© UCLES 2019

www.dynamicpapers.com

36

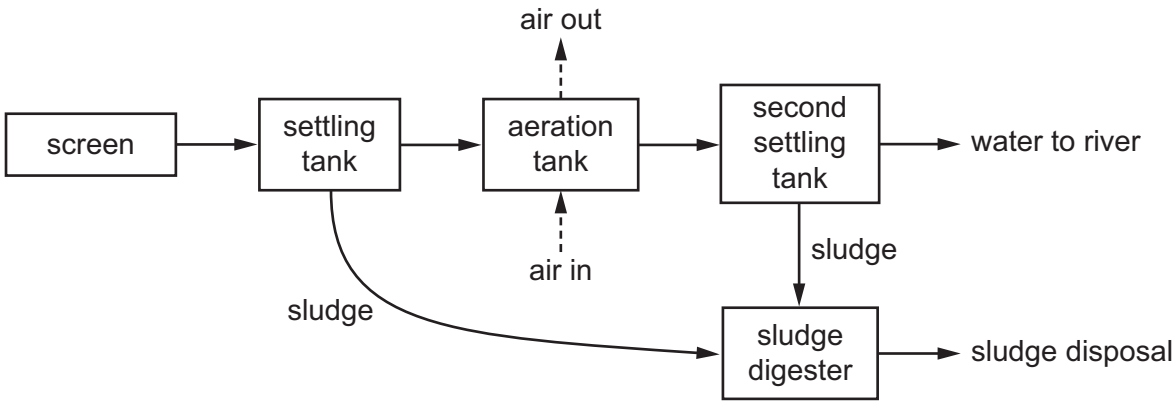

The diagram shows how sewage is treated.

Why is air bubbled through the aeration tank?

A to encourage microorganisms to reproduce quickly

B to float the sludge

C to settle the sludge

D to stop microorganisms from reproducing too quickly

37 Which trophic level has the greatest amount of energy?

A		**B**		**C**		**D**
1 mahogany tree with several thousand leaves	→	1500 aphids	→	10 small birds	→	2 eagles

38 All organisms share the same genetic code.

This means that bacteria can be used to

A improve the health of the digestive system.

B manufacture biofuels in large quantities.

C produce foods such as yoghurt and cheese.

D make proteins using human DNA.

39 Evidence shows that some aquatic organisms have been feminised.

What is the most likely cause of this?

A increased nitrates running off farmland into the rivers

B female hormones excreted by women taking contraceptive pills

C infectious diseases in the fish

D decreasing levels of oxygen in the rivers

www.dynamicpapers.com

40 What is **not** a reason for using chemical fertilisers in food production?

A improving growth rate

B improving mineral content of the soil

C increasing yields

D reducing competition with weeds

Permission to reproduce items where third-party owned material protected by copyright is included has been sought and cleared where possible. Every reasonable effort has been made by the publisher (UCLES) to trace copyright holders, but if any items requiring clearance have unwittingly been included, the publisher will be pleased to make amends at the earliest possible opportunity.

To avoid the issue of disclosure of answer-related information to candidates, all copyright acknowledgements are reproduced online in the Cambridge Assessment International Education Copyright Acknowledgements Booklet. This is produced for each series of examinations and is freely available to download at www.cambridgeinternational.org after the live examination series.

Cambridge Assessment International Education is part of the Cambridge Assessment Group. Cambridge Assessment is the brand name of the University of Cambridge Local Examinations Syndicate (UCLES), which itself is a department of the University of Cambridge.

© UCLES 2019