www.dynamicpapers.com

UNIVERSITY OF CAMBRIDGE INTERNATIONAL EXAMINATIONS
General Certificate of Education Ordinary Level

CHEMISTRY **5070/11**

Paper 1 Multiple Choice **October/November 2012**

1 hour

Additional Materials: Multiple Choice Answer Sheet
Soft clean eraser
Soft pencil (type B or HB recommended)

READ THESE INSTRUCTIONS FIRST

Write in soft pencil.
Do not use staples, paper clips, highlighters, glue or correction fluid.
Write your name, Centre number and candidate number on the Answer Sheet in the spaces provided unless this has been done for you.

There are **forty** questions on this paper. Answer **all** questions. For each question there are four possible answers **A**, **B**, **C** and **D**.
Choose the **one** you consider correct and record your choice in **soft pencil** on the separate Answer Sheet.

Read the instructions on the Answer Sheet very carefully.

Each correct answer will score one mark. A mark will not be deducted for a wrong answer.
Any rough working should be done in this booklet.
A copy of the Periodic Table is printed on page 16.

This document consists of **13** printed pages and **3** blank pages.

IB12 11_5070_11/3RP
© UCLES 2012

UNIVERSITY of CAMBRIDGE International Examinations

www.dynamicpapers.com

1 It is suspected that a lollipop contains traces of a poisonous green dye (boiling point 73 °C) as well as two harmless orange and red dyes (boiling points 69 °C and 73 °C respectively).

What is the best method by which the green dye may be detected?

A filtration

B fractional distillation

C paper chromatography

D recrystallisation

2 Element X does not conduct electricity and has a low melting point.

Which could be element X?

A carbon (graphite)

B iodine

C mercury

D sodium

3 Substance Q is a soluble salt.

An aqueous solution of Q is tested as shown.

test	observation
warm Q with aqueous sodium hydroxide	alkaline gas given off, no precipitate formed
to Q add dilute nitric acid and barium nitrate solution	white precipitate forms

What is Q?

A ammonium chloride

B ammonium sulfate

C zinc chloride

D zinc sulfate

4 Which statement explains why the gases propane, C_3H_8, and carbon dioxide, CO_2, diffuse at the same rate at room temperature and pressure?

A Both are denser than air.

B Both compounds contain carbon.

C Both molecules contain covalent bonds.

D They have the same relative molecular mass, M_r.

© UCLES 2012

www.dynamicpapers.com

5 Hydrogen chloride is very soluble in water, whereas chlorine is only slightly soluble in water.

Both gases can be dried using concentrated sulfuric acid.

Which diagram represents the correct method of obtaining pure dry chlorine from damp chlorine containing a small amount of hydrogen chloride?

A

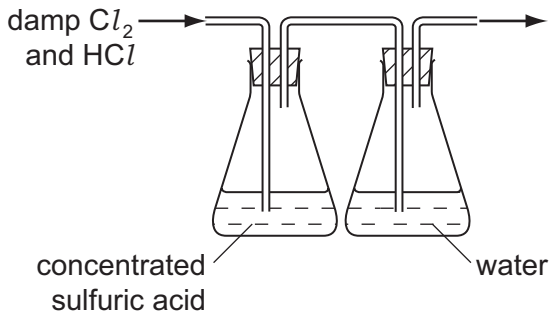

B

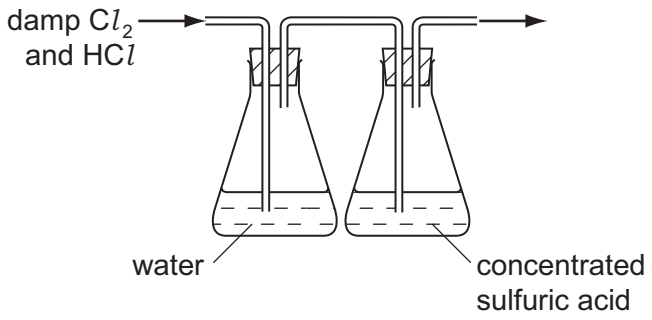

C

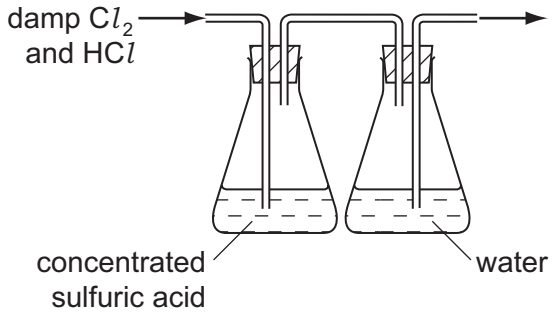

D

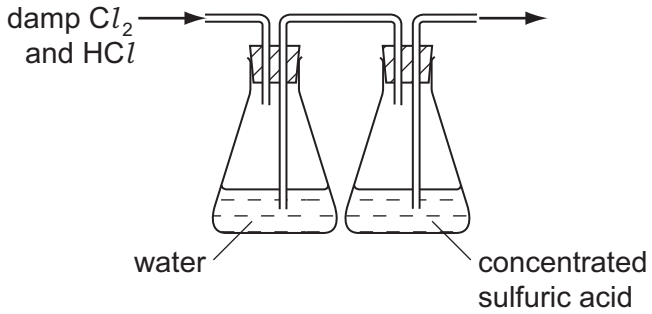

6 Which of the following is **not** a mixture?

A ethanol

B petrol

C steel

D tap water

www.dynamicpapers.com

7 The table gives the arrangements of electrons in the atoms of four different elements.

Which element does not form an ionic compound with chlorine?

	arrangement of electrons
A	2.1
B	2.4
C	2.8.1
D	2.8.2

8 A compound Y is the only substance formed when two volumes of dry ammonia gas react with one volume of dry carbon dioxide (both volumes measured at s.t.p.).

What is the most likely formula of Y?

A $(NH_4)_2CO_3$

B NH_2COONH_4

C $(NH_2)_2CO$

D NH_4COONH_4

9 For which compound is the type of bonding correct?

	compound	bonding
A	ammonia	ionic
B	carbon dioxide	covalent
C	sodium chloride	covalent
D	water	ionic

10 Why do graphite and diamond have different physical properties?

A Diamond has a giant molecular structure but graphite has not.

B Diamond occurs naturally but graphite is made artificially.

C Graphite is ionic whereas diamond is covalent.

D They contain carbon atoms covalently bonded to different numbers of other carbon atoms.

© UCLES 2012

www.dynamicpapers.com

11 Which statement about the particles O^{2-}, F^-, Ne, Na^+ and Mg^{2+} is true?

They all

A contain more electrons than protons.

B contain more neutrons than protons.

C contain the same number of electrons.

D contain the same number of neutrons.

12 The M_r of oxygen, O_2, is 32 and the M_r of sulfur is 256.

What is the formula of a molecule of sulfur?

A S_2 **B** S_4 **C** S_8 **D** S_{16}

13

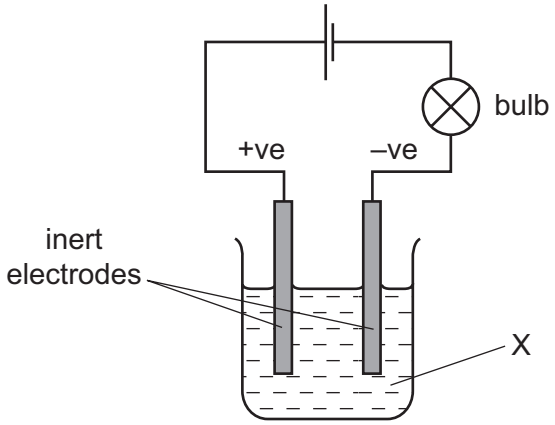

In the experiment shown in the diagram, the bulb lights and a gas is produced at each electrode.

What is X?

A aqueous copper(II) sulfate

B concentrated aqueous sodium chloride

C ethanol

D molten lead bromide

14 Which element in the table is an alkali metal?

	melting point °C	density g / cm^3
A	–39	13.60
B	–7	3.10
C	98	0.97
D	1083	8.92

www.dynamicpapers.com

15

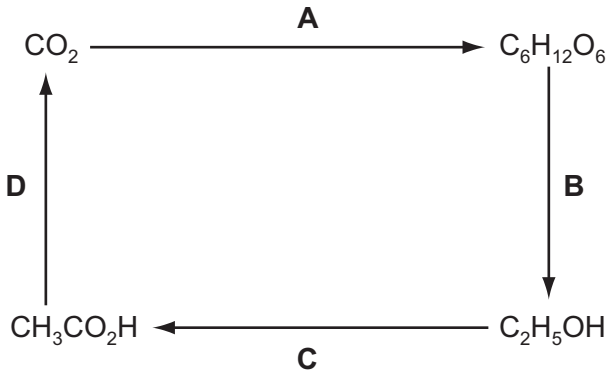

The diagram shows the steps by which carbon dioxide can be converted into organic products and finally returned to the atmosphere.

Which step is endothermic?

16 Which industrial reaction does **not** involve a catalyst?

A the cracking of hydrocarbons

B the extraction of iron from haematite in a blast furnace

C the production of ammonia from nitrogen and hydrogen

D the redox reaction involving the removal of combustion pollutants from car exhausts

17 Salts containing which of the following anions are always soluble in water?

A carbonates

B chlorides

C nitrates

D sulfates

18 What is a property of the hydroxide, OH^-, ion?

A It combines with hydrogen to form water.

B It is present in water.

C It readily breaks down into hydrogen ions and oxide ions.

D It travels to the cathode in electrolysis of an aqueous solution.

19 Which method of preparation of magnesium sulfate is an example of a redox reaction?

A $Mg + H_2SO_4 \rightarrow MgSO_4 + H_2$

B $MgO + H_2SO_4 \rightarrow MgSO_4 + H_2O$

C $Mg(OH)_2 + H_2SO_4 \rightarrow MgSO_4 + 2H_2O$

D $MgCO_3 + H_2SO_4 \rightarrow MgSO_4 + H_2O + CO_2$

© UCLES 2012

www.dynamicpapers.com

20

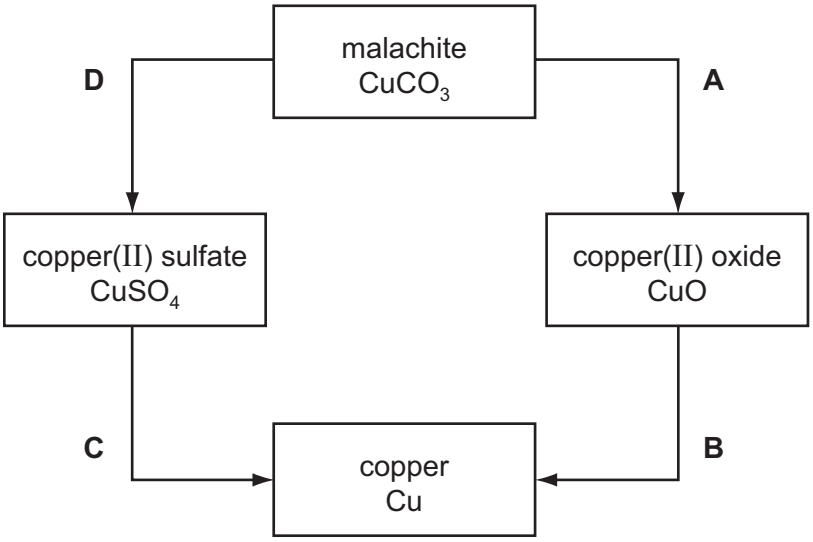

The diagram shows some reactions of copper compounds.

Which change is made by adding an acid?

21 Which process is a renewable energy source?

A combustion of coal

B electrolysis of aluminium oxide

C fractional distillation of petroleum

D photosynthesis

22 An element X forms an ion X^{3-}.

In which group of the Periodic Table will this element be found?

A Group I

B Group III

C Group V

D Group VII

23 Which two gases do not damage limestone buildings?

A nitrogen and carbon monoxide

B nitrogen dioxide and carbon monoxide

C nitrogen dioxide and carbon dioxide

D sulfur dioxide and carbon dioxide

www.dynamicpapers.com

24 A metal, X, has a low melting point, reacts with water, forms only one oxide and is extracted from its ore by electrolysis.

What is the identity of X?

A aluminium

B copper

C iron

D sodium

25 Metallic objects may be decorated by having very thin layers of gold applied to them.

Which properties of gold make it suitable for this use?

	it conducts electricity	it is malleable	it is unreactive
A	✗	✓	✓
B	✓	✗	✓
C	✓	✓	✗
D	✓	✓	✓

26 Iron pipes corrode rapidly when exposed to sea water.

Which metal, when attached to the iron, would **not** offer protection against corrosion?

A aluminium

B copper

C magnesium

D zinc

27 Metal **M** will displace copper from aqueous copper(II) sulfate solution, but will not displace iron from aqueous iron(II) sulfate solution. **M** is extracted from its oxide by heating the oxide with carbon.

What is the order of reactivity of these four metals?

	least reactive →			most reactive
A	sodium	metal **M**	iron	copper
B	sodium	iron	metal **M**	copper
C	copper	iron	metal **M**	sodium
D	copper	metal **M**	iron	sodium

www.dynamicpapers.com

28 Which gas **can** be removed from the exhaust gases of a petrol-powered car by its catalytic converter?

A carbon monoxide

B carbon dioxide

C nitrogen

D steam

29 What is the function of silica, SiO_2, in the equation shown below?

$$CaO + SiO_2 \rightarrow CaSiO_3$$

A a basic oxide

B a reducing agent

C an acidic oxide

D an oxidising agent

30 A mixture of two gases has no effect on either damp blue litmus paper or damp red litmus paper.

Which gases are present in the mixture?

A ammonia and oxygen

B carbon dioxide and sulfur dioxide

C chlorine and hydrogen

D hydrogen and oxygen

31 Which contains the greatest mass of nitrogen?

A 0.5 moles $(NH_4)_2SO_4$

B 1 mole NH_4NO_3

C 1.5 moles $(NH_4)_3PO_4$

D 2 moles $CO(NH_2)_2$

www.dynamicpapers.com

32

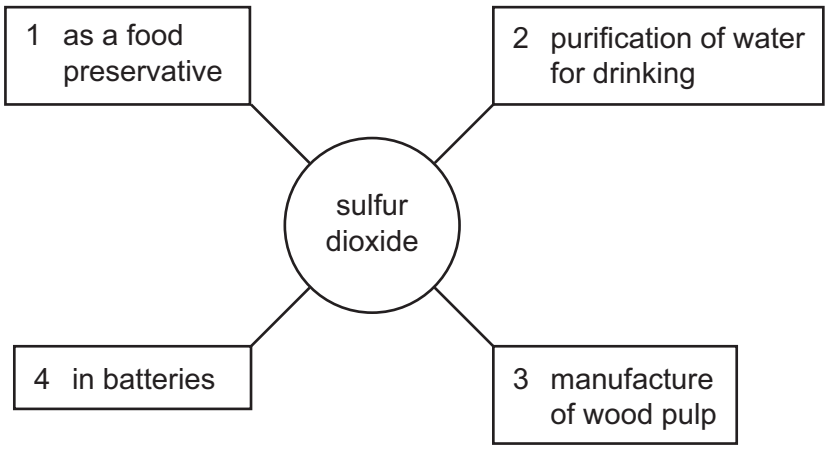

The diagram shows some of the uses of sulfur dioxide.

Which two of the numbered boxes are correct?

A 1 and 2 **B** 1 and 3 **C** 2 and 3 **D** 2 and 4

33 Which statement about macromolecules is correct?

A Nylon and *Terylene* are both polyesters.

B Proteins and nylon have the same monomer units.

C Proteins have the same amide linkages as nylon.

D *Terylene* and fats are esters but with different linkages.

34 Which row shows both the correct source and the correct effect of the named pollutant?

	pollutant	source	effect
A	carbon monoxide	incomplete combustion of carbon-containing materials	global warming
B	oxides of nitrogen	decaying vegetable matter	global warming
C	ozone	photochemical reactions	acid rain
D	sulfur dioxide	volcanoes	acid rain

© UCLES 2012

www.dynamicpapers.com

35

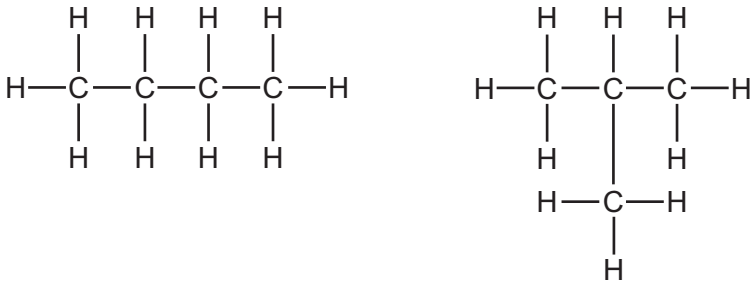

The diagram shows two compounds.

It can be predicted from their formulae that the compounds have the same

A boiling point.

B composition by mass.

C melting point.

D structural formula.

36 Which statement concerning isomers is true?

A Diamond and graphite are isomers of each other.

B Isomers have the general formula C_nH_{2n+2}.

C Isomers have the same molecular formula.

D Macromolecules are isomers of the small molecules from which they are made.

37 Which compound will react with ethanol to form an ester?

A

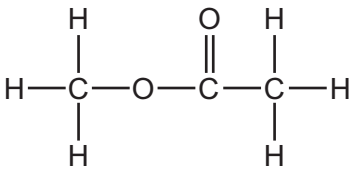

B

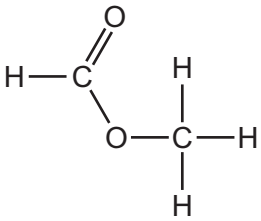

C

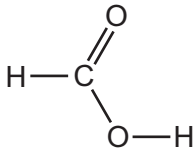

D

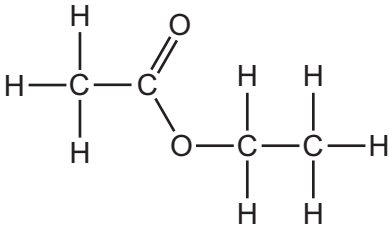

www.dynamicpapers.com

38 In the purification of water, what is the purpose of carbon?

A to desalinate

B to disinfect

C to remove odours

D to remove solids

39 Four conversions are listed.

1 amino acids to proteins

2 ethene to poly(ethene)

3 proteins to amino acids

4 starch to glucose

Which two conversions are **not** examples of hydrolysis?

A 1 and 2 **B** 1 and 4 **C** 2 and 3 **D** 2 and 4

40 What is the name of the ester $CH_3COOC_2H_5$?

A ethyl ethanoate

B ethyl methanoate

C methyl ethanoate

D methyl methanoate

© UCLES 2012

www.dynamicpapers.com

BLANK PAGE

www.dynamicpapers.com

BLANK PAGE

www.dynamicpapers.com

BLANK PAGE

www.dynamicpapers.com

DATA SHEET
The Periodic Table of the Elements

Group I	Group II											Group III	Group IV	Group V	Group VI	Group VII	Group 0
							1 **H** Hydrogen 1										4 **He** Helium 2
7 **Li** Lithium 3	9 **Be** Beryllium 4											11 **B** Boron 5	12 **C** Carbon 6	14 **N** Nitrogen 7	16 **O** Oxygen 8	19 **F** Fluorine 9	20 **Ne** Neon 10
23 **Na** Sodium 11	24 **Mg** Magnesium 12											27 **Al** Aluminium 13	28 **Si** Silicon 14	31 **P** Phosphorus 15	32 **S** Sulfur 16	35.5 **Cl** Chlorine 17	40 **Ar** Argon 18
39 **K** Potassium 19	40 **Ca** Calcium 20	45 **Sc** Scandium 21	48 **Ti** Titanium 22	51 **V** Vanadium 23	52 **Cr** Chromium 24	55 **Mn** Manganese 25	56 **Fe** Iron 26	59 **Co** Cobalt 27	59 **Ni** Nickel 28	64 **Cu** Copper 29	65 **Zn** Zinc 30	70 **Ga** Gallium 31	73 **Ge** Germanium 32	75 **As** Arsenic 33	79 **Se** Selenium 34	80 **Br** Bromine 35	84 **Kr** Krypton 36
85 **Rb** Rubidium 37	88 **Sr** Strontium 38	89 **Y** Yttrium 39	91 **Zr** Zirconium 40	93 **Nb** Niobium 41	96 **Mo** Molybdenum 42	**Tc** Technetium 43	101 **Ru** Ruthenium 44	103 **Rh** Rhodium 45	106 **Pd** Palladium 46	108 **Ag** Silver 47	112 **Cd** Cadmium 48	115 **In** Indium 49	119 **Sn** Tin 50	122 **Sb** Antimony 51	128 **Te** Tellurium 52	127 **I** Iodine 53	131 **Xe** Xenon 54
133 **Cs** Caesium 55	137 **Ba** Barium 56	139 **La** Lanthanum 57 *	178 **Hf** Hafnium 72	181 **Ta** Tantalum 73	184 **W** Tungsten 74	186 **Re** Rhenium 75	190 **Os** Osmium 76	192 **Ir** Iridium 77	195 **Pt** Platinum 78	197 **Au** Gold 79	201 **Hg** Mercury 80	204 **Tl** Thallium 81	207 **Pb** Lead 82	209 **Bi** Bismuth 83	**Po** Polonium 84	**At** Astatine 85	**Rn** Radon 86
Fr Francium 87	226 **Ra** Radium 88	227 **Ac** Actinium 89 †															

140 **Ce** Cerium 58	141 **Pr** Praseodymium 59	144 **Nd** Neodymium 60	**Pm** Promethium 61	150 **Sm** Samarium 62	152 **Eu** Europium 63	157 **Gd** Gadolinium 64	159 **Tb** Terbium 65	162 **Dy** Dysprosium 66	165 **Ho** Holmium 67	167 **Er** Erbium 68	169 **Tm** Thulium 69	173 **Yb** Ytterbium 70	175 **Lu** Lutetium 71
232 **Th** Thorium 90	**Pa** Protactinium 91	238 **U** Uranium 92	**Np** Neptunium 93	**Pu** Plutonium 94	**Am** Americium 95	**Cm** Curium 96	**Bk** Berkelium 97	**Cf** Californium 98	**Es** Einsteinium 99	**Fm** Fermium 100	**Md** Mendelevium 101	**No** Nobelium 102	**Lr** Lawrencium 103

*58-71 Lanthanoid series
†90-103 Actinoid series

Key

a
X
b

a = relative atomic mass
X = atomic symbol
b = proton (atomic) number

The volume of one mole of any gas is 24 dm^3 at room temperature and pressure (r.t.p.).

Permission to reproduce items where third-party owned material protected by copyright is included has been sought and cleared where possible. Every reasonable effort has been made by the publisher (UCLES) to trace copyright holders, but if any items requiring clearance have unwittingly been included, the publisher will be pleased to make amends at the earliest possible opportunity.

University of Cambridge International Examinations is part of the Cambridge Assessment Group. Cambridge Assessment is the brand name of University of Cambridge Local Examinations Syndicate (UCLES), which is itself a department of the University of Cambridge.

© UCLES 2012