www.dynamicpapers.com

CAMBRIDGE INTERNATIONAL EXAMINATIONS
General Certificate of Education Ordinary Level

CHEMISTRY **5070/01**

Paper 1 Multiple Choice

October/November 2003

1 hour

Additional Materials: Multiple Choice Answer Sheet
Soft clean eraser
Soft pencil (type B or HB is recommended)

READ THESE INSTRUCTIONS FIRST

Write in soft pencil.
Do not use staples, paper clips, highlighters, glue or correction fluid.
Write your name, Centre number and candidate number on the answer sheet in the spaces provided unless this has been done for you.

There are **forty** questions on this paper. Answer **all** questions. For each question there are four possible answers **A**, **B**, **C**, and **D**.
Choose the **one** you consider correct and record your choice in **soft pencil** on the separate answer sheet.

Read the instructions on the Answer Sheet very carefully.

Each correct answer will score one mark. A mark will not be deducted for a wrong answer.
Any rough working should be done in this booklet.
A copy of the Periodic Table is printed on page 20.

This document consists of **18** printed pages and **2** blank pages.

MML 5269 3/03 S60199/1
© CIE 2003

UNIVERSITY *of* CAMBRIDGE
Local Examinations Syndicate

[Turn over

www.dynamicpapers.com

1 What is the most suitable way of investigating the different food colourings in some drinks?

A crystallisation

B filtration

C fractional distillation

D paper chromatography

2

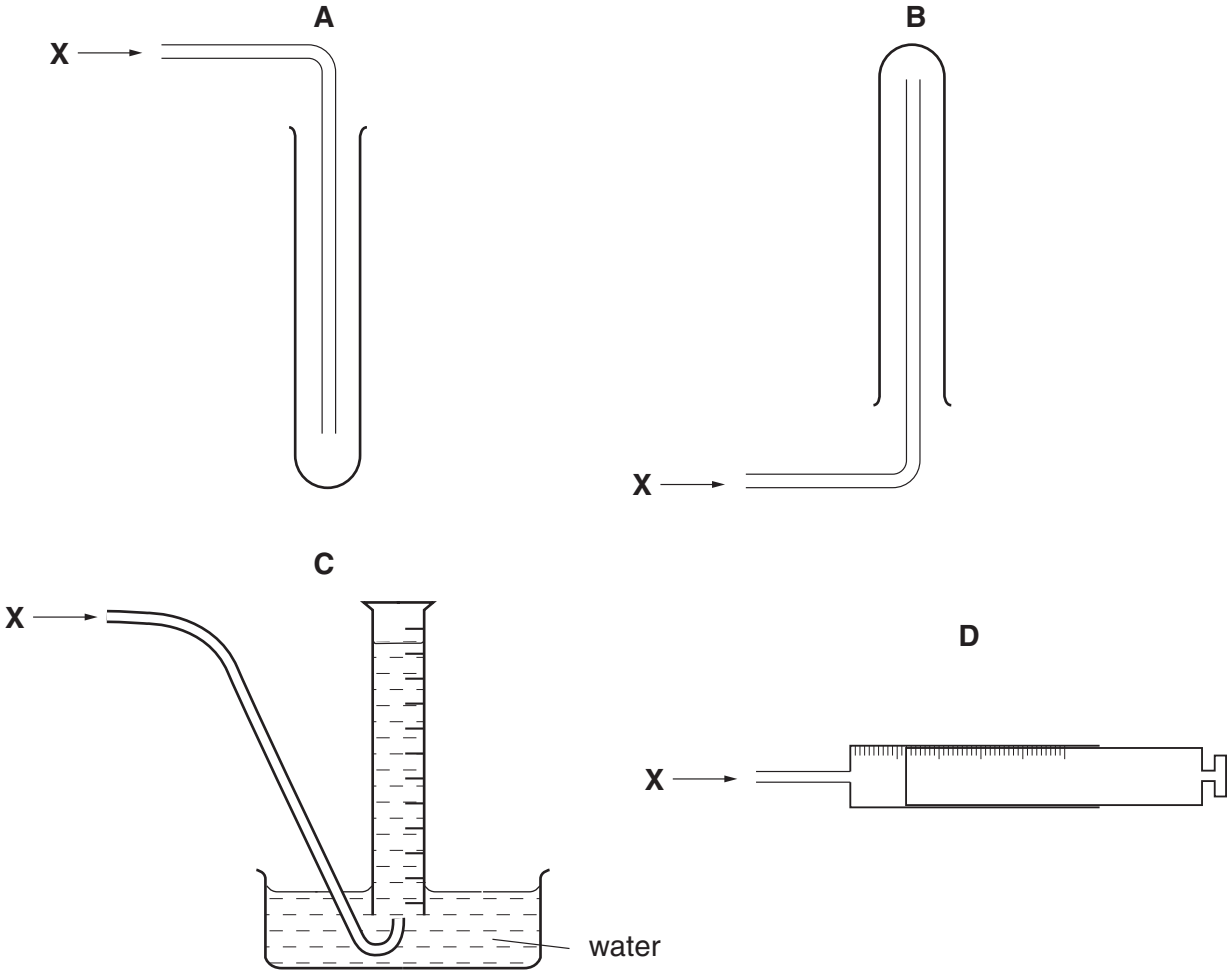

A gas, **X**, is less dense than air and insoluble in water.

Which method **cannot** be used to collect the gas?

www.dynamicpapers.com

3

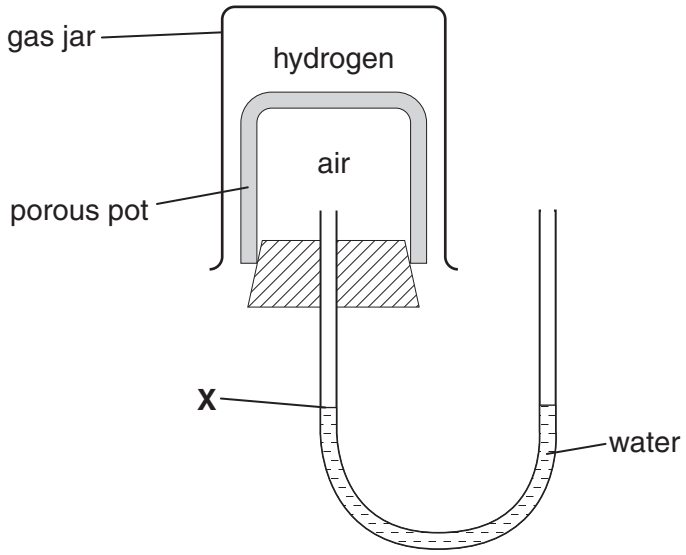

The apparatus shown in the diagram was set up.

Over a period of time how will the water level at **X** change?

A It will fall, then rise and return to **X**.

B It will fall and remain at a lower level.

C It will rise, then fall then return to **X**.

D It will rise and remain at a higher level.

4 A salt is dissolved in water. The results of two separate tests on it are shown in the table.

	test	result
1	add aqueous ammonia	a white precipitate which dissolves when an excess of aqueous ammonia is added
2	add dilute nitric acid then aqueous barium nitrate	a white precipitate

What is the salt?

A aluminium chloride

B aluminium sulphate

C zinc chloride

D zinc sulphate

www.dynamicpapers.com

5 A researcher notices that atoms of an element **X** are releasing energy.

Why does this happen?

A The atoms are affected by light.

B The atoms are radioactive.

C The atoms react with argon in the air.

D The atoms are evaporating.

6 An atom of element **X** is represented by $^{7}_{3}\mathbf{X}$.

Which statement about an atom of **X** is correct?

A It is in Group III of the Periodic Table.

B It is in Group VII of the Periodic Table.

C The total number of protons and electrons is 6.

D The total number of protons and neutrons is 10.

7 In which pair of substances, does each have a giant molecular structure?

A diamond, iodine

B diamond, silica (sand)

C iodine, methane

D methane, silica (sand)

8 In which substance is each carbon atom **covalently** bonded to only three other atoms?

A carbon dioxide

B diamond

C graphite

D methane

www.dynamicpapers.com

9 How many electrons are shared in the covalent bonding of a methane molecule?

A 2

B 4

C 6

D 8

10 The table gives information about the ability of four substances to conduct electricity.

substance	
W	does not conduct under any conditions
X	conducts only in aqueous solution
Y	conducts when molten and when solid
Z	conducts when molten and when in aqueous solution

What could these four substances be?

	W	**X**	**Y**	**Z**
A	Pb	HC*l*	NaC*l*	S
B	S	HC*l*	NaC*l*	Pb
C	S	HC*l*	Pb	NaC*l*
D	S	NaC*l*	HC*l*	Pb

11 What is the mass of magnesium which completely reacts with 250 cm^3 of 1.0 mol / dm^3 sulphuric acid?

A 6 g **B** 12 g **C** 48 g **D** 96 g

12 A volume of ethane, C_2H_6, at r.t.p. has a mass of 20 g.

What is the mass of an equal volume of propene, C_3H_6, at r.t.p.?

A 20 g **B** 21 g **C** 28 g **D** 42 g

www.dynamicpapers.com

13

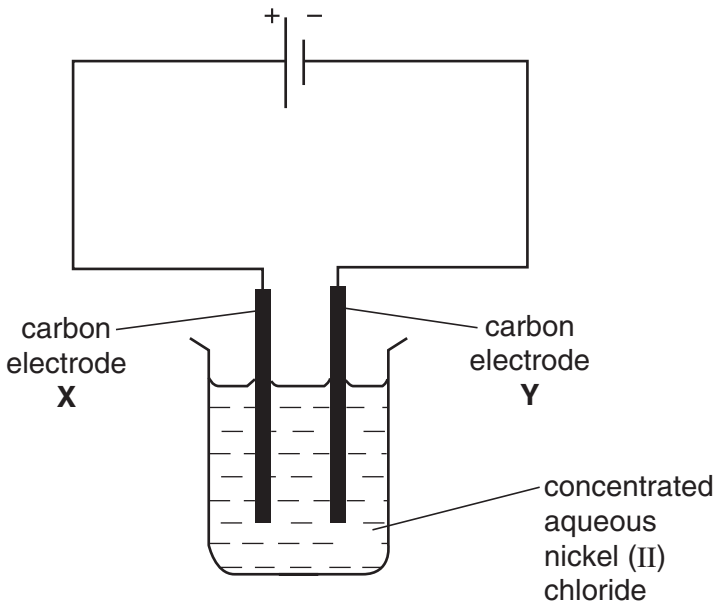

Apparatus is set up as shown in the diagram.

What occurs at electrode **X**?

A Chloride ions are oxidised.

B Chloride ions are reduced.

C Nickel ions are oxidised.

D Nickel is deposited.

14 Which of the following, when added to water, makes a solution that is a good conductor of electricity?

A calcium carbonate

B copper

C ethanol

D sodium hydroxide

www.dynamicpapers.com

15

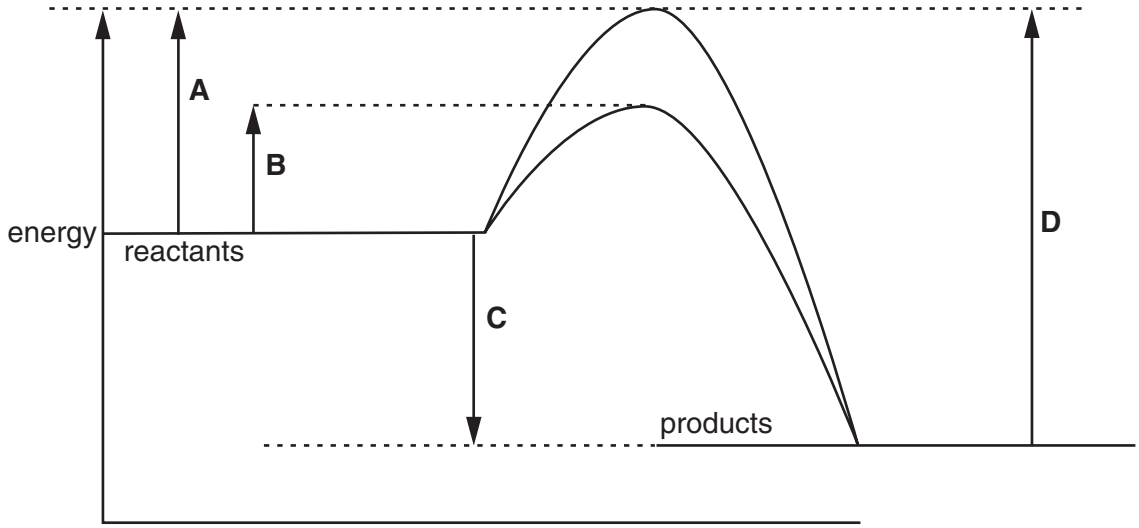

The diagram shows an energy profile diagram for a chemical reaction.

Which energy change is the activation energy for the catalysed reaction?

16 The formation of hydrogen iodide from hydrogen and iodine is an endothermic reaction.

$$H-H + I-I \longrightarrow H-I + H-I$$

What may be deduced from this information?

A The number of bonds broken is greater than the number of bonds formed.

B The formation of H – I bonds absorbs energy.

C The products possess less energy than the reactants.

D The total energy change in bond formation is less than that in bond breaking.

www.dynamicpapers.com

17

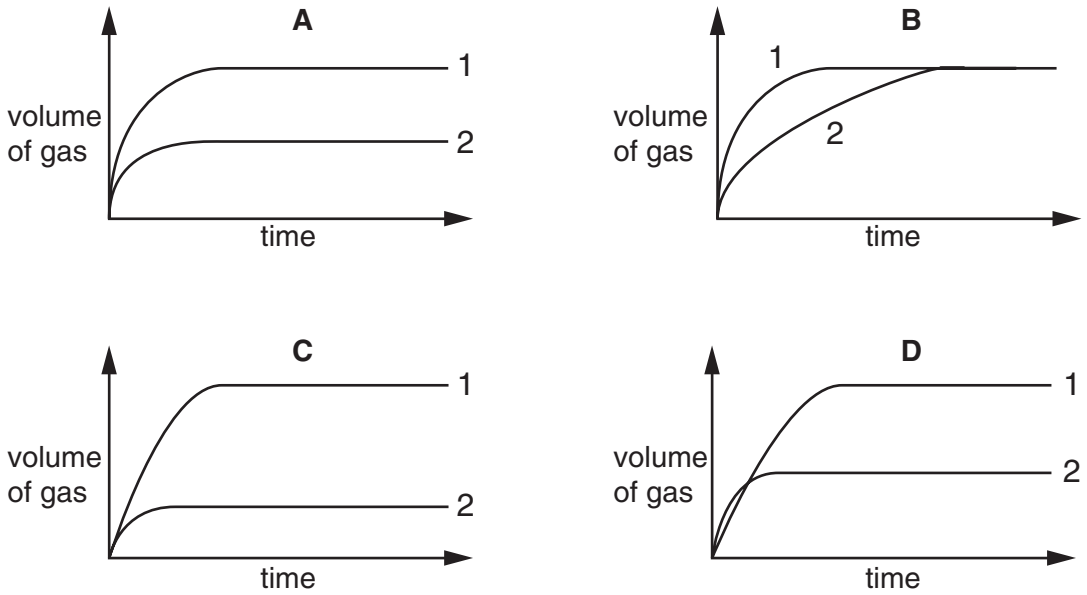

Calcium carbonate was reacted with an excess of dilute hydrochloric acid at room temperature.

$$CaCO_3 + 2HCl \longrightarrow CaCl_2 + H_2O + CO_2$$

Two experiments were carried out.

Experiment 1 100 g of calcium carbonate in large lumps.

Experiment 2 50 g of calcium carbonate as a fine powder.

Which of the graphs is correct?

18 When acidified potassium manganate(VII) is reduced, which colour change occurs?

A from colourless to purple

B from green to orange

C from orange to green

D from purple to colourless

www.dynamicpapers.com

19 The pH of an aqueous solution of hydrochloric acid is 2.

What will be the pH of the acid after the addition of 10 g of sodium chloride?

A 1

B 2

C 7

D 9

20 An acid, **X**, was added to a solution of the nitrate of metal **Y**. A dense white precipitate was formed.

What are **X** and **Y**?

	acid **X**	metal **Y**
A	hydrochloric	calcium
B	nitric	zinc
C	sulphuric	aluminium
D	sulphuric	barium

21 Aluminium sulphate is used in water treatment. Aqueous aluminium sulphate is acidic.

The table shows the results of tests on four different samples of treated water.

To which sample had an excess of aluminium sulphate been added?

sample	pH of sample	reaction with an excess of aqueous ammonia
A	3	white precipitate
B	3	no reaction
C	7	no reaction
D	11	white precipitate

22 Which statement about the alkali metals is true?

A they form covalent bonds with Group VII elements

B they form oxides on reacting with water

C their melting points decrease on descending Group I

D their reactivities decrease on descending Group I

www.dynamicpapers.com

23

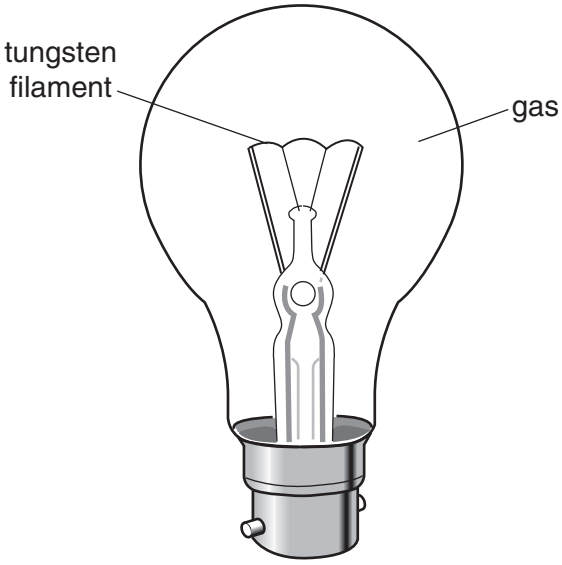

Which gas is present in the light bulb?

A argon

B krypton

C nitrogen

D oxygen

24 Which shows the correct catalyst for each industrial process?

	manufacture of sulphuric acid	manufacture of ammonia	manufacture of margarine
A	nickel	iron	vanadium(V) oxide
B	nickel	vanadium(V) oxide	iron
C	vanadium(V) oxide	iron	nickel
D	vanadium(V) oxide	nickel	iron

www.dynamicpapers.com

25 Which statement is **not** a reason for the importance of recycling aluminium?

A Aluminium is a rare metal in the Earth's crust.

B The demand for aluminium continues to rise annually.

C The extraction of aluminium from its ore is expensive.

D The properties of aluminium make it one of the most useful of all metals.

26 Three types of steel have different properties.

steel 1	easily shaped
steel 2	brittle
steel 3	resistant to corrosion

What are the names of these three types of steel?

	steel 1	steel 2	steel 3
A	high carbon	mild	stainless
B	high carbon	stainless	mild
C	mild	high carbon	stainless
D	mild	stainless	high carbon

27

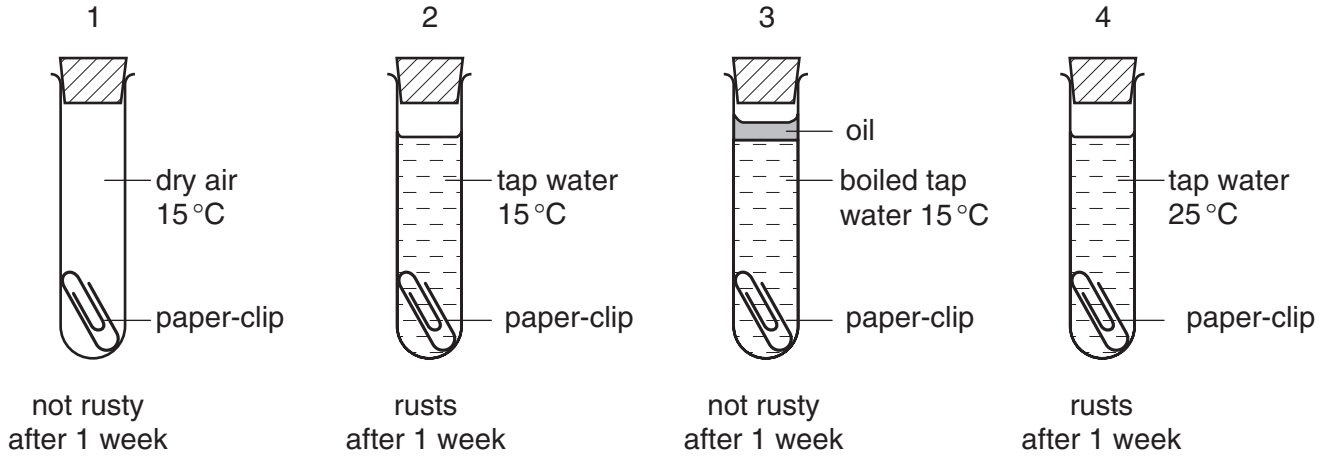

Four experiments on rusting are shown.

Which two experiments can be used to show that air is needed for iron to rust?

A 1 and 3

B 1 and 4

C 2 and 3

D 2 and 4

www.dynamicpapers.com

28 The metals iron, lead and zinc can each be manufactured by the reduction of the oxides with coke.

What is the correct order of the ease of reduction of the metal oxides?

	oxides becoming more difficult to reduce →
A	iron, lead, zinc
B	iron, zinc, lead
C	lead, iron, zinc
D	zinc, iron, lead

29

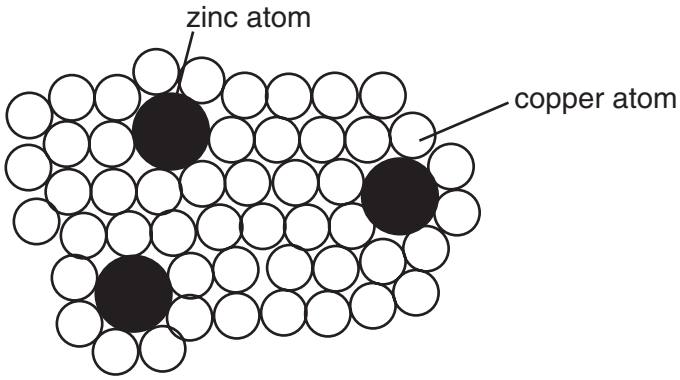

The diagram shows the structure of brass.

Why is brass harder than pure copper?

A The zinc atoms form strong covalent bonds with copper atoms.

B The zinc atoms prevent layers of copper atoms from slipping over each other easily.

C The zinc atoms prevent the ‘sea of electrons’ from moving freely in the lattice.

D Zinc atoms have more electrons than copper atoms.

www.dynamicpapers.com

30 Which of the following methods would **not** produce ammonia?

A heating concentrated aqueous ammonia

B heating ammonium chloride with calcium hydroxide

C heating ammonium sulphate with sodium hydroxide

D heating ammonium sulphate with dilute hydrochloric acid

31 Aqueous copper(II) sulphate is electrolysed using carbon electrodes.

What happens to the electrolyte?

A It becomes more acidic.

B It becomes more alkaline.

C It turns deeper blue.

D It remains unchanged.

32 The water in a lake showed signs of eutrophication.

What could be the cause of this?

A increasing the amount of dissolved fertiliser

B increasing the amount of dissolved oxygen

C decreasing the amount of dissolved mineral salts

D decreasing the number of bacteria

33 Methane, sulphur dioxide and carbon dioxide are gases which affect the atmosphere and the environment.

In what way do these gases affect the environment?

	methane	sulphur dioxide	carbon dioxide
A	depletion of the ozone layer	acid rain	global warming
B	global warming	photochemical smog	acid rain
C	photochemical smog	global warming	depletion of the ozone layer
D	global warming	acid rain	global warming

www.dynamicpapers.com

34 The macromolecules of proteins, fats and carbohydrates can all be broken down into their simple units by a similar process.

What is the process called?

A esterification

B hydrolysis

C oxidation

D reduction

35 The repeating units of two polymers, **X** and **Y**, are shown below.

X

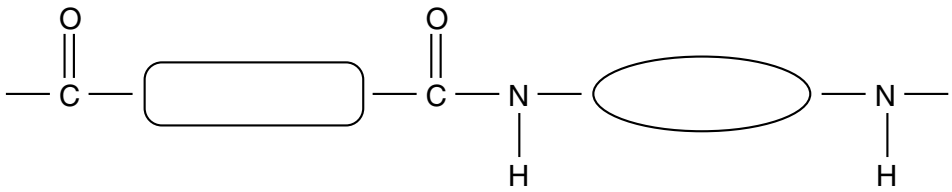

Y

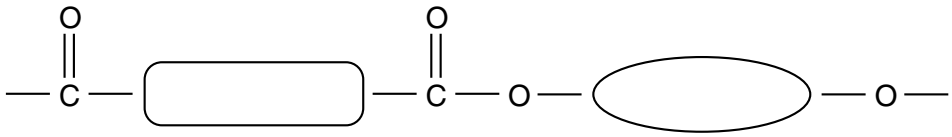

What are **X** and **Y**?

	X	**Y**
A	nylon	*Terylene*
B	starch	*Terylene*
C	protein	starch
D	nylon	protein

www.dynamicpapers.com

36 The table shows the results of tests carried out on compound **X**.

test	result
bromine water added	decolourised
sodium carbonate added	colourless gas evolved

Which formula represents compound **X**?

A

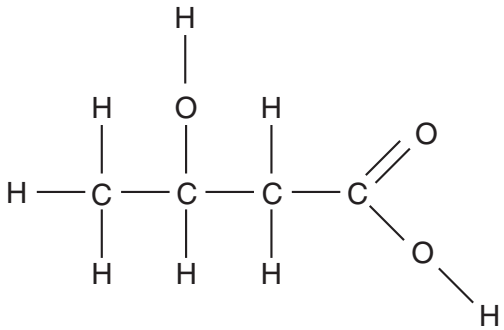

B

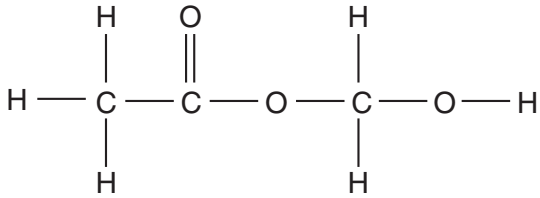

C

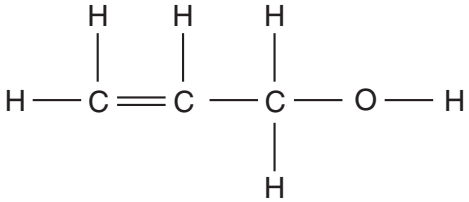

D

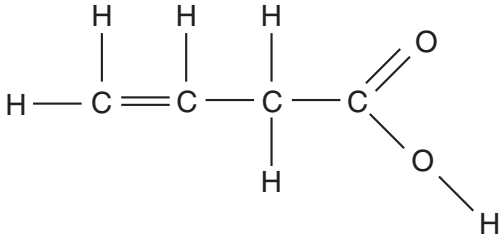

37 Butane and methylpropane are isomers.

Which formula is different for the two isomers?

A empirical formula

B general formula

C molecular formula

D structural formula

www.dynamicpapers.com

38 What is the general formula of the homologous series of carboxylic acids?

methanoic acid	HCO_2H
ethanoic acid	CH_3CO_2H
propanoic acid	$C_2H_5CO_2H$
butanoic acid	$C_3H_7CO_2H$

A CHO

B $C_nH_{2n}O$

C $C_nH_nO_n$

D $C_nH_{2n}O_2$

39 A section of a polymer is shown.

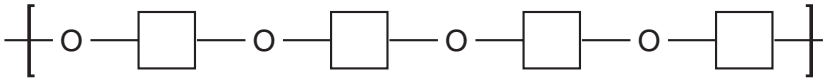

The monomer is

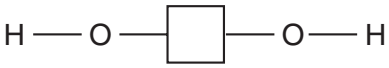

The monomer undergoes condensation polymerisation. What is made each time a monomer adds to the polymer?

A hydrogen molecules, H_2

B hydroxide ions, OH^-

C oxygen atoms, O

D water molecules, H_2O

www.dynamicpapers.com

40

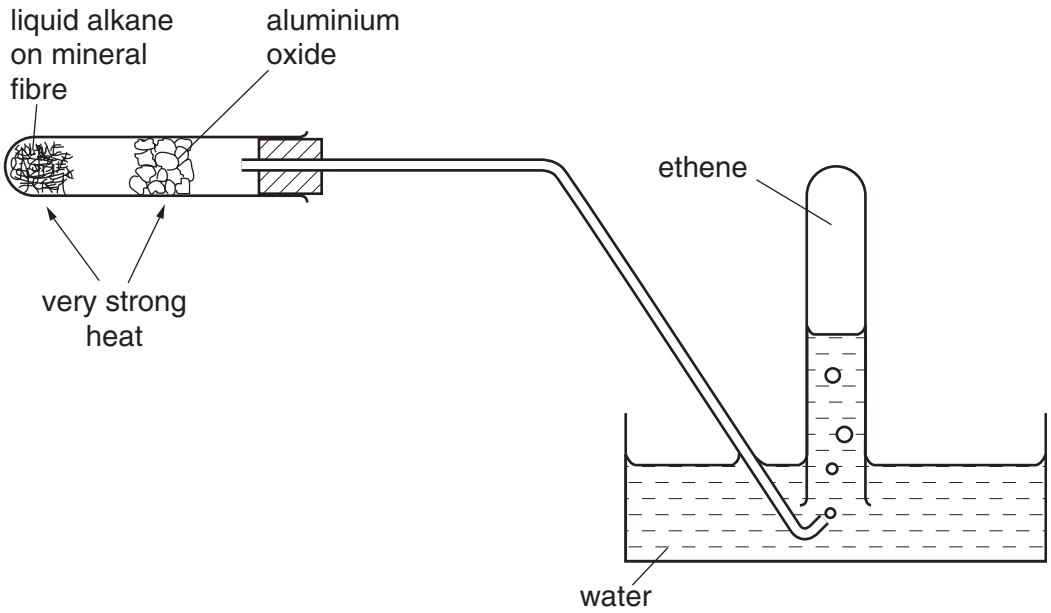

The experiment shown is carried out.

What process occurs?

A cracking

B dehydrogenation

C distillation

D polymerisation

www.dynamicpapers.com

BLANK PAGE

www.dynamicpapers.com

BLANK PAGE

www.dynamicpapers.com

DATA SHEET
The Periodic Table of the Elements

Group I	Group II											Group III	Group IV	Group V	Group VI	Group VII	Group 0
							1 **H** Hydrogen 1										4 **He** Helium 2
7 **Li** Lithium 3	9 **Be** Beryllium 4											11 **B** Boron 5	12 **C** Carbon 6	14 **N** Nitrogen 7	16 **O** Oxygen 8	19 **F** Fluorine 9	20 **Ne** Neon 10
23 **Na** Sodium 11	24 **Mg** Magnesium 12											27 **Al** Aluminium 13	28 **Si** Silicon 14	31 **P** Phosphorus 15	32 **S** Sulphur 16	35.5 **Cl** Chlorine 17	40 **Ar** Argon 18
39 **K** Potassium 19	40 **Ca** Calcium 20	45 **Sc** Scandium 21	48 **Ti** Titanium 22	51 **V** Vanadium 23	52 **Cr** Chromium 24	55 **Mn** Manganese 25	56 **Fe** Iron 26	59 **Co** Cobalt 27	59 **Ni** Nickel 28	64 **Cu** Copper 29	65 **Zn** Zinc 30	70 **Ga** Gallium 31	73 **Ge** Germanium 32	75 **As** Arsenic 33	79 **Se** Selenium 34	80 **Br** Bromine 35	84 **Kr** Krypton 36
85 **Rb** Rubidium 37	88 **Sr** Strontium 38	89 **Y** Yttrium 39	91 **Zr** Zirconium 40	93 **Nb** Niobium 41	96 **Mo** Molybdenum 42	**Tc** Technetium 43	101 **Ru** Ruthenium 44	103 **Rh** Rhodium 45	106 **Pd** Palladium 46	108 **Ag** Silver 47	112 **Cd** Cadmium 48	115 **In** Indium 49	119 **Sn** Tin 50	122 **Sb** Antimony 51	128 **Te** Tellurium 52	127 **I** Iodine 53	131 **Xe** Xenon 54
133 **Cs** Caesium 55	137 **Ba** Barium 56	139 **La** Lanthanum 57 *	178 **Hf** Hafnium 72	181 **Ta** Tantalum 73	184 **W** Tungsten 74	186 **Re** Rhenium 75	190 **Os** Osmium 76	192 **Ir** Iridium 77	195 **Pt** Platinum 78	197 **Au** Gold 79	201 **Hg** Mercury 80	204 **Tl** Thallium 81	207 **Pb** Lead 82	209 **Bi** Bismuth 83	**Po** Polonium 84	**At** Astatine 85	**Rn** Radon 86
Fr Francium 87	226 **Ra** Radium 88	227 **Ac** Actinium 89 †															

140 **Ce** Cerium 58	141 **Pr** Praseodymium 59	144 **Nd** Neodymium 60	**Pm** Promethium 61	150 **Sm** Samarium 62	152 **Eu** Europium 63	157 **Gd** Gadolinium 64	159 **Tb** Terbium 65	162 **Dy** Dysprosium 66	165 **Ho** Holmium 67	167 **Er** Erbium 68	169 **Tm** Thulium 69	173 **Yb** Ytterbium 70	175 **Lu** Lutetium 71
232 **Th** Thorium 90	**Pa** Protactinium 91	238 **U** Uranium 92	**Np** Neptunium 93	**Pu** Plutonium 94	**Am** Americium 95	**Cm** Curium 96	**Bk** Berkelium 97	**Cf** Californium 98	**Es** Einsteinium 99	**Fm** Fermium 100	**Md** Mendelevium 101	**No** Nobelium 102	**Lr** Lawrencium 103

*58-71 Lanthanoid series
†90-103 Actinoid series

Key

a **X** b	a = relative atomic mass X = atomic symbol b = proton (atomic) number

The volume of one mole of any gas is 24 dm^3 at room temperature and pressure (r.t.p.).