www.dynamicpapers.com

UNIVERSITY OF CAMBRIDGE INTERNATIONAL EXAMINATIONS
General Certificate of Education Ordinary Level

MATHEMATICS (SYLLABUS D) **4024/21**

Paper 2 **May/June 2010**

2 hours 30 minutes

Additional Materials: Answer Booklet/Paper, Electronic calculator, Geometrical instruments, Graph paper (2 sheets), Mathematical tables (optional)

READ THESE INSTRUCTIONS FIRST

If you have been given an Answer Booklet, follow the instructions on the front cover of the Booklet.
Write your Centre number, candidate number and name on all the work you hand in.
Write in dark blue or black pen.
You may use a pencil for any diagrams or graphs.
Do not use staples, paper clips, highlighters, glue or correction fluid.

Section A
Answer **all** questions.

Section B
Answer any **four** questions.

Show all your working on the same page as the rest of the answer.
Omission of essential working will result in loss of marks.
You are expected to use an electronic calculator to evaluate explicit numerical expressions. You may use mathematical tables as well if necessary.
If the degree of accuracy is not specified in the question, and if the answer is not exact, give the answer to three significant figures. Give answers in degrees to one decimal place.
For π, use either your calculator value or 3.142, unless the question requires the answer in terms of π.

At the end of the examination, fasten all your work securely together.
The number of marks is given in brackets [ ] at the end of each question or part question.
The total of the marks for this paper is 100.

This document consists of **10** printed pages and **2** blank pages.

DC (LEO/CGW) 15631/4
© UCLES 2010

UNIVERSITY of CAMBRIDGE International Examinations

[Turn over

www.dynamicpapers.com

Section A [52 marks]

Answer **all** questions in this section

1 A function is defined by $f(x) = \frac{x-2}{5}$.

(a) Find f(7). [1]

(b) Given that $f(t) = t$, find t. [2]

(c) Find $f^{-1}(x)$. [2]

---

2 Wasim owns a shop.
The table shows the cost price and selling price of three items in his shop.

Item	Cost Price ($)	Selling Price ($)
Trampoline	48	66
Swing	x	19.50
Bicycle	82	110

(a) Calculate his percentage profit when he sells a trampoline. [2]

(b) Wasim makes a profit of 30% when he sells a swing.

Calculate the cost price, $\$x$, of a swing. [3]

(c) In a sale, the selling price of a bicycle is reduced by 20%.

(i) Find the sale price of a bicycle. [1]

(ii)

THURSDAY SPECIAL

Save 10% off the **sale price**.

Jaspreet bought a bicycle on a Thursday.

Calculate the difference between the amount Jaspreet paid and the cost price. [2]

---

www.dynamicpapers.com

3

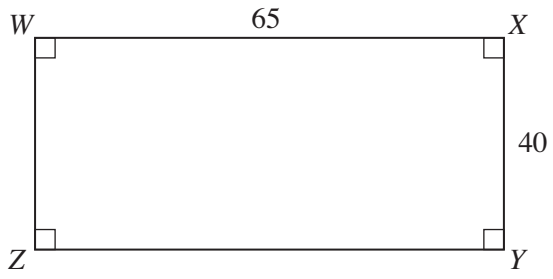

The diagram below is a sketch of a rectangular field $WXYZ$.
$WX = 65$ m and $XY = 40$ m.

(a) Using a scale of 1 cm to 5 m, make a scale drawing of the field. [1]

(b) **(i)** On your scale drawing, construct the locus of all the points in the field that are

I equidistant from Z and Y,
II 45 m from X. [2]

(ii) Hence label the region, **R**, of points that are nearer to Z than Y **and** not more than 45 m from X. [1]

(c) A post P is placed in the region **R** so that it is at the maximum distance from Y.
A post Q is placed at the midpoint of the line ZY.

(i) Label the posts P and Q on your drawing. [1]

(ii) By measurement, find

(a) the actual distance between the posts P and Q in the field, [1]

(b) the obtuse angle PQ makes with QY. [1]

---

4 **(a)** Express as a single fraction in its simplest form $\frac{4}{x+3} - \frac{3}{2x-1}$. [3]

(b) It is given that $k = \sqrt{2lm + 3n}$.

Express m in terms of k, l and n. [2]

(c) Solve the equation $3x^2 - 4x - 16 = 0$.
Give your answers correct to 2 decimal places. [4]

---

www.dynamicpapers.com

5

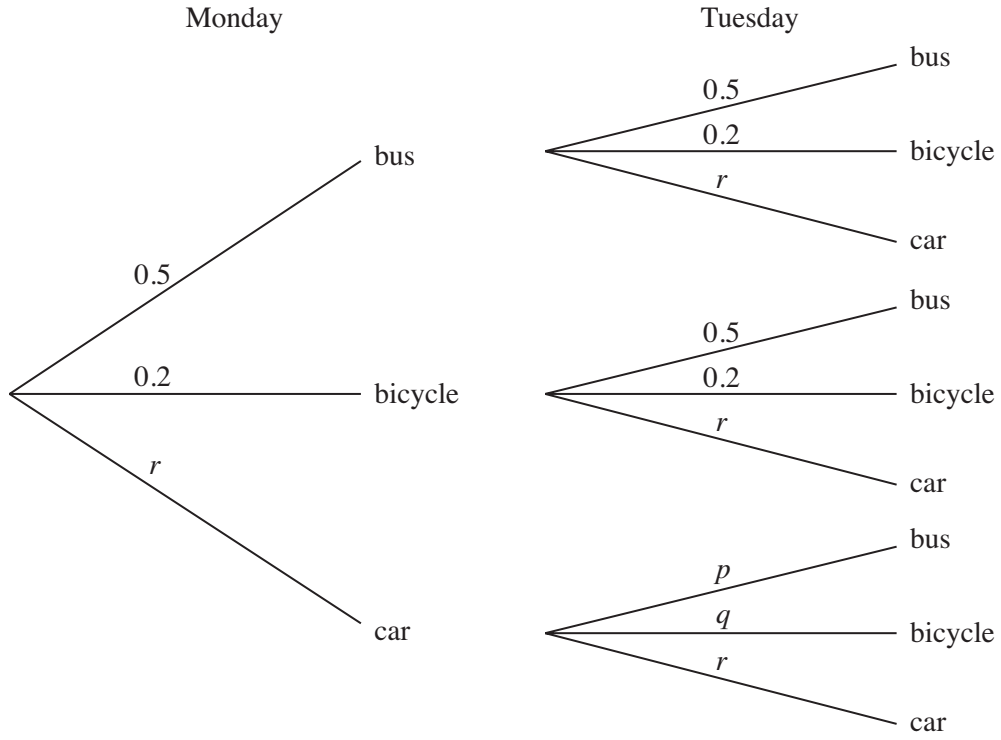

(a) Ben travels to work by bus, by bicycle or by car.
The probability that he travels by bus on any day is 0.5.
The probability that he travels by bicycle on any day is 0.2.
The tree diagram below shows some of the probabilities of the possible journeys on Monday and Tuesday.

(i) Find the values of p, q and r. [2]

(ii) Find the probability that Ben travels to work

(a) by bus on both Monday and Tuesday, [1]

(b) by bus on one day and by bicycle on the other day. [2]

(b)

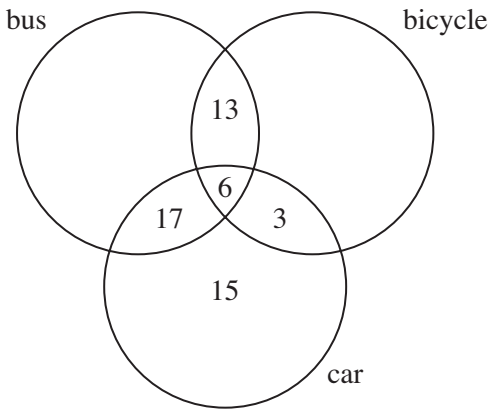

The Venn diagram shows the three means of transport used by a group of workers during a week.

(i) How many used both a bus and a car but not a bicycle? [1]

(ii) Twice as many **only** used a bicycle as **only** used a bus.
There were 78 workers in the group.

How many used a bus **only**? [2]

www.dynamicpapers.com

6

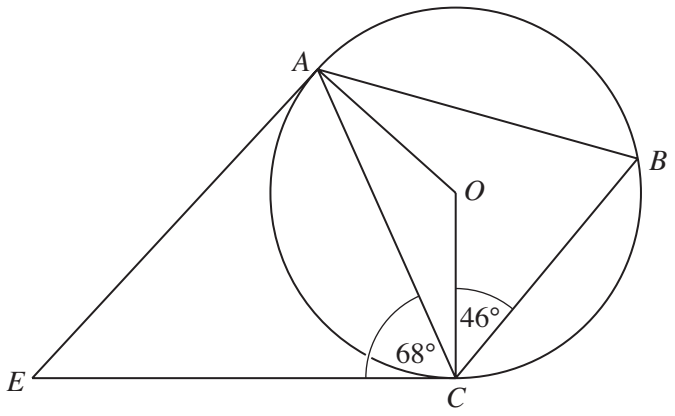

A, B and C are points on the circumference of a circle, centre O.
AE and CE are tangents to the circle.
$A\hat{C}E = 68°$ and $B\hat{C}O = 46°$.

(a) Calculate

(i) $A\hat{O}C$, [2]

(ii) $A\hat{E}C$. [1]

(b) Find the three angles of the triangle ABC and hence state the name given to this special triangle. [2]

---

7 **Answer the WHOLE of this question on a sheet of graph paper.**

The table below shows the amount of time spent playing sport each week by 80 students.

Time (t hours)	$0 < t \leqslant 2$	$2 < t \leqslant 4$	$4 < t \leqslant 6$	$6 < t \leqslant 8$	$8 < t \leqslant 10$
Frequency	20	31	22	5	2

(a) Calculate an estimate of the mean time spent playing sport each week by the students. [3]

(b) Copy and complete the cumulative frequency table below.

Time (t hours)	$t \leqslant 2$	$t \leqslant 4$	$t \leqslant 6$	$t \leqslant 8$	$t \leqslant 10$
Cumulative frequency	20	51			80

[1]

(c) Using a horizontal scale of 1 cm to represent 1 hour and a vertical scale of 1 cm to represent 5 students, draw a smooth cumulative frequency curve for this data. [3]

(d) Use your graph to estimate

(i) the median, [1]

(ii) the interquartile range. [2]

---

www.dynamicpapers.com

Section B [48 marks]

Answer **four** questions in this section.

Each question in this section carries 12 marks.

8 Answer the WHOLE of this question on a sheet of graph paper.

The table below shows some values of x and the corresponding values of y for

$$y = \frac{12}{x} - x.$$

x	1	2	3	4	5	6
y	11	4	1	–1	p	–4

(a) Calculate p. [1]

(b) Using a scale of 2 cm to represent 1 unit, draw a horizontal x-axis for $0 \leqslant x \leqslant 6$.
Using a scale of 1 cm to represent 1 unit, draw a vertical y-axis for $-4 \leqslant y \leqslant 14$.

On your axes, plot the points given in the table and join them with a smooth curve. [3]

(c) Use your graph to solve the equation $\frac{12}{x} - x = 2$ in the range $1 \leqslant x \leqslant 6$. [1]

(d) The equation $\frac{12}{x} = 2x$ can be solved using the intersection of your curve and a straight line.

(i) State the equation of this straight line. [1]

(ii) By drawing this straight line, solve the equation $\frac{12}{x} = 2x$. [2]

(e) The points A and B are (1, 11) and (4, –1) respectively.

Find the gradient of the line AB. [1]

(f) The line l is parallel to AB and is a tangent to the curve $y = \frac{12}{x} - x$.

(i) Draw the line l. [1]

(ii) Find the coordinates of the point where l crosses the y-axis. [1]

(iii) Hence find the equation of the line l. [1]

© UCLES 2010

www.dynamicpapers.com

9

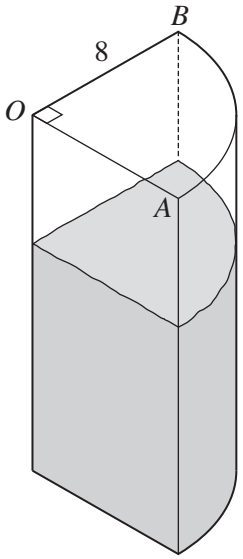

Diagram I

Diagram I shows a vessel in the shape of a prism.
The cross-section OAB is a sector of a circle of radius 8 cm and $A\hat{O}B = 90°$.

(a) **(i)** Calculate the perimeter of the sector OAB. [3]

(ii) The vessel, which stands on a horizontal table, contains 800cm^3 of water, shown shaded in the diagram.

Calculate the depth of the water in the vessel. [3]

(b)

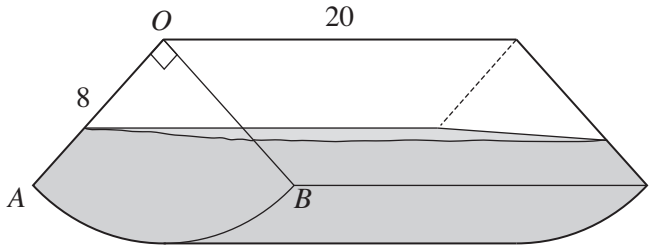

Diagram II

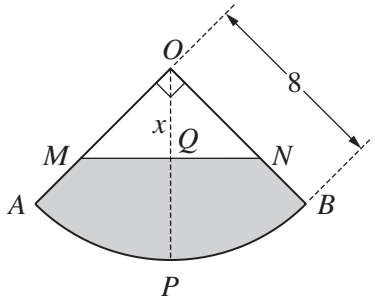

Diagram III

The vessel is now placed so that its curved surface is in contact with the horizontal table as shown in Diagram II.

Diagram III shows the cross-section of the vessel with the shaded section representing the water.
P is the midpoint of the arc AB and is in contact with the table.
Q is the point on the water surface, MN, which is vertically above P.

It is given that $OQ = x$ centimetres.

(i) **(a)** Write down an expression, in terms of x, for MN. [1]

(b) Show that the shaded area in Diagram III is $(16\pi - x^2)$ square centimetres. [2]

(ii) The vessel still contains $800\,\text{cm}^3$ of water.

Given that the length of the vessel is 20 cm, find the value of x. [3]

www.dynamicpapers.com

10

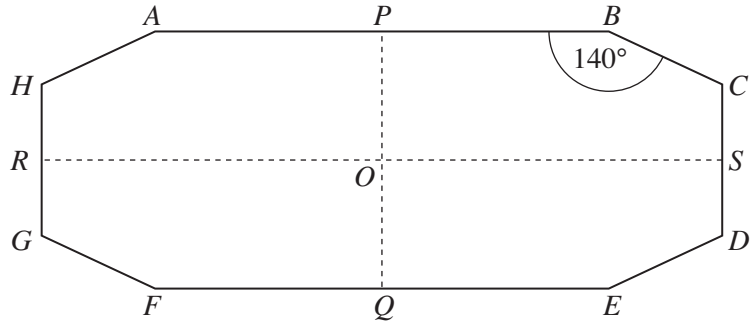

ABCDEFGH is an octagon with exactly two lines of symmetry.
These are shown by the dashed lines *PQ* and *RS* which intersect at *O*.
$A\hat{B}C = 140°$.

(a) Find

(i) $E\hat{F}G$, [1]

(ii) $F\hat{G}H$. [2]

(b)

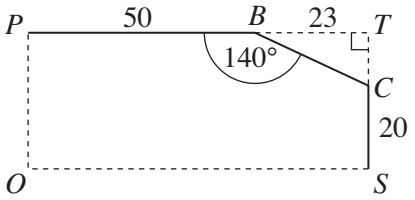

The diagram shows part of the octagon.

T is the point such that *PT* and *TS* are perpendicular.
PB = 50 cm, *BT* = 23 cm and *CS* = 20 cm.

(i) Calculate *CT*. [2]

(ii) Calculate the area of the pentagon *PBCSO*. [3]

(iii) Hence find the area of the octagon *ABCDEFGH*. [1]

(iv)

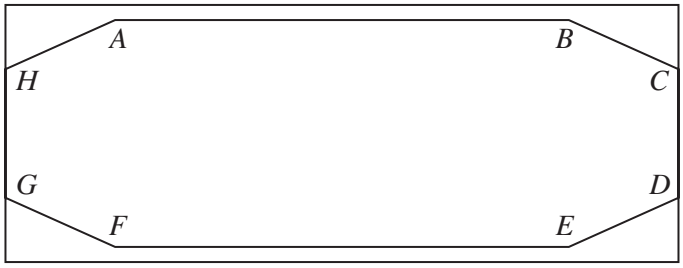

The octagonal shape *ABCDEFGH* is to be cut from a rectangular piece of card where the length and breadth, measured in centimetres, are integers.
The remaining card is wasted.
The card that is wasted must be kept to a minimum.

Find

(a) the length and breadth of the rectangular piece of card, [2]

(b) the area of the card that is wasted. [1]

www.dynamicpapers.com

11

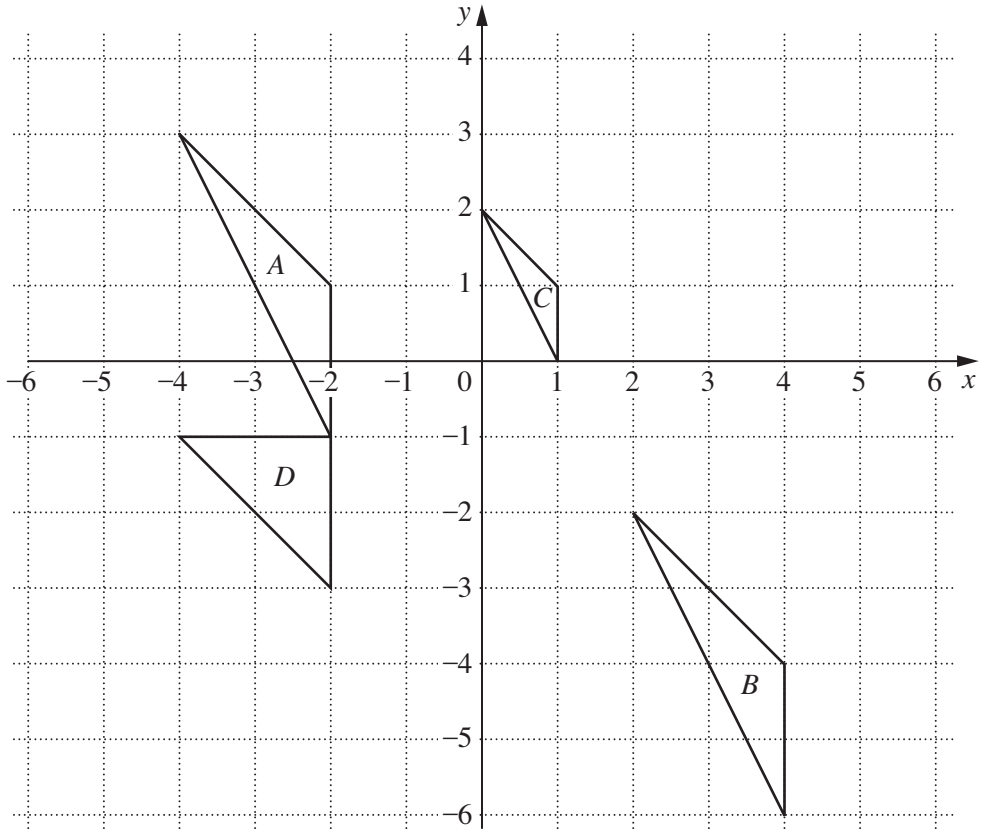

(a) The diagram shows triangles A, B, C and D.

(i) Triangle A is mapped onto triangle B by the translation **T**.

Write down the column vector that represents **T**. [1]

(ii) Describe **fully** the **single** transformation that maps triangle A onto triangle C. [3]

(iii) Triangle A is mapped onto triangle D by a **single** transformation.

What is the name of this transformation? [1]

(iv) Triangle D has one line of symmetry.

Find the equation of this line of symmetry. [2]

(b) K is the point (p, q).

(i) The transformation **U** is represented by the matrix $\begin{pmatrix} 0 & -1 \\ -1 & 0 \end{pmatrix}$.
This transformation maps the point K onto the point L.

Find, in terms of p and q, the coordinates of L. [2]

(ii) The transformation **V** is a rotation 90° clockwise about the point (0, 0).
This transformation maps the point K onto the point M.

Find, in terms of p and q, the coordinates of M. [2]

(iii) The point L is mapped onto the point M by the **single** transformation **W**.

Find the matrix that represents the transformation **W**. [1]

www.dynamicpapers.com

12 (a)

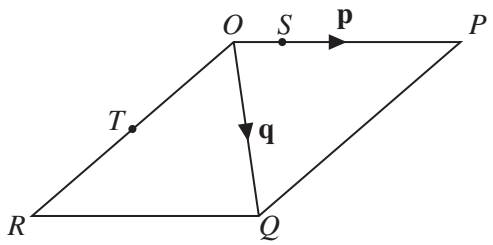

In the diagram, $OPQR$ is a parallelogram.
$\overrightarrow{OP} = \mathbf{p}$ and $\overrightarrow{OQ} = \mathbf{q}$.
S is the point on OP such that $OS : SP$ is $1 : 3$.
T is the midpoint of OR.

Giving your answers in their simplest form, find, in terms of **p** and **q**,

(i) $\overrightarrow{QP}$, [1]

(ii) $\overrightarrow{TS}$. [2]

(b)

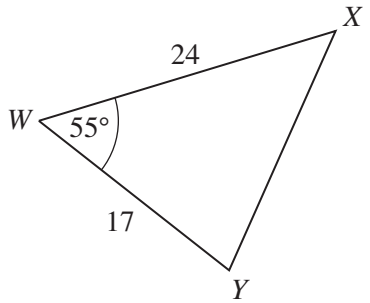

Diagram I

In triangle WXY, $WX = 24$ cm, $WY = 17$ cm and $X\hat{W}Y = 55°$.

(i) Calculate

(a) the area of triangle WXY, [2]

(b) XY. [4]

(ii)

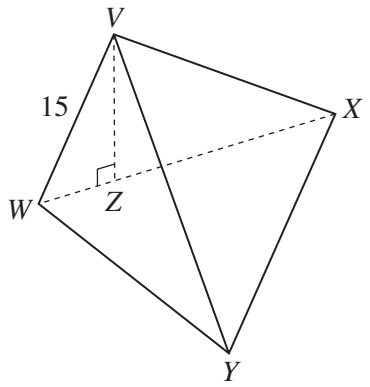

Diagram II

[Volume of a pyramid = $\frac{1}{3}$ × base area × height]

The triangle WXY shown in Diagram I forms the horizontal base of the triangular pyramid $VWXY$, shown in Diagram II.

The vertex V is vertically above Z, a point on WX.
$WV = 15$ cm and $WZ = \frac{1}{4}WX$.

(a) Calculate VZ. [2]

(b) Hence find the volume of the pyramid. [1]

www.dynamicpapers.com

BLANK PAGE

www.dynamicpapers.com

BLANK PAGE

Permission to reproduce items where third-party owned material protected by copyright is included has been sought and cleared where possible. Every reasonable effort has been made by the publisher (UCLES) to trace copyright holders, but if any items requiring clearance have unwittingly been included, the publisher will be pleased to make amends at the earliest possible opportunity.

University of Cambridge International Examinations is part of the Cambridge Assessment Group. Cambridge Assessment is the brand name of University of Cambridge Local Examinations Syndicate (UCLES), which is itself a department of the University of Cambridge.

© UCLES 2010