www.dynamicpapers.com

Cambridge International Examinations
Cambridge International General Certificate of Secondary Education

CHEMISTRY **0620/21**

Paper 2 Multiple Choice (Extended) **May/June 2017**

45 minutes

Additional Materials: Multiple Choice Answer Sheet
Soft clean eraser
Soft pencil (type B or HB is recommended)

READ THESE INSTRUCTIONS FIRST

Write in soft pencil.
Do not use staples, paper clips, glue or correction fluid.
Write your name, Centre number and candidate number on the Answer Sheet in the spaces provided unless this has been done for you.
DO **NOT** WRITE IN ANY BARCODES.

There are **forty** questions on this paper. Answer **all** questions. For each question there are four possible answers **A**, **B**, **C** and **D**.
Choose the **one** you consider correct and record your choice in **soft pencil** on the separate Answer Sheet.

Read the instructions on the Answer Sheet very carefully.

Each correct answer will score one mark. A mark will not be deducted for a wrong answer.
Any rough working should be done in this booklet.
A copy of the Periodic Table is printed on page 16.
Electronic calculators may be used.

The syllabus is approved for use in England, Wales and Northern Ireland as a Cambridge International Level 1/Level 2 Certificate.

This document consists of **16** printed pages.

© UCLES 2017

www.dynamicpapers.com

1

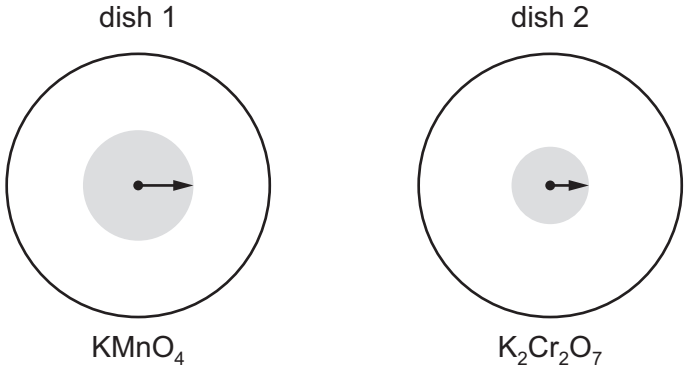

Small crystals of purple $KMnO_4$ (M_r = 158) and orange $K_2Cr_2O_7$ (M_r = 294) were placed at the centres of separate petri dishes filled with agar jelly. They were left to stand under the same physical conditions.

After some time, the colour of each substance had spread out as shown.

The lengths of the arrows indicate the relative distances travelled by particles of each substance.

Which statement is correct?

A Diffusion is faster in dish 1 because the mass of the particles is greater.

B Diffusion is faster in dish 2 because the mass of the particles is greater.

C Diffusion is slower in dish 1 because the mass of the particles is smaller.

D Diffusion is slower in dish 2 because the mass of the particles is greater.

2 Pure water has a boiling point of 100 °C and a freezing point of 0 °C.

What is the boiling point and freezing point of a sample of aqueous sodium chloride?

	boiling point / °C	freezing point / °C
A	98	–2
B	98	2
C	102	–2
D	102	2

www.dynamicpapers.com

3

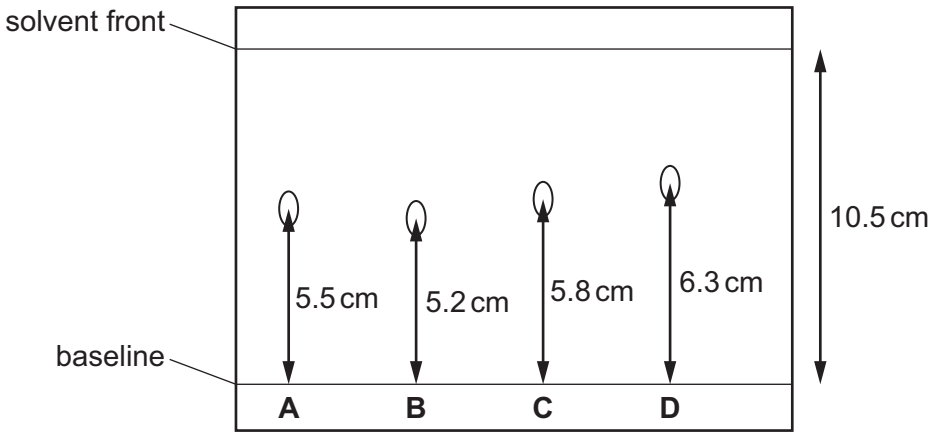

A chromatogram obtained from the chromatography of four substances is shown.

Which substance has an R_f value of 0.6?

4 Sodium reacts with chlorine to form sodium chloride.

Which statements describe what happens to the sodium atoms in this reaction?

1 Sodium atoms form positive ions.

2 Sodium atoms form negative ions.

3 Sodium atoms gain electrons.

4 Sodium atoms lose electrons.

A 1 and 3 **B** 1 and 4 **C** 2 and 3 **D** 2 and 4

5 Diamond is extremely hard and does not conduct electricity.

Which statement explains these properties?

A It has a lattice of positive carbon ions in a ‘sea of electrons’.

B It has delocalised electrons and each carbon atom forms three covalent bonds with other carbon atoms.

C It has no delocalised electrons and each carbon atom forms four covalent bonds with other carbon atoms.

D It has strong ionic bonds between each carbon atom.

6 Which statement about metals is **not** correct?

A Metals are malleable because the metal ions can slide over one another.

B Metals conduct electricity because electrons can move through the lattice.

C Metals consist of a giant lattice of metal ions in a ‘sea of electrons’.

D Metals have high melting points because of the strong attraction between the metal ions.

www.dynamicpapers.com

7 Aluminium reacts with fluorine.

$$xAl(s) + yF_2(g) \rightarrow zAlF_3(s)$$

Which values of *x*, *y* and *z* balance the equation?

	x	*y*	*z*
A	1	2	1
B	2	3	2
C	3	2	3
D	4	3	4

8 Carbon monoxide burns in oxygen to produce carbon dioxide.

$$2CO(g) + O_2(g) \rightarrow 2CO_2(g)$$

Which mass of carbon dioxide is produced from 14 g of carbon monoxide?

A 22 g **B** 28 g **C** 44 g **D** 88 g

9 Which statement about electrolysis is correct?

A Electrons move through the electrolyte from the cathode to the anode.

B Electrons move towards the cathode in the external circuit.

C Negative ions move towards the anode in the external circuit.

D Positive ions move through the electrolyte towards the anode during electrolysis.

© UCLES 2017

www.dynamicpapers.com

10

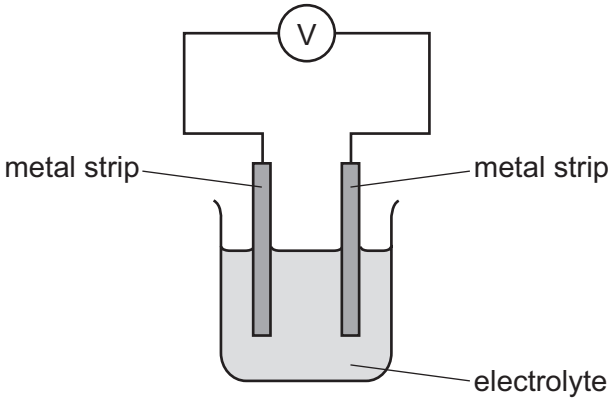

The reactivity series for a number of different metals is shown.

most reactive → least reactive

magnesium	zinc	iron	copper	silver	platinum

The diagram shows different metal strips dipped into an electrolyte.

Which pair of metals produces the highest voltage?

A copper and magnesium

B magnesium and platinum

C magnesium and zinc

D silver and platinum

11 Some properties of four fuels are shown in the table.

Which fuel is a gas at room temperature and makes two products when it burns in a plentiful supply of air?

	fuel	formula	melting point / °C	boiling point / °C
A	hydrogen	H_2	–259	–253
B	methane	CH_4	–182	–164
C	octane	C_8H_{18}	–57	126
D	wax	$C_{31}H_{64}$	60	400

www.dynamicpapers.com

12 Which statements about exothermic and endothermic reactions are correct?

1 During an exothermic reaction, heat is given out.

2 The temperature of an endothermic reaction goes up because heat is taken in.

3 Burning methane in the air is an exothermic reaction.

A 1, 2 and 3 **B** 1 and 2 only **C** 1 and 3 only **D** 2 and 3 only

13

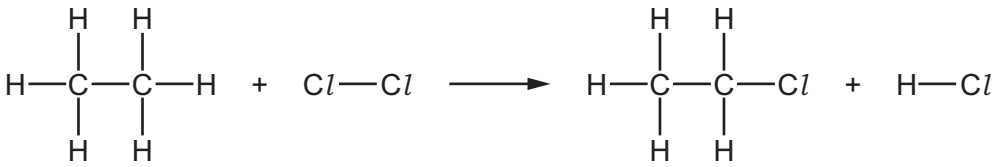

Chlorine reacts with ethane to produce chloroethane and hydrogen chloride.

The reaction is exothermic.

The bond energies are shown in the table.

bond	bond energy in kJ / mol
C–C*l*	+340
C–C	+350
C–H	+410
C*l*–C*l*	+240
H–C*l*	+430

What is the energy change for the reaction?

A –1420 kJ / mol

B –120 kJ / mol

C +120 kJ / mol

D +1420 kJ / mol

www.dynamicpapers.com

14 When sulfur is heated it undergoes a .....1..... change as it melts.

Further heating causes the sulfur to undergo a .....2..... change and form sulfur dioxide.

Which words complete gaps 1 and 2?

	1	2
A	chemical	chemical
B	chemical	physical
C	physical	chemical
D	physical	physical

15

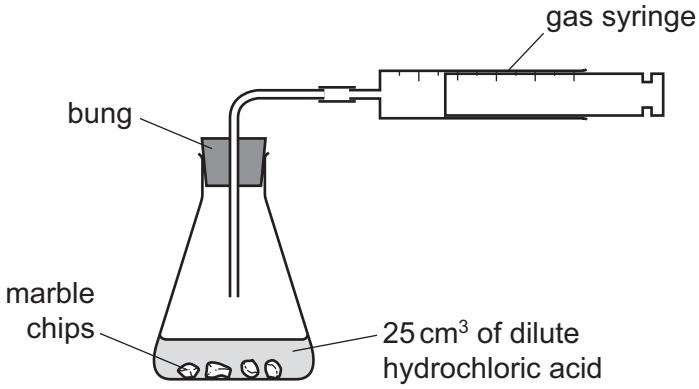

A student was investigating the reaction between marble chips and dilute hydrochloric acid.

Which changes slow down the rate of reaction?

	temperature of acid	concentration of acid	surface area of marble chips
A	decrease	decrease	decrease
B	decrease	decrease	increase
C	increase	decrease	decrease
D	increase	increase	increase

www.dynamicpapers.com

16 Nitrogen, hydrogen and ammonia gases are placed inside a container. The container is then sealed. After some time, an equilibrium forms.

$$N_2(g) + 3H_2(g) \rightleftharpoons 2NH_3(g)$$

Which statement describes the equilibrium in this container?

A The amount of ammonia remains constant from the moment the container is sealed.

B The amounts of ammonia, nitrogen and hydrogen in the container are always equal.

C The rate of formation of ammonia is equal to the rate of decomposition of ammonia.

D The rate of formation of ammonia is faster than the rate of decomposition of ammonia.

17 An example of a redox reaction is shown.

$$Zn + Cu^{2+} \rightarrow Zn^{2+} + Cu$$

Which statement about the reaction is correct?

A Zn is the oxidising agent and it oxidises Cu^{2+}.

B Zn is the oxidising agent and it reduces Cu^{2+}.

C Zn is the reducing agent and it oxidises Cu^{2+}.

D Zn is the reducing agent and it reduces Cu^{2+}.

18 Zinc oxide is amphoteric.

Which row describes the reactions of zinc oxide?

	reaction with hydrochloric acid	reaction with aqueous sodium hydroxide
A	✓	✓
B	✓	✗
C	✗	✓
D	✗	✗

key

✓ = reaction occurs

✗ = reaction does not occur

www.dynamicpapers.com

19 Which row shows how the hydrogen ion concentration and pH of ethanoic acid compare to those of hydrochloric acid of the same concentration?

	ethanoic acid compared to hydrochloric acid	
	hydrogen ion concentration	pH
A	higher	higher
B	higher	lower
C	lower	higher
D	lower	lower

20 A pure sample of the insoluble salt barium carbonate can be made using the method given.

step 1 Dissolve barium chloride in water.

step 2 Separately dissolve sodium carbonate in water.

step 3 Mix the two solutions together.

step 4 Filter the mixture.

step 5

step 6 Dry the residue between two sheets of filter paper.

Which instruction is missing from step 5?

A Heat the residue to dryness.

B Heat the residue to the point of crystallisation.

C Place the filtrate in an evaporating basin.

D Wash the residue with water.

21 Substance X reacts with warm dilute hydrochloric acid to produce a gas which decolourises acidified aqueous potassium manganate(VII).

Substance X gives a yellow flame in a flame test.

What is X?

A potassium chloride

B potassium sulfite

C sodium chloride

D sodium sulfite

www.dynamicpapers.com

22 Which element is less reactive than the other members of its group in the Periodic Table?

A astatine

B caesium

C fluorine

D rubidium

23 The elements in Group IV of the Periodic Table are shown.

carbon

silicon

germanium

tin

lead

flerovium

What does **not** occur in Group IV as it is descended?

A The proton number of the elements increases.

B The elements become more metallic.

C The elements have more electrons in their outer shells.

D The elements have more electron shells.

24 Why are weather balloons sometimes filled with helium rather than hydrogen?

A Helium is found in air.

B Helium is less dense than hydrogen.

C Helium is more dense than hydrogen.

D Helium is unreactive.

© UCLES 2017

www.dynamicpapers.com

25 Metal X is added to a colourless aqueous solution of the sulfate of metal Y.

A coloured solution is formed and metal Y is deposited at the bottom of the beaker.

Which row describes elements X and Y and their relative reactivity?

	type of element	relative reactivity
A	X is a transition element	X is more reactive than Y
B	X is a transition element	Y is more reactive than X
C	Y is a transition element	X is more reactive than Y
D	Y is a transition element	Y is more reactive than X

26 Element E:

- forms an alloy
- has a basic oxide
- is below hydrogen in the reactivity series.

What is E?

A carbon

B copper

C sulfur

D zinc

27 Zinc metal is extracted from its ore zinc blende in a similar method to that used to extract iron from hematite.

In which way is zinc extraction different from iron extraction?

A Carbon and carbon monoxide are the main reducing agents.

B Hot air at the base of the furnace reacts with coke to keep the furnace hot.

C The metal is removed as a vapour at the top of the furnace.

D The metal oxide is added into the top of the furnace.

www.dynamicpapers.com

28 Stainless steel is an alloy of iron and other metals. It is strong and does not rust but it costs much more than normal steel.

What is **not** made from stainless steel?

A cutlery

B pipes in a chemical factory

C railway lines

D saucepans

29 The diagram shows some uses of water in the home.

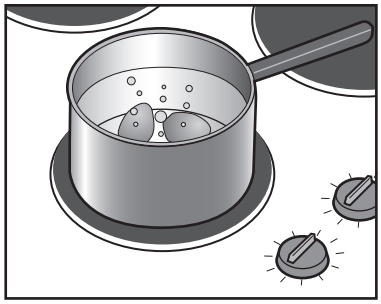

1

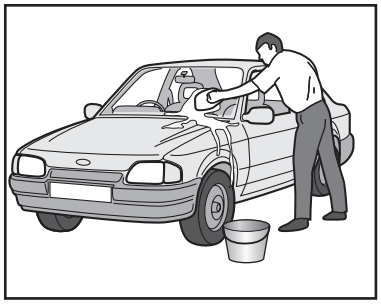

2

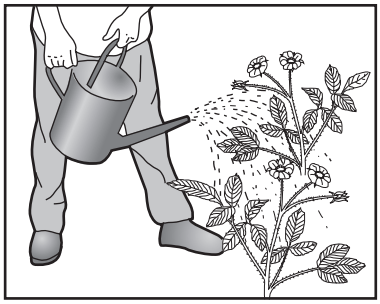

3

For which uses is it important for the water to have been treated?

A 1 only **B** 2 only **C** 3 only **D** 1, 2 and 3

30 Oxides of nitrogen are found in polluted air.

Which statement about oxides of nitrogen is correct?

A Oxides of nitrogen are formed by the reaction of nitrogen with oxygen during the fractional distillation of liquid air.

B Oxides of nitrogen are formed in a car engine by the reaction of petrol with nitrogen from the air.

C Oxides of nitrogen are removed from exhaust gases by reaction with carbon dioxide in a catalytic converter.

D Oxides of nitrogen are removed from exhaust gases by reduction in a catalytic converter.

© UCLES 2017

www.dynamicpapers.com

31 Photosynthesis and respiration are important natural processes.

Which statement is correct?

A Carbon dioxide is formed by the reaction of glucose with water during photosynthesis.

B Carbon dioxide is removed from the air by respiration.

C Glucose reacts with water to form oxygen during respiration.

D Photosynthesis produces glucose and oxygen.

32 Which row gives the conditions for the Haber process?

	temperature / °C	pressure / atm	catalyst
A	200	2	V_2O_5
B	200	450	Fe
C	450	200	Fe
D	500	250	V_2O_5

33 Which statement about sulfuric acid is correct?

A It is made by the Haber process.

B It is made in the atmosphere by the action of lightning.

C It reacts with ammonia to produce a fertiliser.

D It reacts with copper metal to produce hydrogen gas.

34 Which statement is **not** correct?

A Converting limestone into lime is a thermal decomposition reaction.

B Flue gas desulfurisation is a neutralisation reaction.

C In the extraction of iron, calcium carbonate is converted into calcium oxide.

D Slaked lime is added to soil as a fertiliser.

www.dynamicpapers.com

35 Which fraction of petroleum is **not** matched to its correct use?

	fraction	use
A	bitumen	making roads
B	gasoline	fuel for cars
C	kerosene	fuel for ships
D	naphtha	chemical industry

36

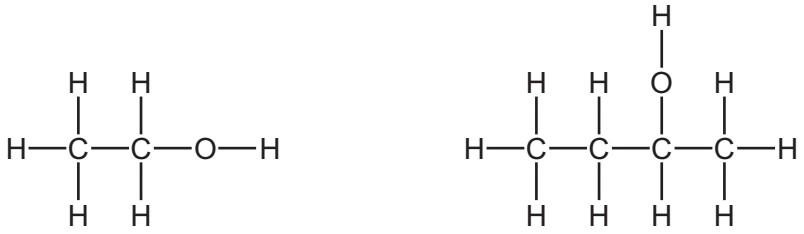

The diagram shows the structures of two organic molecules.

Which statement about these molecules is **not** correct?

A They are both alcohols.

B They both produce carbon dioxide and water when they burn in oxygen.

C They contain different functional groups.

D They have the same general formula.

37

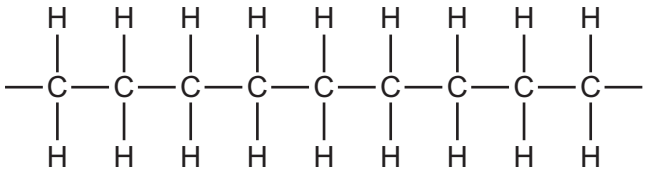

The diagram shows part of the molecule of a polymer.

Which diagram shows the monomer from which this polymer could be manufactured?

A

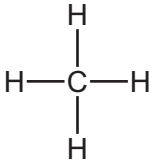

B

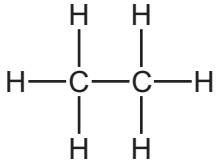

C

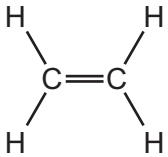

D

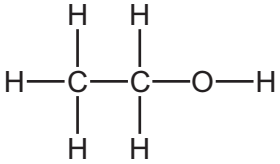

www.dynamicpapers.com

38 Ethanol is manufactured by fermentation or by the catalytic addition of steam to ethene.

Which statement is correct?

A Fermentation uses a higher temperature than the catalytic addition of steam to ethene.

B Fermentation uses a non-renewable resource.

C The catalytic addition of steam to ethene produces purer ethanol than fermentation.

D The catalytic addition of steam to ethene uses a biological catalyst.

39

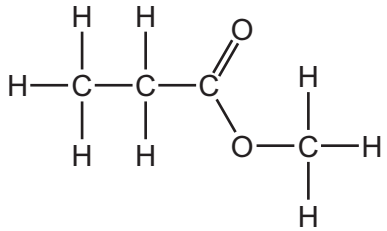

The structure of an ester is shown.

Which row is correct?

	name of ester	names of the carboxylic acid and the alcohol used to form the ester
A	methyl propanoate	methanoic acid and propanol
B	methyl propanoate	methanol and propanoic acid
C	propyl methanoate	methanoic acid and propanol
D	propyl methanoate	methanol and propanoic acid

40 Keratin is a protein that is found in human hair.

Keratin is chemically broken down to produce amino acids.

What is the name of this chemical process?

A catalysis

B hydration

C hydrolysis

D polymerisation

Permission to reproduce items where third-party owned material protected by copyright is included has been sought and cleared where possible. Every reasonable effort has been made by the publisher (UCLES) to trace copyright holders, but if any items requiring clearance have unwittingly been included, the publisher will be pleased to make amends at the earliest possible opportunity.

To avoid the issue of disclosure of answer-related information to candidates, all copyright acknowledgements are reproduced online in the Cambridge International Examinations Copyright Acknowledgements Booklet. This is produced for each series of examinations and is freely available to download at www.cie.org.uk after the live examination series.

Cambridge International Examinations is part of the Cambridge Assessment Group. Cambridge Assessment is the brand name of University of Cambridge Local Examinations Syndicate (UCLES), which is itself a department of the University of Cambridge.

© UCLES 2017

www.dynamicpapers.com

The Periodic Table of Elements

Key

atomic number
atomic symbol
name
relative atomic mass

Group	I	II											III	IV	V	VI	VII	VIII
								1 H hydrogen 1										2 He helium 4
	3 Li lithium 7	4 Be beryllium 9											5 B boron 11	6 C carbon 12	7 N nitrogen 14	8 O oxygen 16	9 F fluorine 19	10 Ne neon 20
	11 Na sodium 23	12 Mg magnesium 24											13 Al aluminium 27	14 Si silicon 28	15 P phosphorus 31	16 S sulfur 32	17 Cl chlorine 35.5	18 Ar argon 40
	19 K potassium 39	20 Ca calcium 40	21 Sc scandium 45	22 Ti titanium 48	23 V vanadium 51	24 Cr chromium 52	25 Mn manganese 55	26 Fe iron 56	27 Co cobalt 59	28 Ni nickel 59	29 Cu copper 64	30 Zn zinc 65	31 Ga gallium 70	32 Ge germanium 73	33 As arsenic 75	34 Se selenium 79	35 Br bromine 80	36 Kr krypton 84
	37 Rb rubidium 85	38 Sr strontium 88	39 Y yttrium 89	40 Zr zirconium 91	41 Nb niobium 93	42 Mo molybdenum 96	43 Tc technetium –	44 Ru ruthenium 101	45 Rh rhodium 103	46 Pd palladium 106	47 Ag silver 108	48 Cd cadmium 112	49 In indium 115	50 Sn tin 119	51 Sb antimony 122	52 Te tellurium 128	53 I iodine 127	54 Xe xenon 131
	55 Cs caesium 133	56 Ba barium 137	57–71 lanthanoids	72 Hf hafnium 178	73 Ta tantalum 181	74 W tungsten 184	75 Re rhenium 186	76 Os osmium 190	77 Ir iridium 192	78 Pt platinum 195	79 Au gold 197	80 Hg mercury 201	81 Tl thallium 204	82 Pb lead 207	83 Bi bismuth 209	84 Po polonium –	85 At astatine –	86 Rn radon –
	87 Fr francium –	88 Ra radium –	89–103 actinoids	104 Rf rutherfordium –	105 Db dubnium –	106 Sg seaborgium –	107 Bh bohrium –	108 Hs hassium –	109 Mt meitnerium –	110 Ds darmstadtium –	111 Rg roentgenium –	112 Cn copernicium –		114 Fl flerovium –		116 Lv livermorium –		

lanthanoids	57 La lanthanum 139	58 Ce cerium 140	59 Pr praseodymium 141	60 Nd neodymium 144	61 Pm promethium –	62 Sm samarium 150	63 Eu europium 152	64 Gd gadolinium 157	65 Tb terbium 159	66 Dy dysprosium 163	67 Ho holmium 165	68 Er erbium 167	69 Tm thulium 169	70 Yb ytterbium 173	71 Lu lutetium 175
actinoids	89 Ac actinium –	90 Th thorium 232	91 Pa protactinium 231	92 U uranium 238	93 Np neptunium –	94 Pu plutonium –	95 Am americium –	96 Cm curium –	97 Bk berkelium –	98 Cf californium –	99 Es einsteinium –	100 Fm fermium –	101 Md mendelevium –	102 No nobelium –	103 Lr lawrencium –

The volume of one mole of any gas is 24 dm^3 at room temperature and pressure (r.t.p.).

© UCLES 2017