www.dynamicpapers.com

Cambridge Assessment International Education
Cambridge International General Certificate of Secondary Education

GEOGRAPHY **0460/41**

Paper 4 Alternative to Coursework **October/November 2019**

INSERT

1 hour 30 minutes

READ THESE INSTRUCTIONS FIRST

This Insert contains Figs. 1.1, 1.2, 1.3, 1.4 and 1.7 and Tables 1.1, 1.2 and 1.3 for Question 1, and Fig. 2.1 and Tables 2.1 and 2.2 for Question 2.

The Insert is **not** required by the Examiner.

This syllabus is regulated for use in England, Wales and Northern Ireland as a Cambridge International Level 1/Level 2 Certificate

This document consists of **10** printed pages and **2** blank pages.

DC (KN/SG) 163894/3
© UCLES 2019

Cambridge Assessment International Education

www.dynamicpapers.com

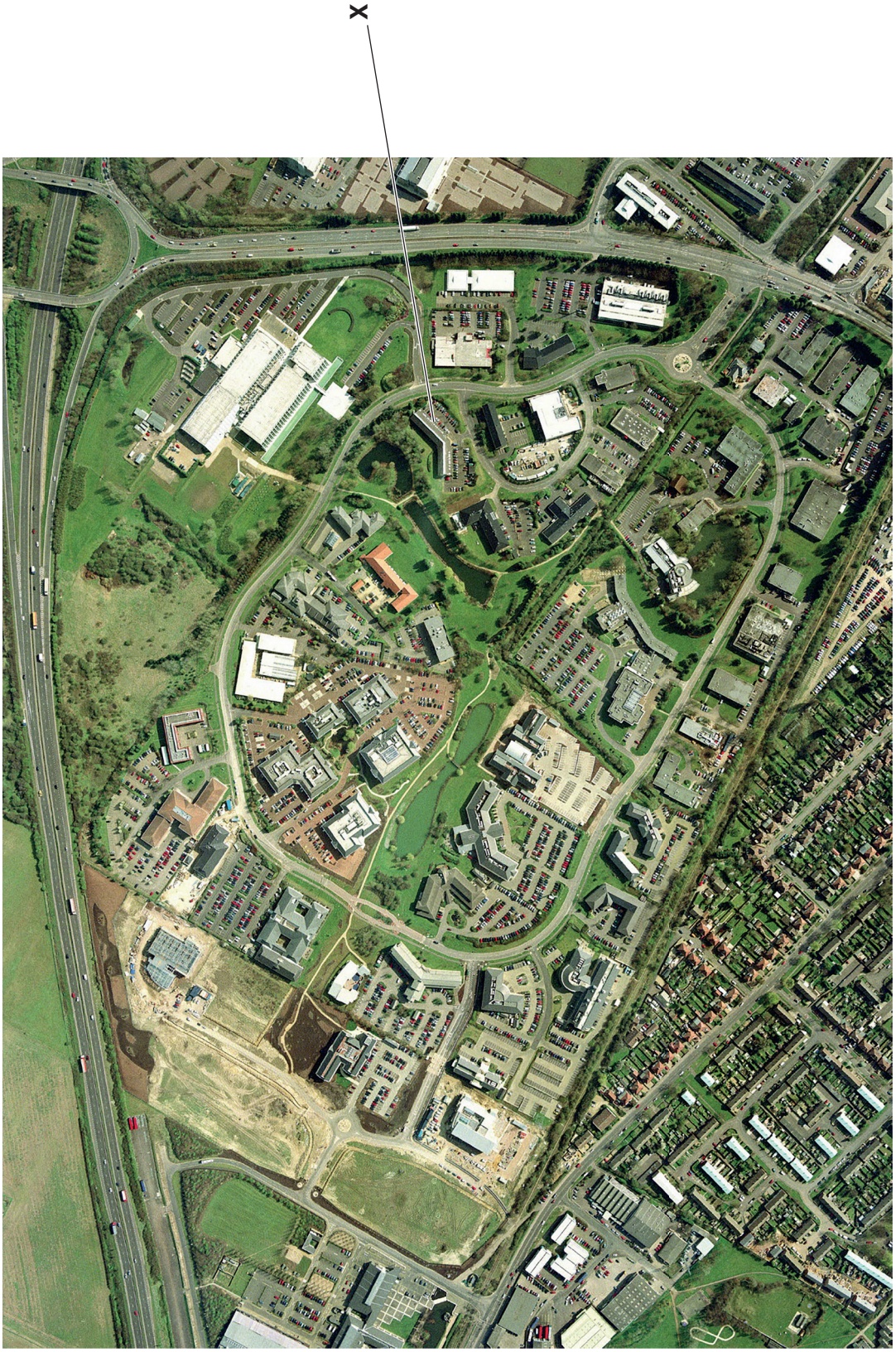

Fig. 1.1 for Question 1

High technology industrial area in 2006

www.dynamicpapers.com

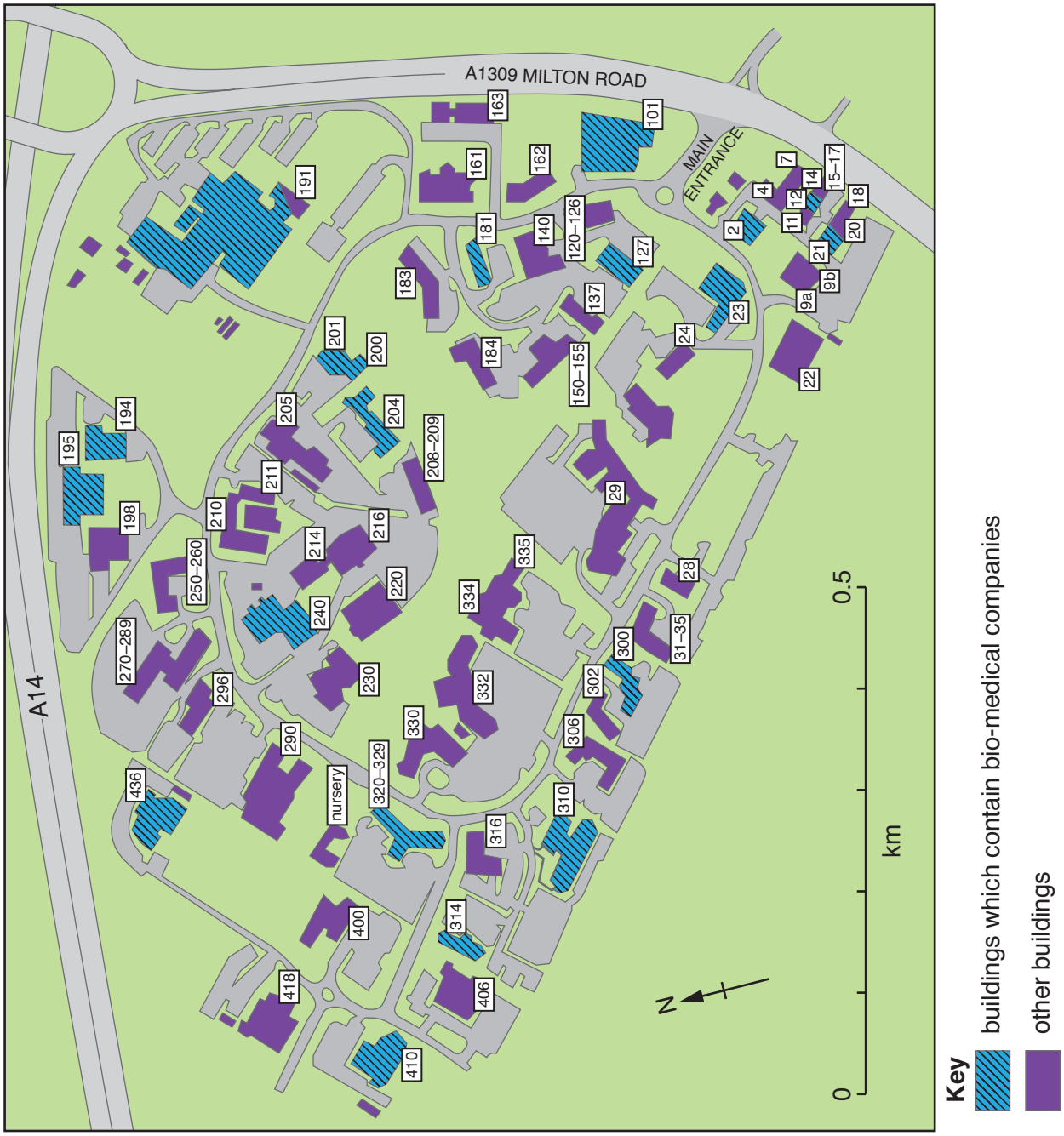

Fig. 1.2 for Question 1

High technology industrial area in 2016

www.dynamicpapers.com

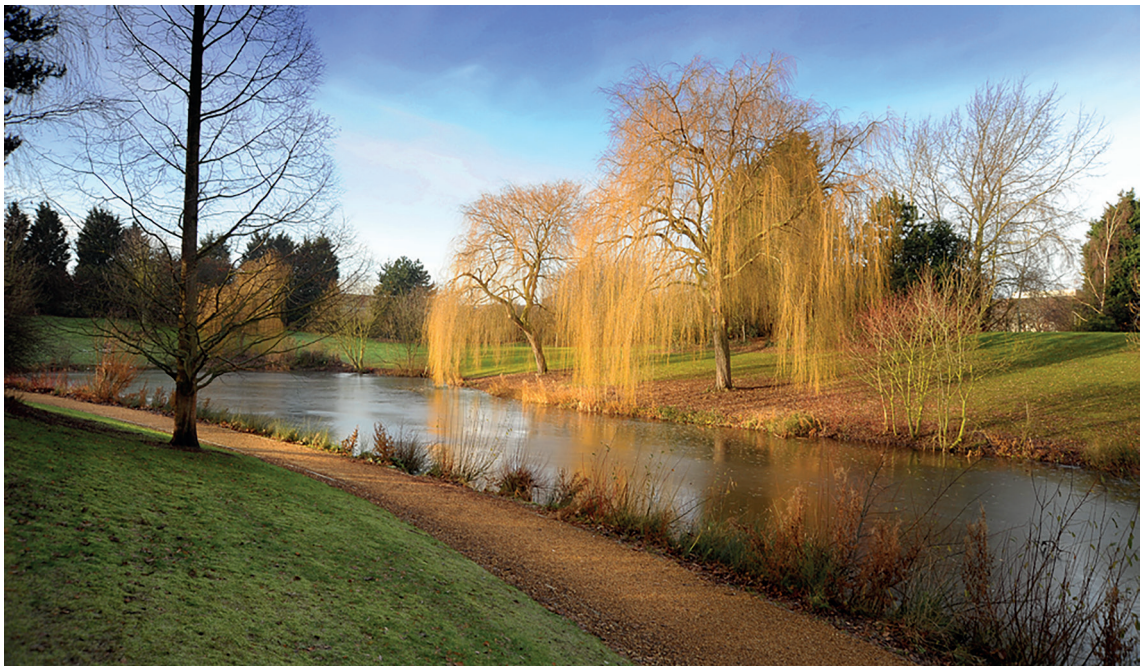

Figs. 1.3 and 1.4 for Question 1

Two views of the industrial area

Fig. 1.3

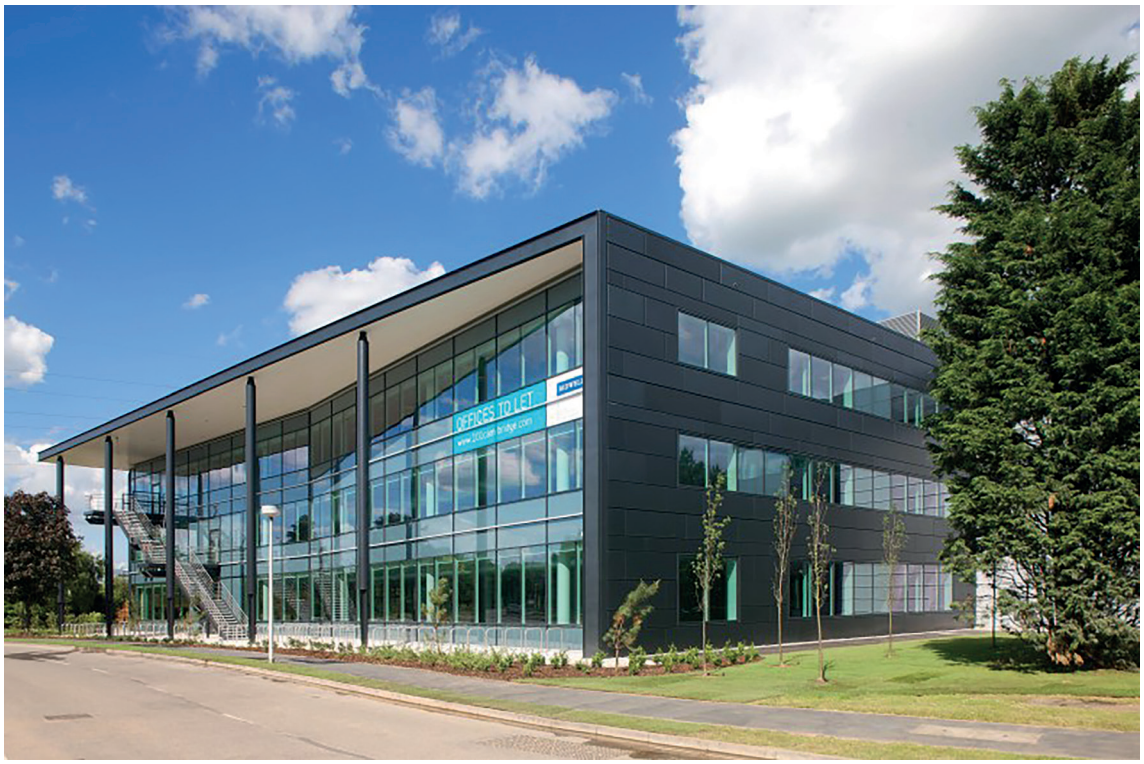

Fig. 1.4

www.dynamicpapers.com

Table 1.1 for Question 1

Companies in each industrial sector

High technology industries in the industrial area	Number of companies in 2016	Percentage of total number of companies
Bio-medical	21	31
Computer / telecommunications	17	25
Energy	1	2
Environmental	3	5
Financial / business	6	9
Industrial technologies	7	10
Technical consulting	5	**8**
Other industries	7	**10**
Total	67	100

Table 1.2 for Question 1

Comparison of numbers of companies in each industrial sector

High technology industries in the industrial area	Number of companies in 2006	Number of companies in 2016
Bio-medical	28	21
Computer / telecommunications	7	17
Energy	4	1
Environmental	26	3
Financial / business	5	6
Industrial technologies	7	7
Technical consulting	6	5
Other industries	10	7
Total	93	67

www.dynamicpapers.com

Fig. 1.7 for Question 1

Employee questionnaire

I am a student at the nearby college. I am doing this questionnaire as part of my Geography coursework. I want to find out about the qualifications of people who work in this industrial area. Please will you answer the following questions?

1. Which **one** of the following is your highest academic qualification?

   School qualification (e.g. IGCSE) ☐

   Higher school qualification (e.g. A level or International Baccalaureate) ☐

   University degree (e.g. BA or BSc) ☐

   Higher university degree (e.g. Master's degree or PhD) ☐

2. Do you think your job is highly skilled?

   Yes ☐ No ☐

3. If you answered 'Yes' why do you think your job is highly skilled?

   .....

   .....

   .....

4. What are the main benefits which you get from your job?

   .....

   .....

   .....

Thank you for your time

© UCLES 2019

www.dynamicpapers.com

Table 1.3 for Question 1

Answers to questionnaire

Question 1: Which one of the following is your highest academic qualification?

Qualification	Number of answers
School qualification	1
Higher school qualification	7
University degree	**23**
Higher university degree	**19**

Question 2: Do you think your job is highly skilled?

Yes = 45	No = 5

Question 3: Why do you think your job is highly skilled?

Reason	Number of answers
I am able to give advice and support to other people and companies.	34
I understand how the results of my work can be used in other industries.	33
I receive a lot of training to understand what I need to do in my work.	38
I use complex machinery and technology in my work.	36

www.dynamicpapers.com

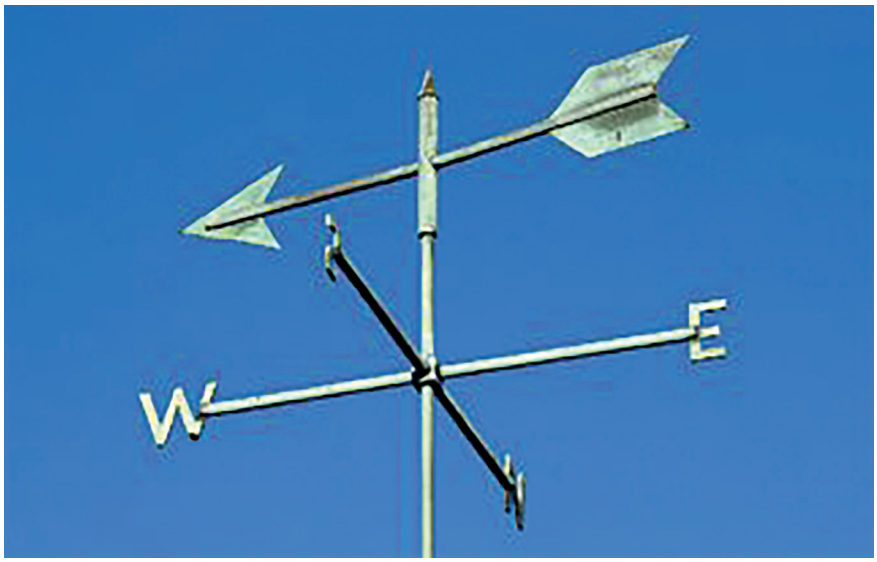

Fig. 2.1 for Question 2

Weather instrument

www.dynamicpapers.com

Table 2.1 for Question 2

Atmospheric pressure and rainfall data

	Time	Measurement number	Atmospheric pressure (mb)	Rainfall during last three hours (mm)
Day 1	10:00	1	1009	0.1
	13:00	2	1008	0.5
	16:00	3	1005	0.6
	19:00	4	1003	0.4
	22:00	5	1002	0.2
Day 2	01:00	6	1001	3.6
	04:00	7	999	1.0
	07:00	8	998	**2.8**
	10:00	9	997	0.8
	13:00	10	997	4.6
	16:00	11	998	3.9
	19:00	12	999	2.0
	22:00	13	1002	0.1
Day 3	01:00	14	1003	0.1
	04:00	15	1004	0.1
	07:00	16	1005	0.1
	10:00	17	1007	0.2
	13:00	18	1010	0
	16:00	19	1011	0
	19:00	20	1011	0
	22:00	21	1013	0
Day 4	01:00	22	1016	0
	04:00	23	1015	0
	07:00	24	1017	0

© UCLES 2019

www.dynamicpapers.com

Table 2.2 for Question 2

Wind direction and temperature data

	Time	Measurement number	Direction wind came from	Temperature to nearest degree (°C)
Day 1	10:00	1	SE	11
	13:00	2	SE	13
	16:00	3	SE	11
	19:00	4	ESE	**12**
	22:00	5	ESE	**10**
Day 2	01:00	6	SSE	9
	04:00	7	S	10
	07:00	8	S	9
	10:00	9	SSE	10
	13:00	10	SSE	12
	16:00	11	NNW	10
	19:00	12	NNW	9
	22:00	13	NW	7
Day 3	01:00	14	NNW	7
	04:00	15	NNW	6
	07:00	16	N	5
	10:00	17	N	7
	13:00	18	NNW	9
	16:00	19	NNW	8
	19:00	20	NNW	7
	22:00	21	N	4
Day 4	01:00	22	N	4
	04:00	23	N	3
	07:00	24	N	3

© UCLES 2019

www.dynamicpapers.com

BLANK PAGE

www.dynamicpapers.com

BLANK PAGE

Permission to reproduce items where third-party owned material protected by copyright is included has been sought and cleared where possible. Every reasonable effort has been made by the publisher (UCLES) to trace copyright holders, but if any items requiring clearance have unwittingly been included, the publisher will be pleased to make amends at the earliest possible opportunity.

To avoid the issue of disclosure of answer-related information to candidates, all copyright acknowledgements are reproduced online in the Cambridge Assessment International Education Copyright Acknowledgements Booklet. This is produced for each series of examinations and is freely available to download at www.cambridgeinternational.org after the live examination series.

Cambridge Assessment International Education is part of the Cambridge Assessment Group. Cambridge Assessment is the brand name of the University of Cambridge Local Examinations Syndicate (UCLES), which itself is a department of the University of Cambridge.

© UCLES 2019