www.dynamicpapers.com

Cambridge Assessment International Education
Cambridge International General Certificate of Secondary Education

GEOGRAPHY **0460/42**

Paper 4 Alternative to Coursework **May/June 2019**

INSERT

1 hour 30 minutes

READ THESE INSTRUCTIONS FIRST

This Insert contains Figs. 1.1, 1.2 and 1.5 for Question 1, and Tables 2.1, 2.2 and 2.3 for Question 2.

The Insert is **not** required by the Examiner.

This syllabus is regulated for use in England, Wales and Northern Ireland as a Cambridge International Level 1/Level 2 Certificate.

This document consists of **6** printed pages and **2** blank pages.

DC (LK/SG) 163000/4
© UCLES 2019

Cambridge Assessment International Education

www.dynamicpapers.com

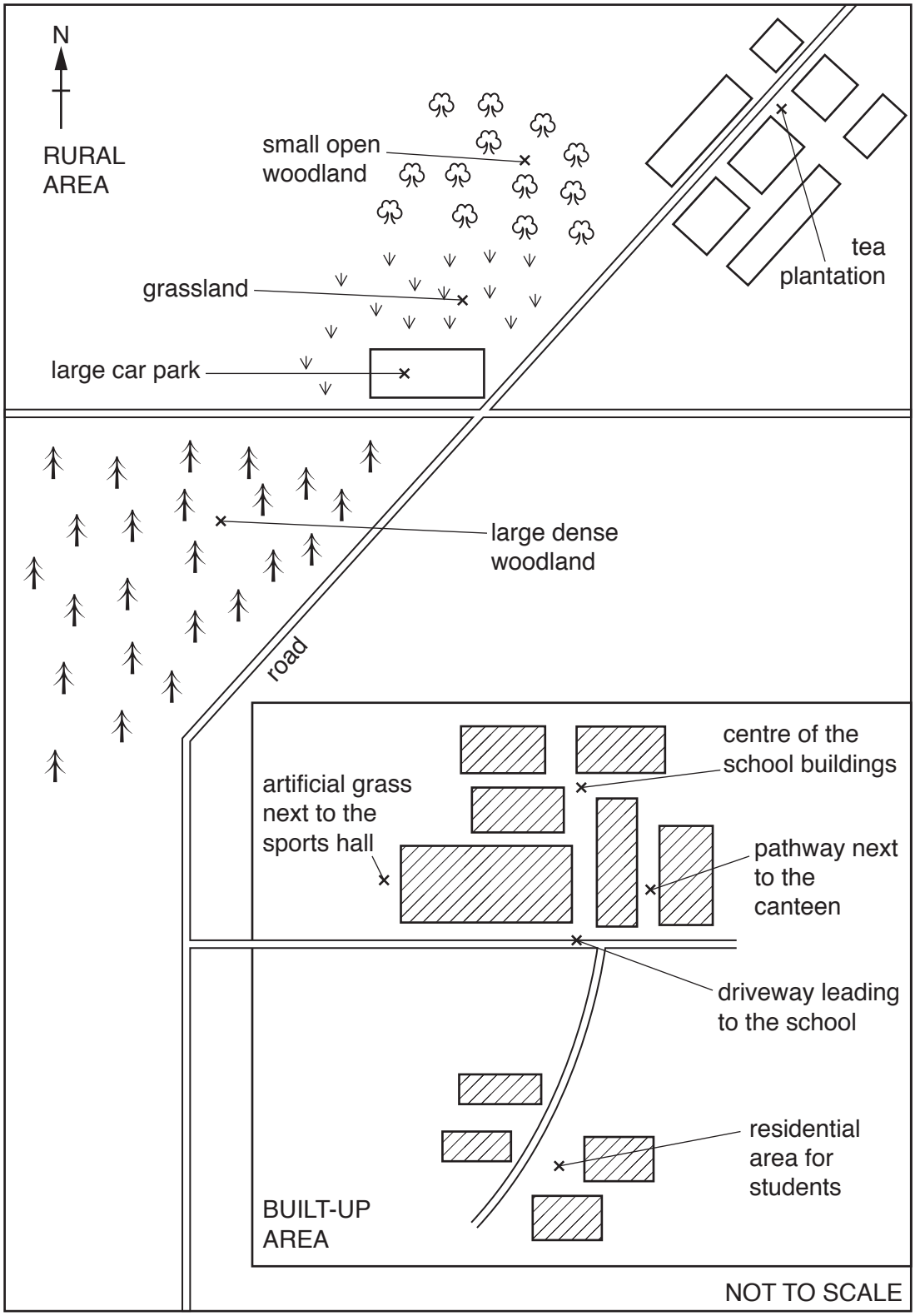

Fig. 1.1 for Question 1

Sketch map to show measuring sites

Key

× temperature measuring site

building

www.dynamicpapers.com

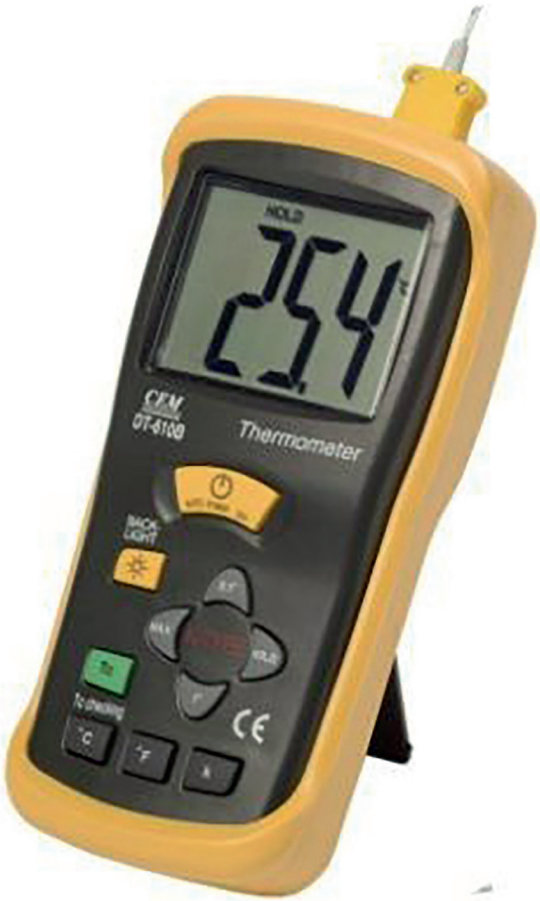

Fig. 1.2 for Question 1

Digital thermometer

www.dynamicpapers.com

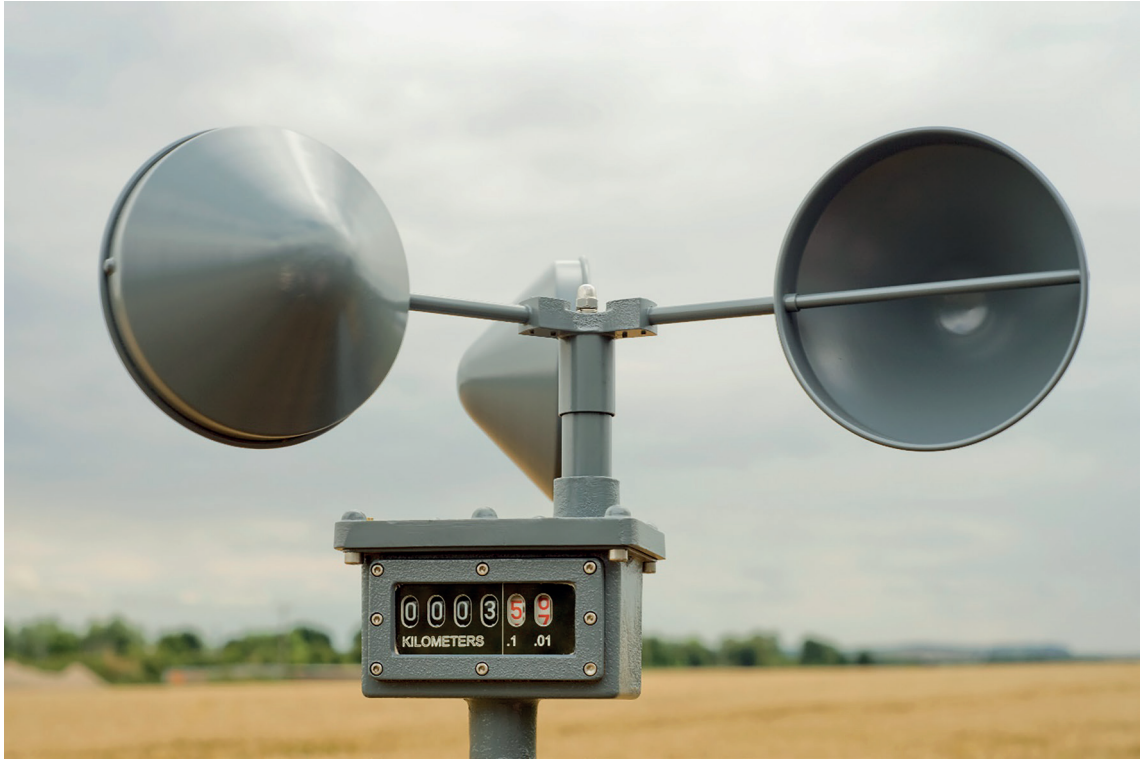

Fig. 1.5 for Question 1

Instrument to measure wind speed

www.dynamicpapers.com

Tables 2.1 and 2.2 for Question 2

Table 2.1

Results of traffic survey

Time: 08:30–09:00

Vehicle category	Survey site				Total	Percentage (%) of total
	1	2	3	4		
Car	45	37	41	56	179	56
Local bus / minibus	19	12	10	4	45	14
Lorry / van	13	10	12	7	42	**13**
Tourist coach	10	6	7	6	29	**9**
Motorbike	5	1	3	1	10	**3**
Taxi	2	2	2	3	9	**3**
Bicycle	2	0	2	2	6	**2**

Table 2.2

Results of traffic survey

Time: 10:30–11:00

Vehicle category	Survey site				Total	Percentage (%) of total
	1	2	3	4		
Car	18	13	16	8	55	20
Local bus / minibus	6	7	6	9	28	10
Lorry / van	9	6	10	8	33	12
Tourist coach	32	35	23	39	129	47
Motorbike	3	4	4	5	16	6
Taxi	3	1	2	3	9	3
Bicycle	0	2	3	0	5	2

© UCLES 2019

www.dynamicpapers.com

Table 2.3 for Question 2

Table 2.3

Results at site 1

Time: 12:30–13:00

Vehicle category	Number counted
Car	24
Local bus / minibus	4
Lorry / van	27
Tourist coach	9
Motorbike	**10**
Taxi	**4**
Bicycle	**3**

© UCLES 2019

www.dynamicpapers.com

BLANK PAGE

www.dynamicpapers.com

BLANK PAGE

Permission to reproduce items where third-party owned material protected by copyright is included has been sought and cleared where possible. Every reasonable effort has been made by the publisher (UCLES) to trace copyright holders, but if any items requiring clearance have unwittingly been included, the publisher will be pleased to make amends at the earliest possible opportunity.

To avoid the issue of disclosure of answer-related information to candidates, all copyright acknowledgements are reproduced online in the Cambridge Assessment International Education Copyright Acknowledgements Booklet. This is produced for each series of examinations and is freely available to download at www.cambridgeinternational.org after the live examination series.

Cambridge Assessment International Education is part of the Cambridge Assessment Group. Cambridge Assessment is the brand name of the University of Cambridge Local Examinations Syndicate (UCLES), which itself is a department of the University of Cambridge.

© UCLES 2019